Complete the table given below.

S. NO	SHAPE	NAME OF THE SHAPE	SIDES	CORNERS
1.	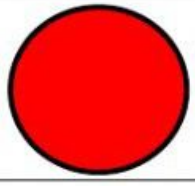	Circle		
2.	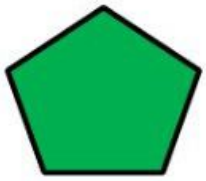		5	
3.	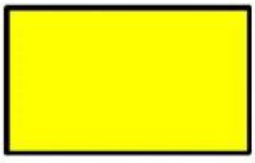			4
4.	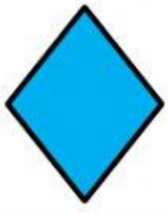			
5.	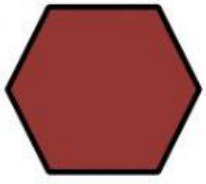			
6	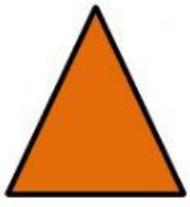			
7.	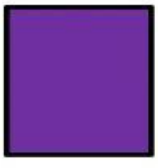			