3D Shape Properties

Name _____

Write a description for each shape. Think carefully about their properties.

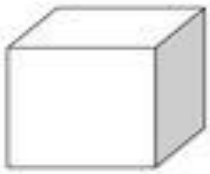	This 3D shape is a _____. It has
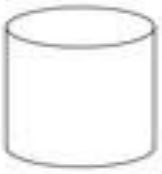	This 3D shape is a _____. It has
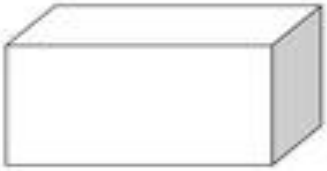	This 3D shape is a _____. It has
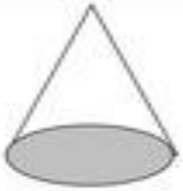	This 3D shape is a _____. It has
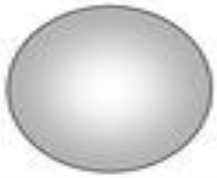	This 3D shape is a _____. It has

Cube	**Cylinder**	**Cuboid**	**Cone**	**Sphere**