Addition - Count the objects, write the numbers and find the sum (1-5)

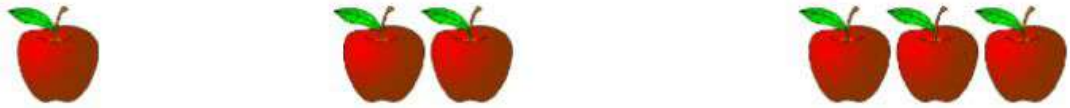

☐ + ☐ = ☐

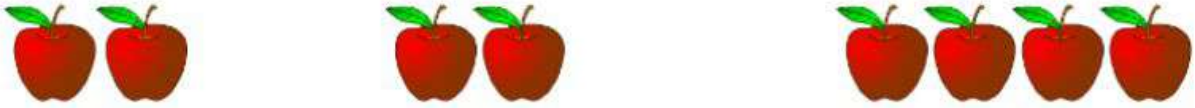

☐ + ☐ = ☐

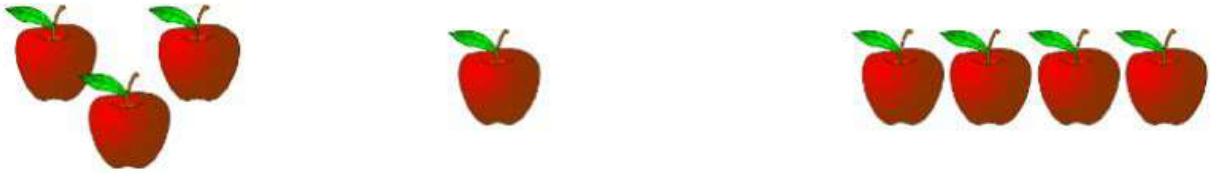

☐ + ☐ = ☐

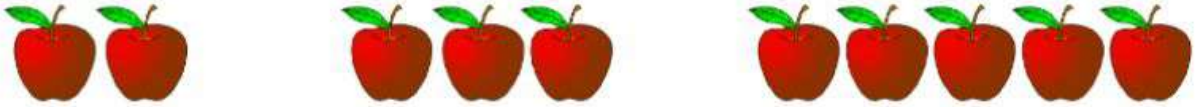

☐ + ☐ = ☐

LIVEWORKSHEETS