GIMNASIO BILINGÜE CAMPESTRE MARIE CURIE
Resolución de aprobación No. 647 del 28 de Noviembre de 2018 (SEC)
"Everything humankind has created originates within the mind so, develop your mind and it will make an invaluable contribution"

THIRD TERM MATH EXAM

TRANSITION_____.

NAME:_____. DATE: D D // M M // YEAR . __

Dear student carefully read each point and answer according to the statement.

1. Write the number to show **greater than** and **less than** as corresponds

a. **30 15 26** **_____Is greater than_26 .** **_____ >_____**	b. **19 20 28 11** **_____Is greater than_20 .** **_____ >_____**
c. **8 32 16 21** **21_Is less than_____** **_____ < _____**	d. 24 11 29 5 **__24__Is less than_____** **_____ < _____**

2. What number does the model show? Write the number

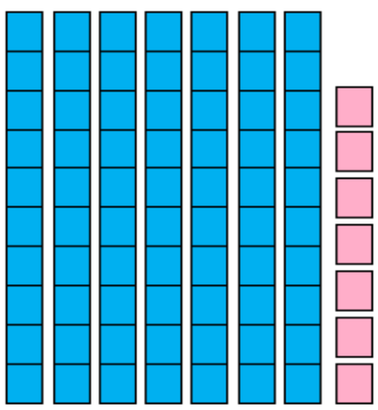 _____ tens and _____ ones = _____	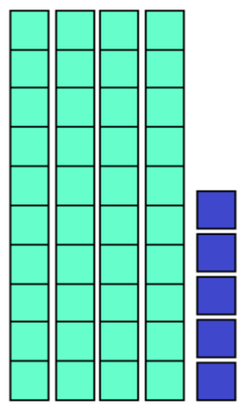 _____ tens and _____ ones = _____

3. Use a hundred chart to add you can use ones or tens, choose **True** or **False** on the answer

1	2	3	4	5	6	7	8	9	10
11	12	13	14	15	16	17	18	19	20
21	22	23	24	25	26	27	28	29	30
31	32	33	34	35	36	37	38	39	40
41	42	43	44	45	46	47	48	49	50
51	52	53	54	55	56	57	58	59	60
61	62	63	64	65	66	67	68	69	70
71	72	73	74	75	76	77	78	79	80
81	82	83	84	85	86	87	88	89	90
91	92	93	94	95	96	97	98	99	100

- 17 + 2 = _19 . _____
- 20 + 10 = _30 . _____
- 7 + 9 = _15 . _____
- 10 + 10 = _40 . _____

LIVEWORKSHEETS

4. Tick on the correct item

a.

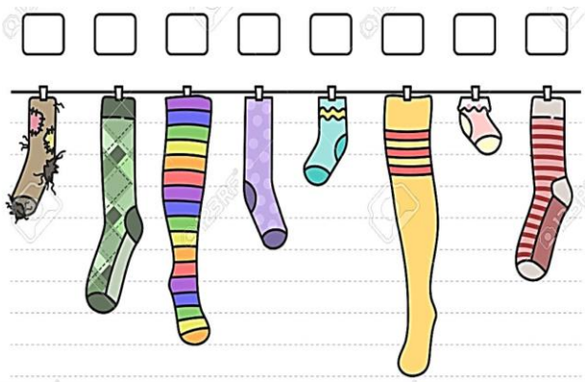

Which is the longest sock?

b.

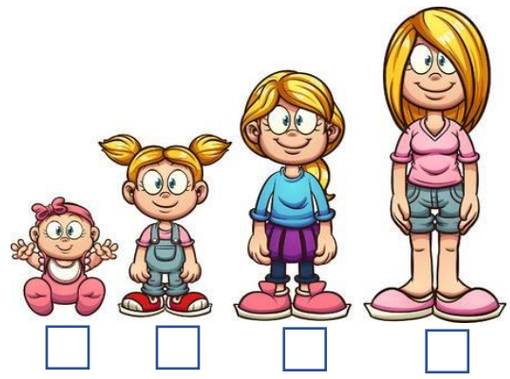

Who is the shortest girl?

c.

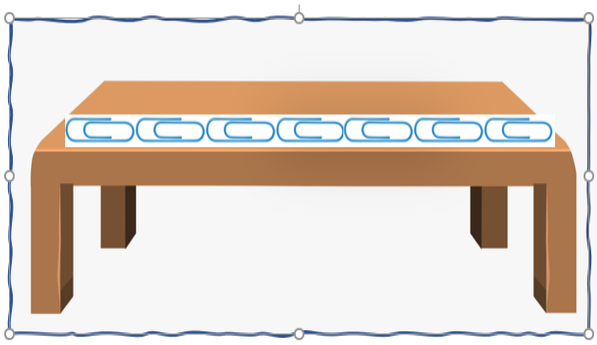

How long is the table?

7_____ 10_____ 9_____

d.

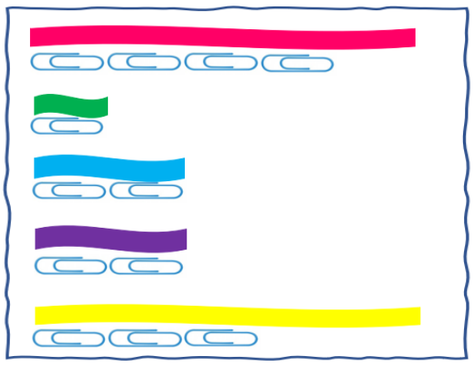

How log is the shortest ribbon?

1____ 2_____ 3____ 4_____

Pictures taken from
https://www.123rf.com/photo_126257973_stock-vector-measurement-worksheet-order-the-socks-from-shortest-to-longest-worksheet-for-education-.html .
https://www.123rf.com/clipart-vector/tall_and_short.html?sti=m4077vycxneell7y0c|

5. Tell the time. Match the correct hour.

a.

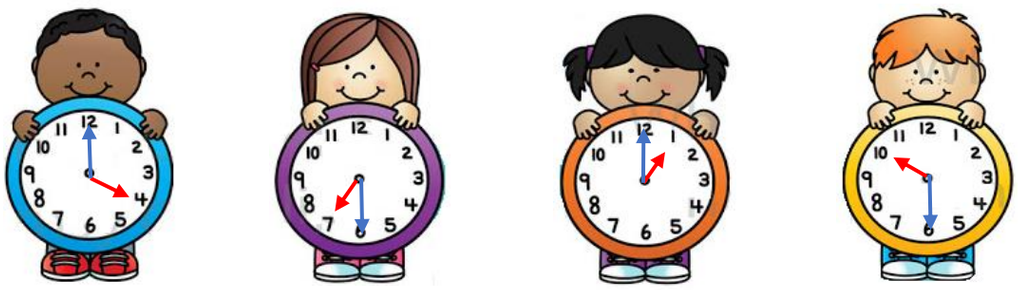

a. 1:00 b. 10:30 c. Four o´clock d. A half past seven

Pictures taken from http://clipartsign.com/image/10679/

b.

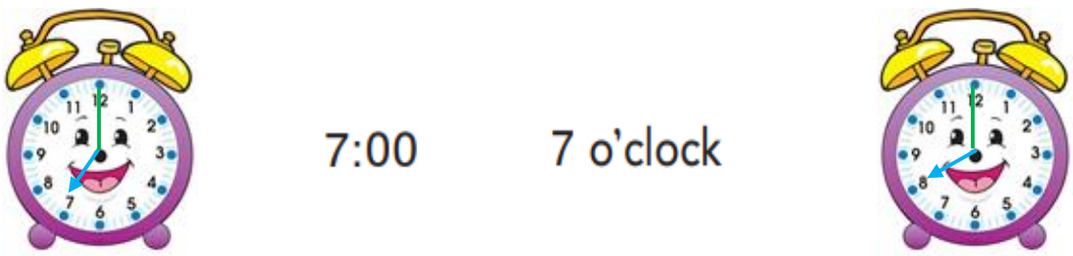

Click under the option that is not telling the same time.

a. _____ b. _____ c. _____ d. _____

Picture taken from https://www.clipart.email/clipart/clock-clipart-animated-89816.html

Link to access the evaluation on line: https://es.liveworksheets.com/qz1081971ir

LIVEWORKSHEETS