Count the blocks. Write the number. Circle odd or even.

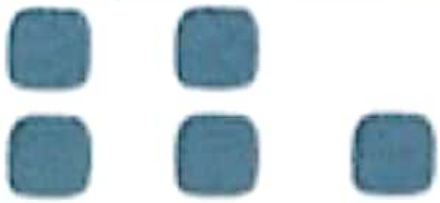	____	odd or even ?
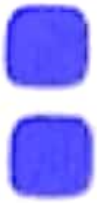	____	odd or even ?
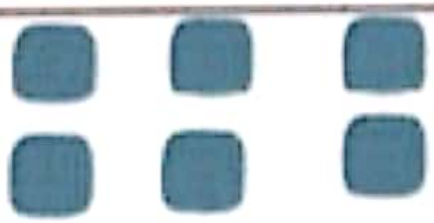	____	odd or even ?
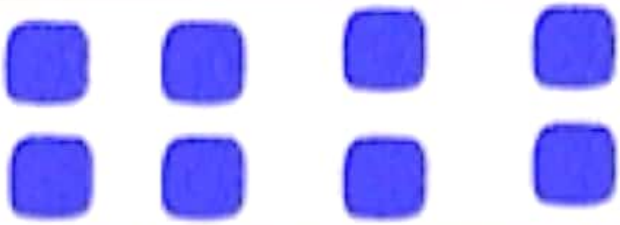	____	odd or even ?
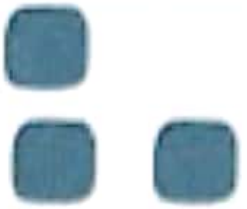	____	odd or even ?
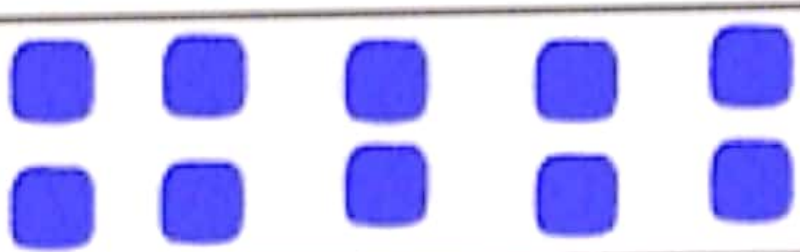	____	odd or even ?

Scanned with CamScanner