Multiplying by 3

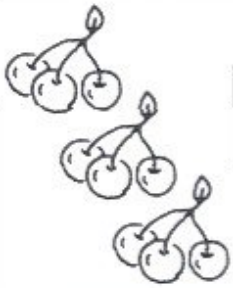

Write the number sentences to match the pictures.

3 sets of 3 = 9

3 x 3 = 9

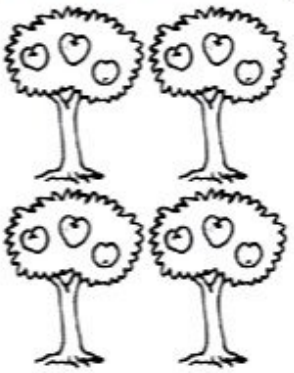

4 sets of 3 = ☐

☐ x ☐ = ☐

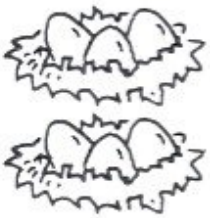

☐ sets of 3 = ☐

☐ x ☐ = ☐

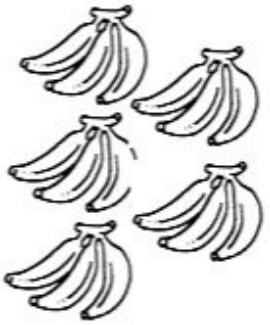

☐ sets of 3 = ☐

☐ x ☐ = ☐

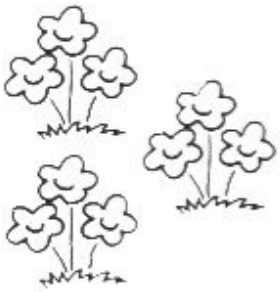

☐ sets of 3 = ☐

☐ x ☐ = ☐

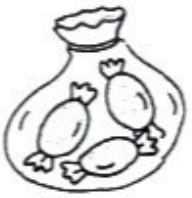

☐ set of 3 = ☐

☐ x ☐ = ☐

Draw your own pictures to match these number sentences.

5 x 3 = 15

2 x 3 = 6

3 x 3 = 9

4 x 3 = 12