Homework: Fill in the missing number. Use the given example as reference.

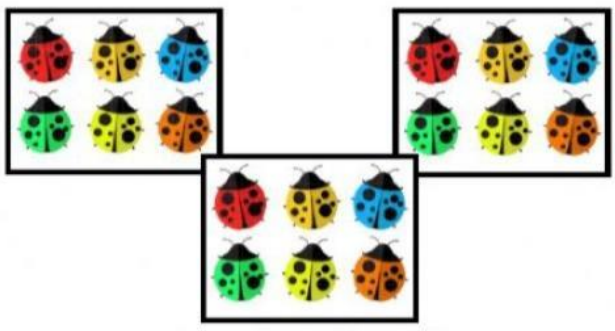

6 + 6 + 6 = 18

3 x 6 = 18

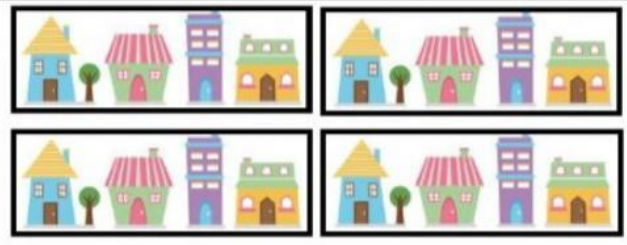

__ + __ + __ + __ = __

__ x __ = __

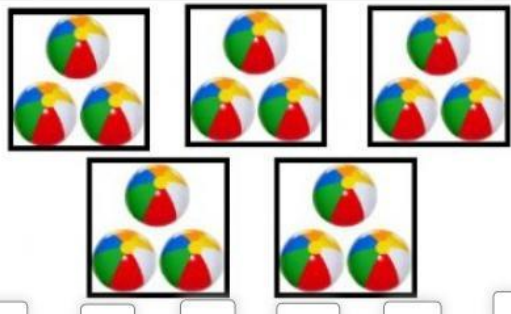

__ + __ + __ + __ + __ = __

__ x __ = __

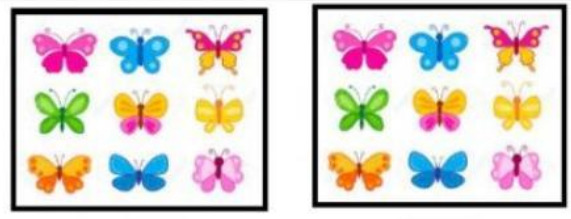

__ + __ + = __

__ x __ = __

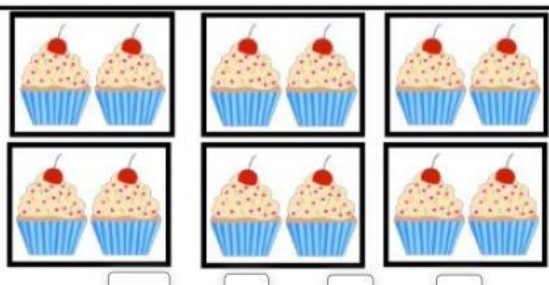

__ + __ + __ + __

+ __ + __ = __

__ x __ = __

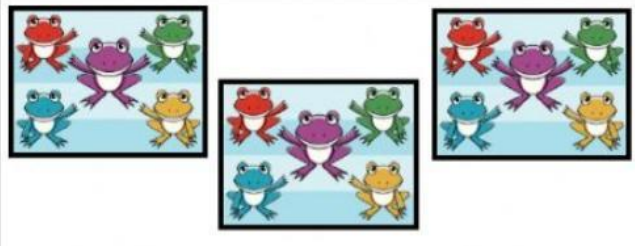

__ + __ + __ = __

__ x __ = __