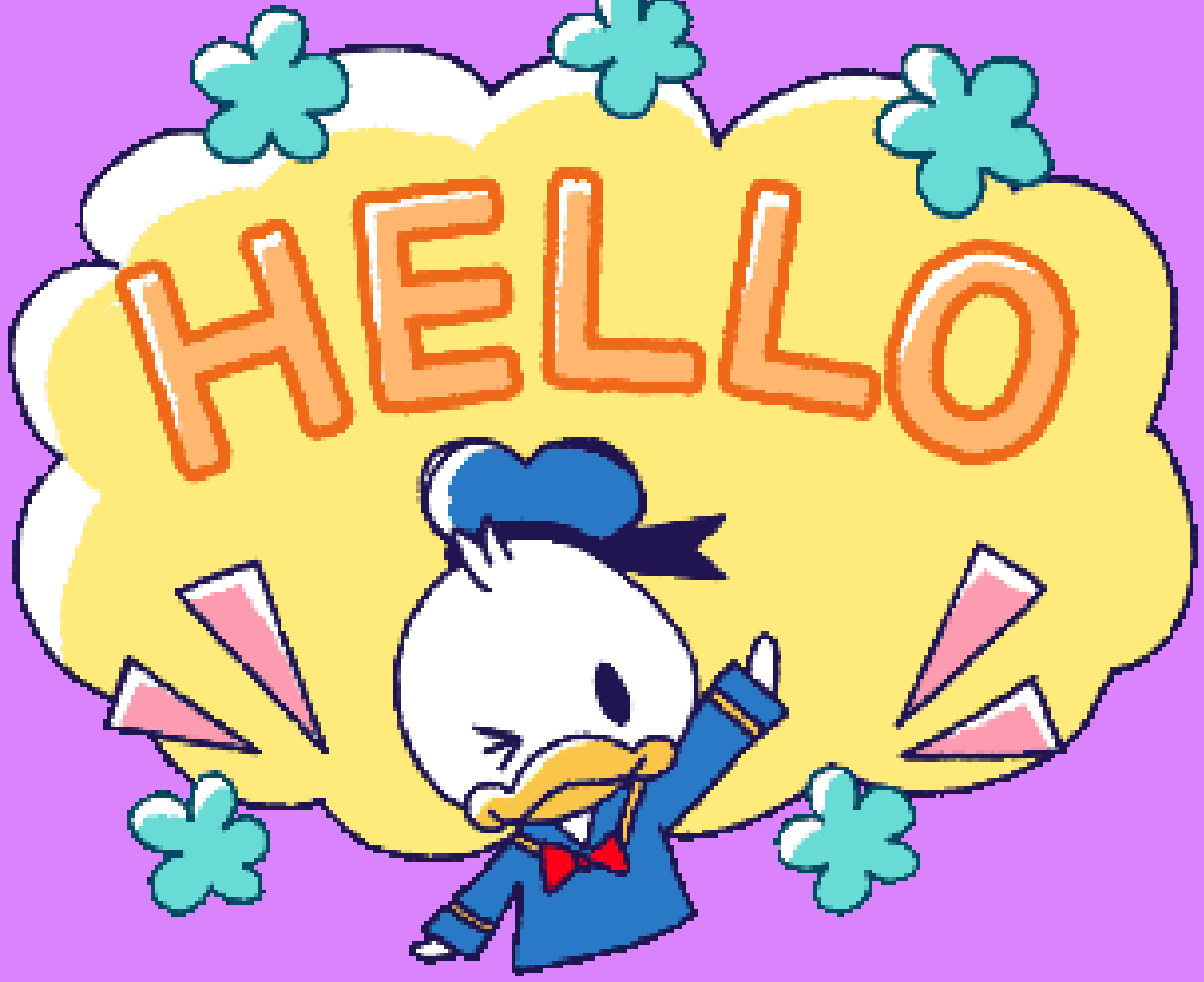
HELLO

Multiplication & division

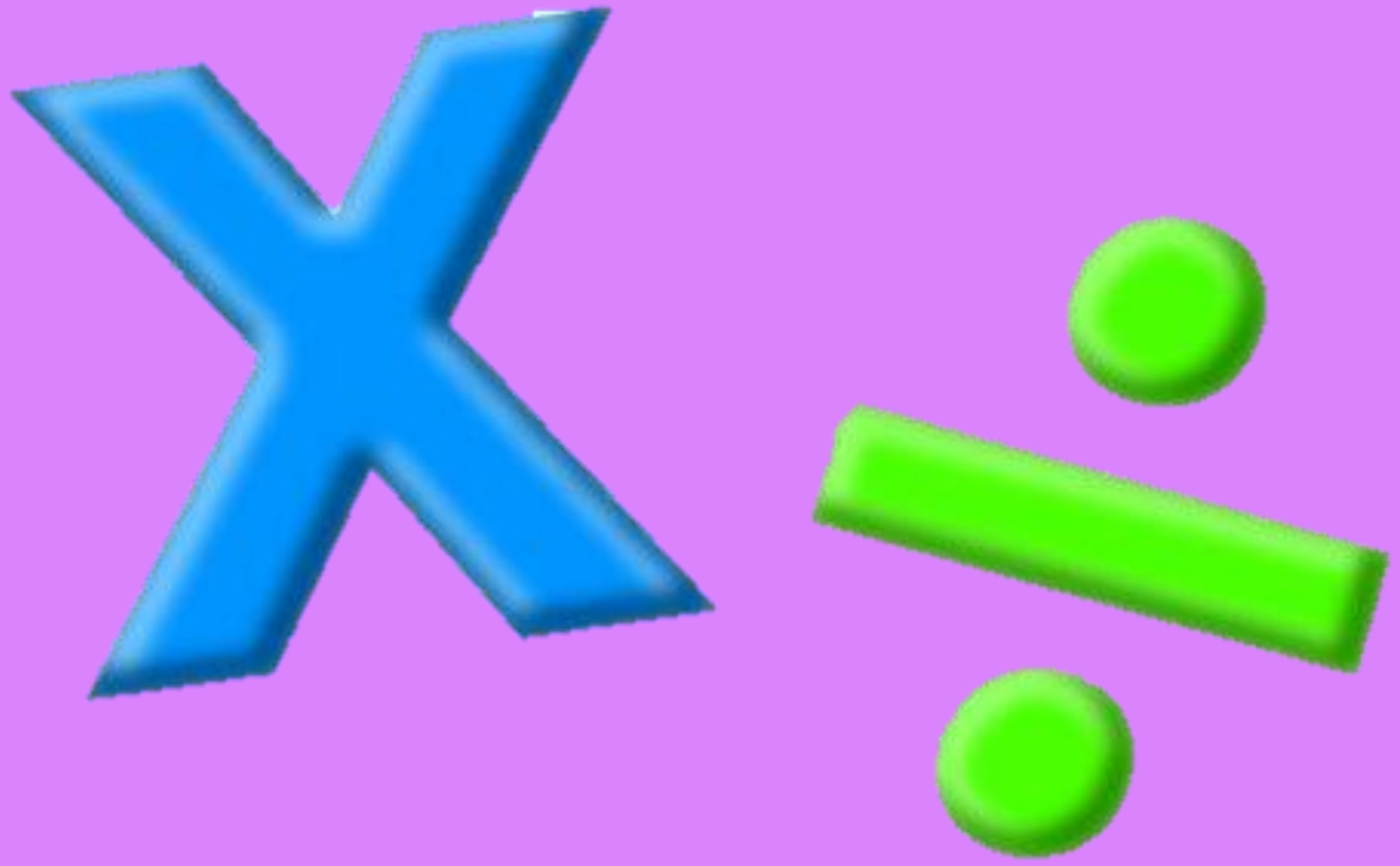

- review

3 × 4 = 12

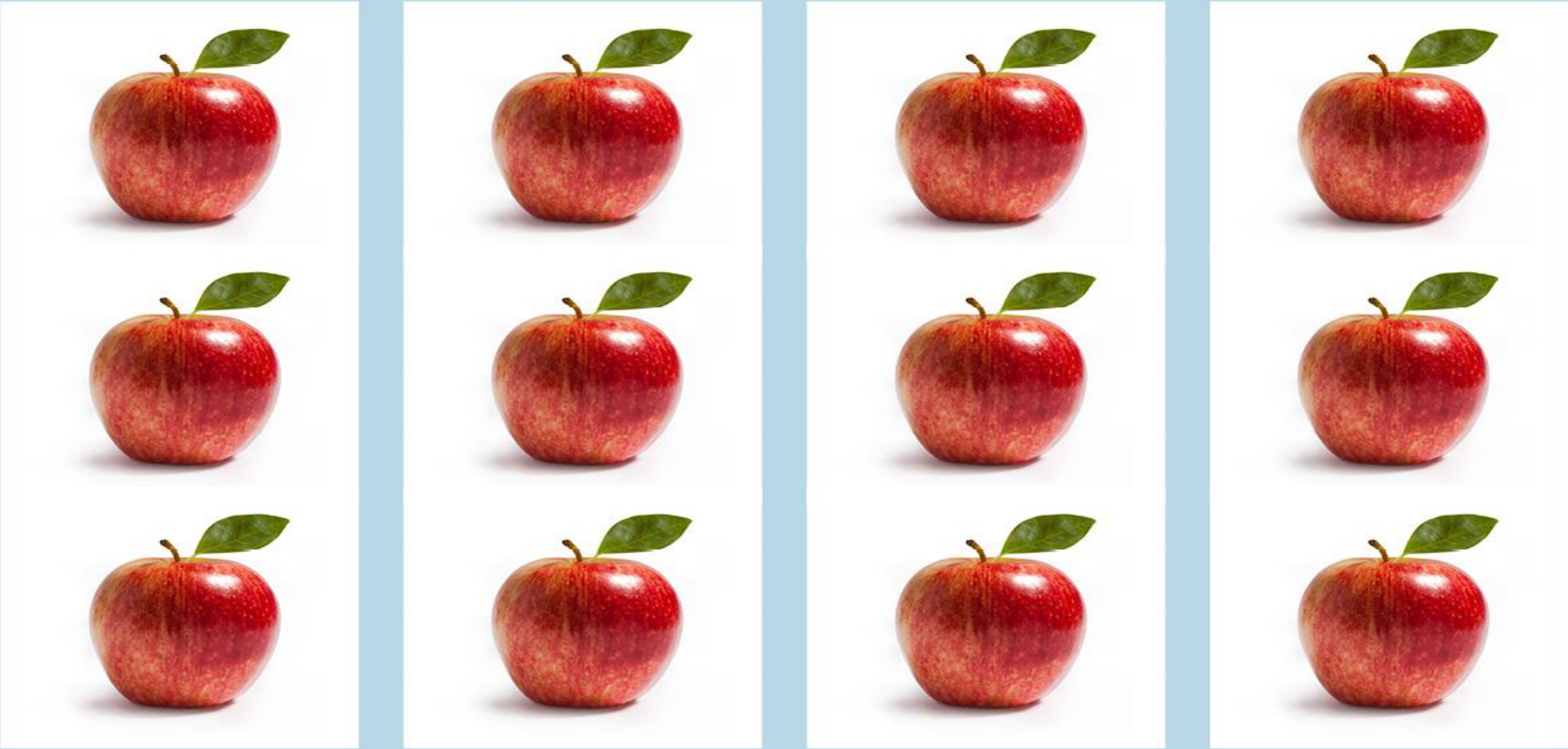

3 multiplied by 4 equals 12

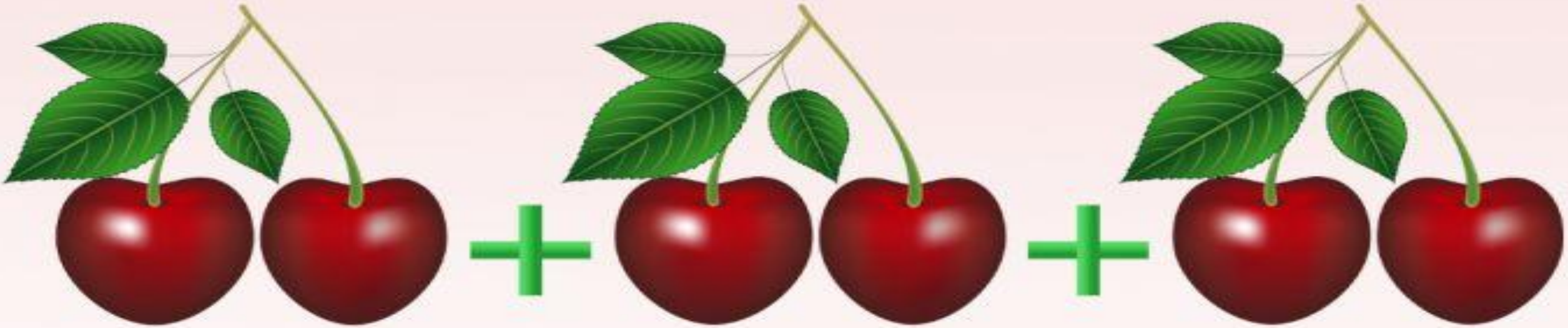

$$= 2 \times 3 = 6$$

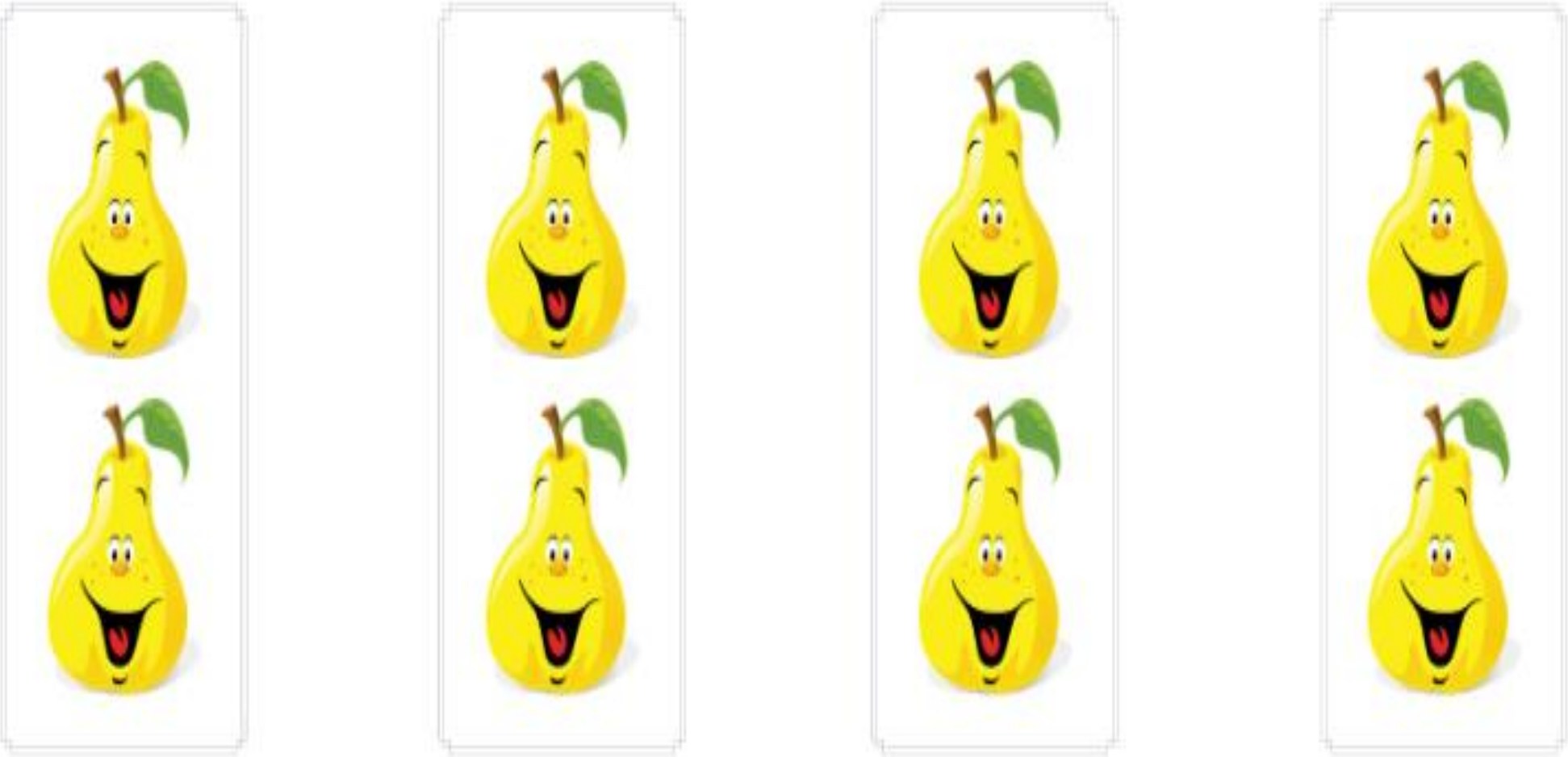

2 multiplied by 3 equals 6

2 multiplied by 4 equals 8

BASIC MULTIPLICATION WORKSHEETS

Complete the equation to describe the array

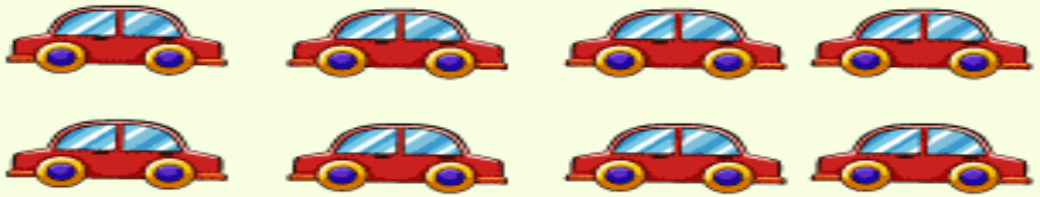

$4 \times \square = 8$

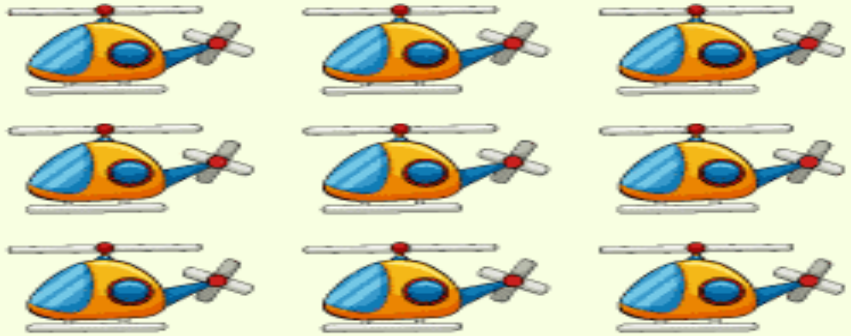

$\square \times 3 = 9$

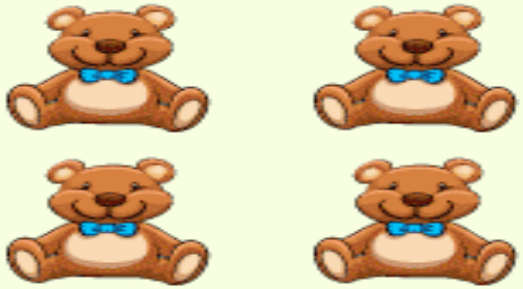

$\square \times 2 = 4$

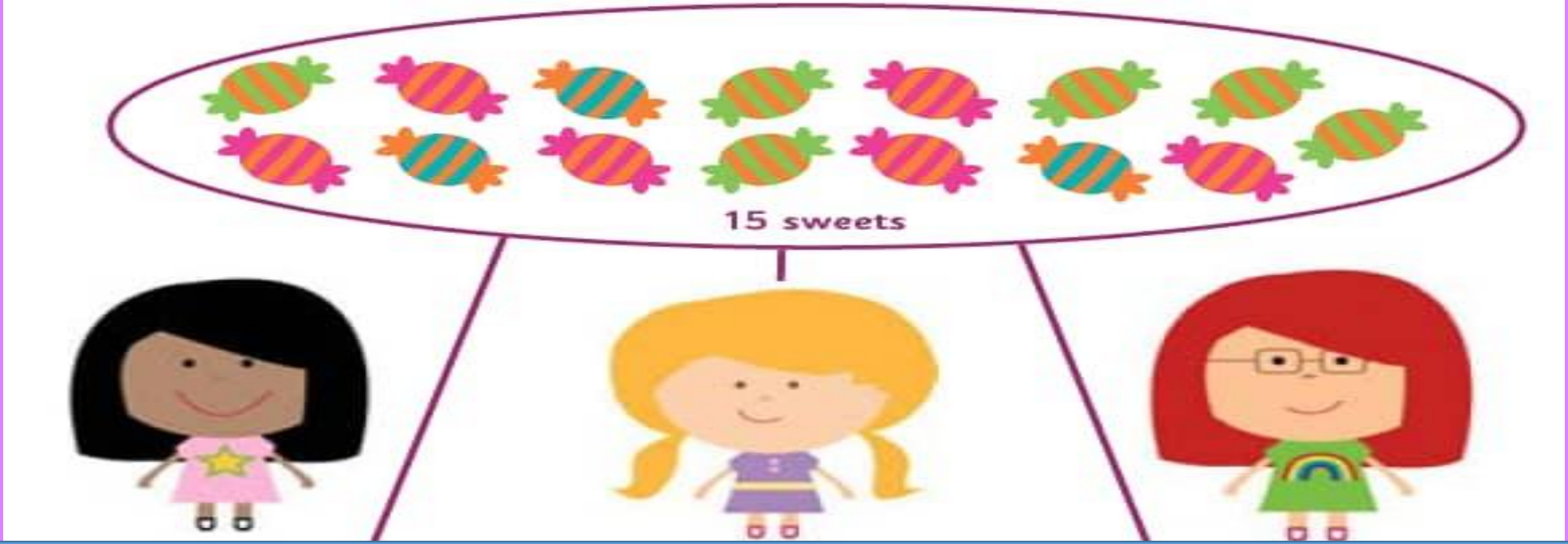

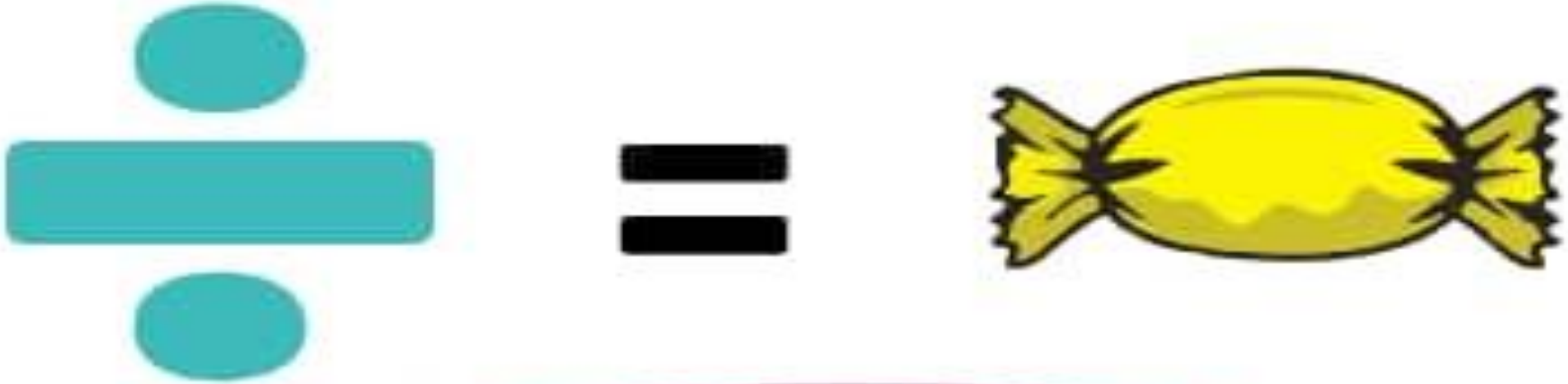

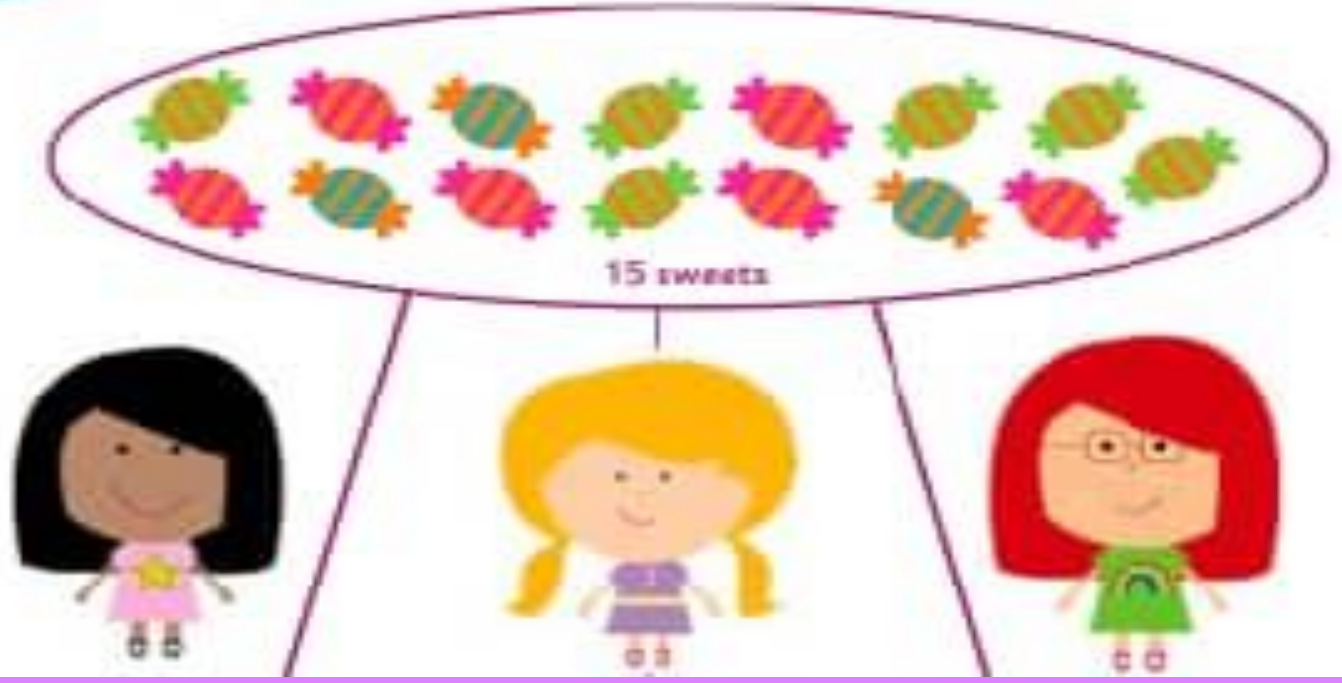

We have 15 sweets and there are 3 girls.

How many sweets should we give to each?

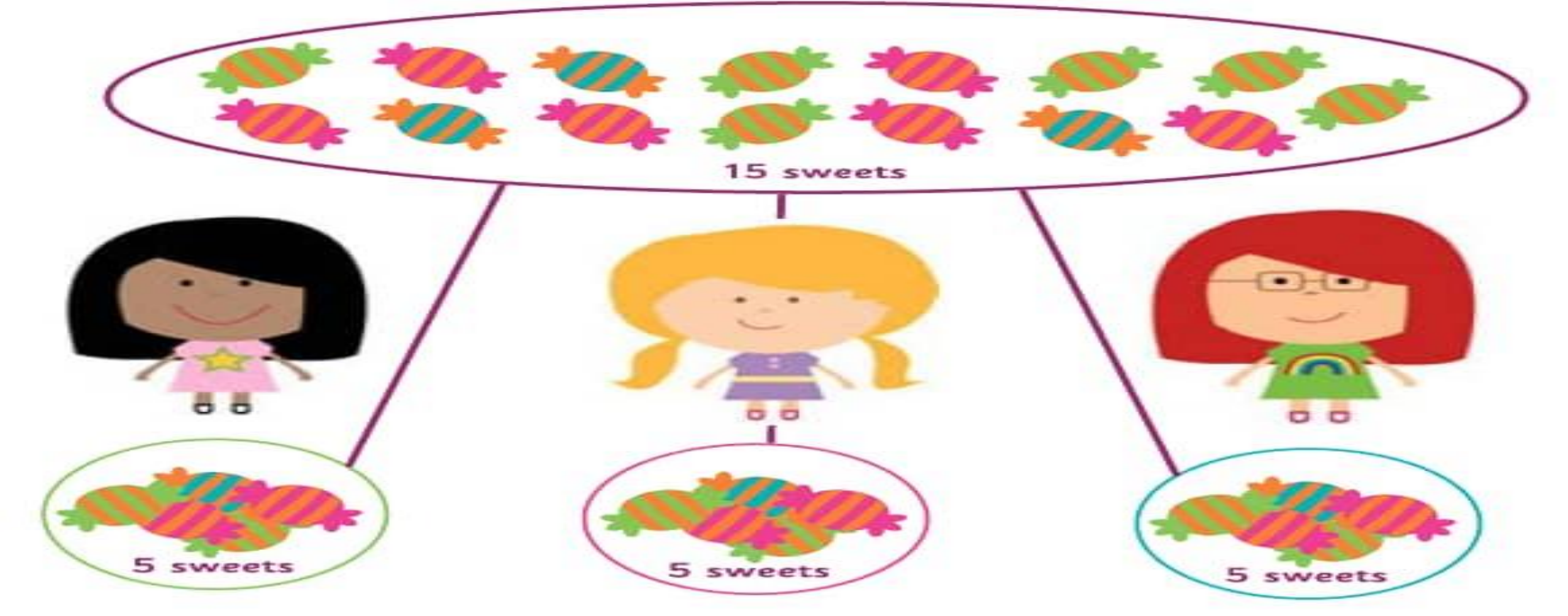

We want to divide the sweets between 3 girls.

15 divided by 3 equals 5.

15 ÷ 3 = 5

You Mary David Jake

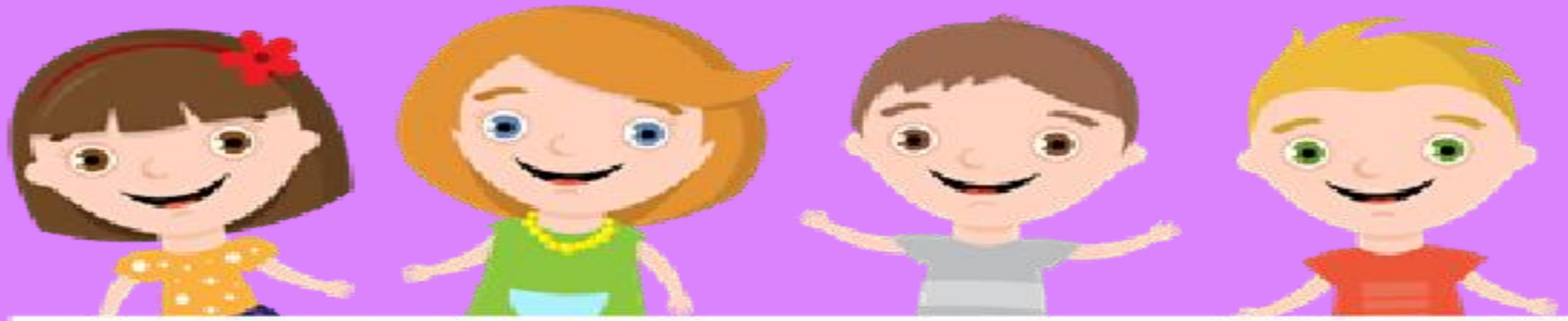

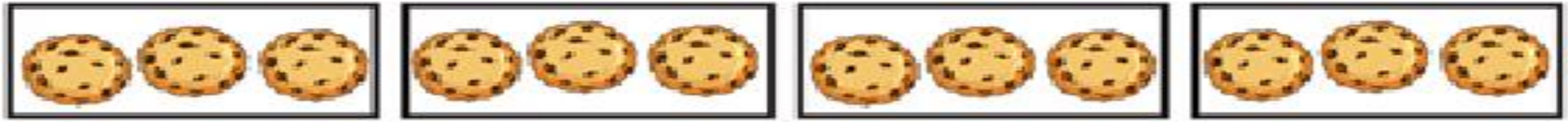

12 ÷ 4 = 3

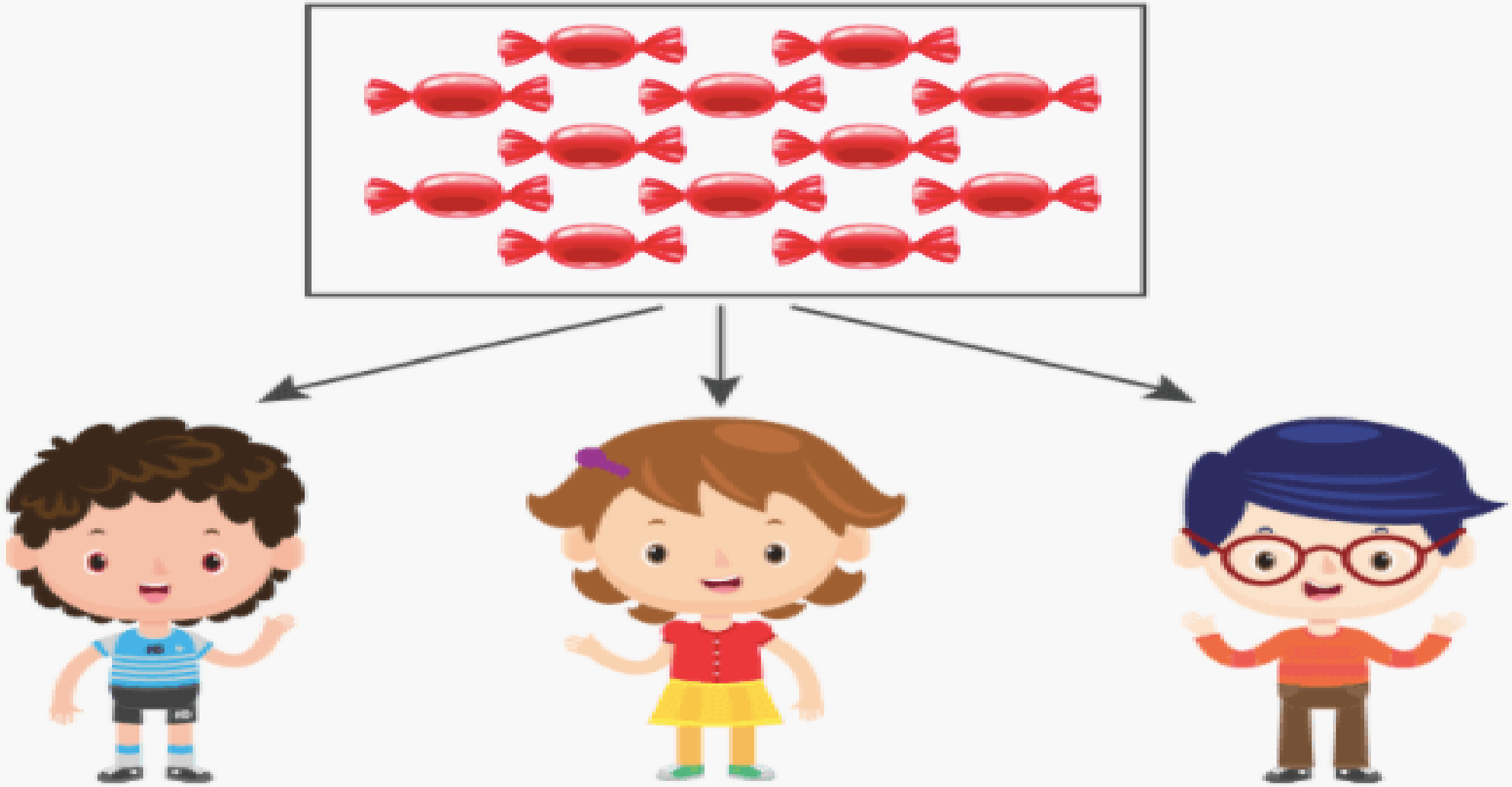

12 ÷ 3 = 4

Read and match.

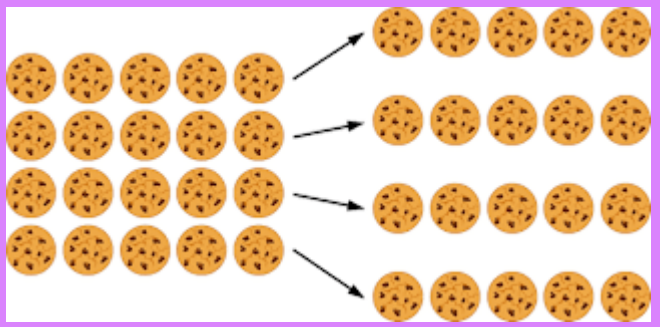

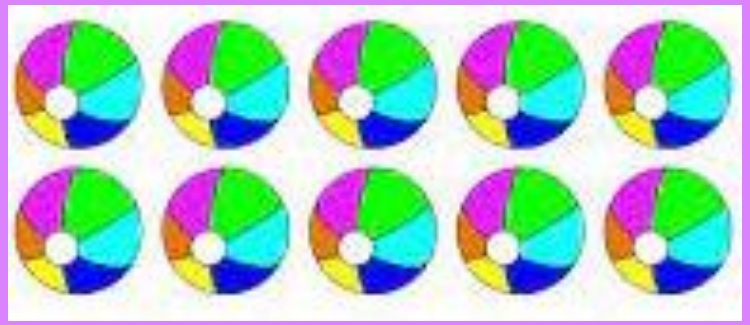

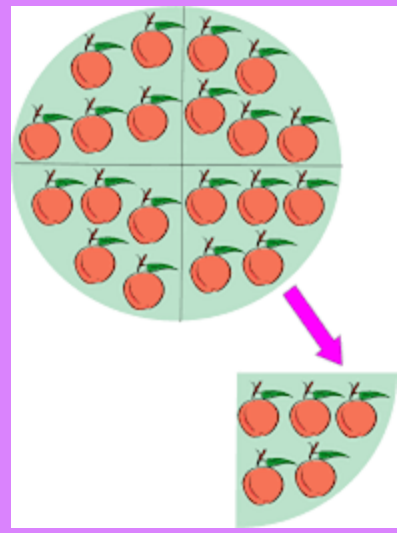

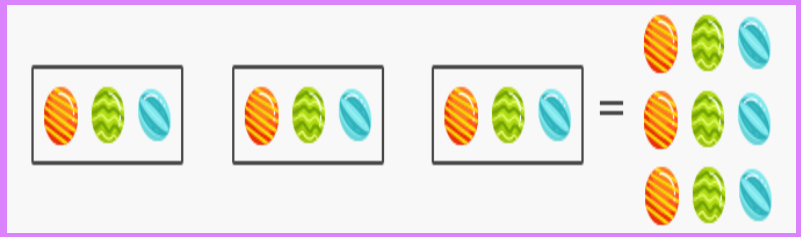

1. 16 divided by 4 equals 4.
2. 3 multiplied by 3 equals 9.
3. 20 divided by 4 equals 5.
4. 2 multiplied by 5 equals 10.

1. 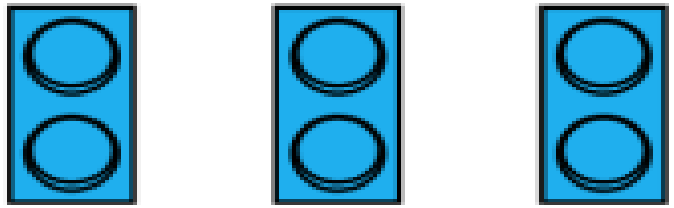

$3 \times 2 = \square$

2. 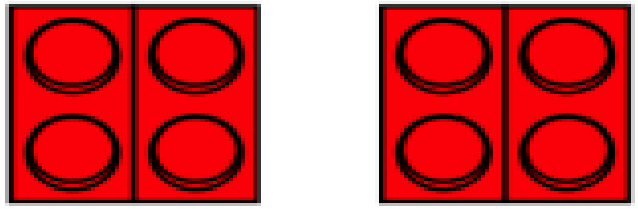

$2 \times 4 = \square$

3. 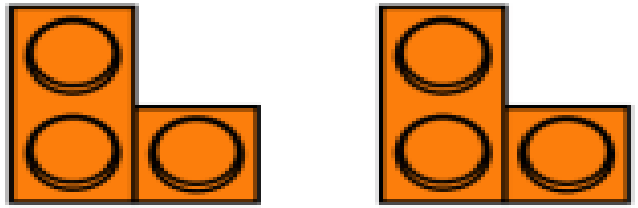

$2 \times 3 = \square$

4. 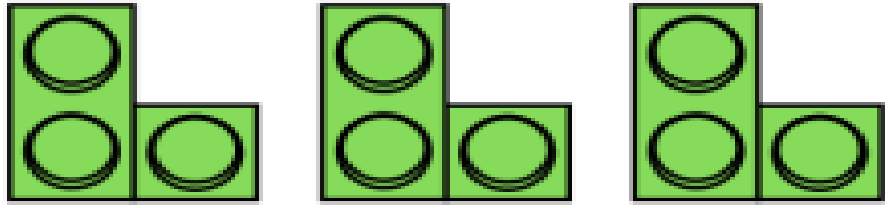

$3 \times 3 = \square$

5. 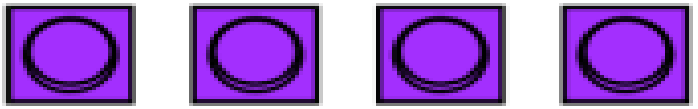

$4 \times 1 = \square$

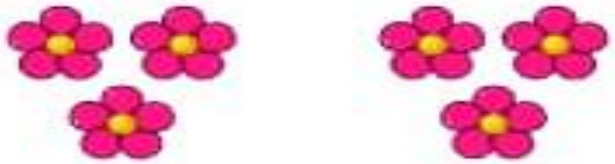

6 ÷ 3 = _____

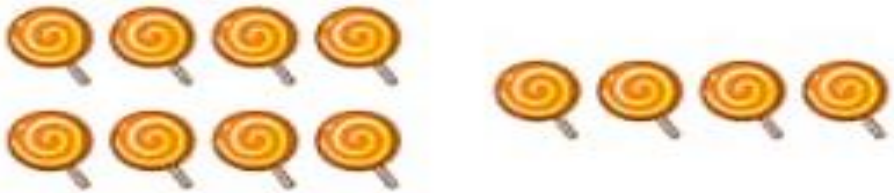

12 ÷ 4 = _____

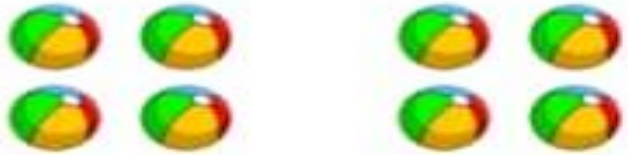

8 ÷ 4 = _____

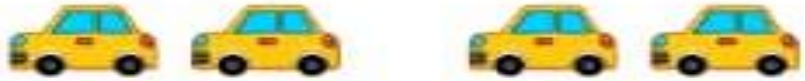

4 ÷ 2 = _____

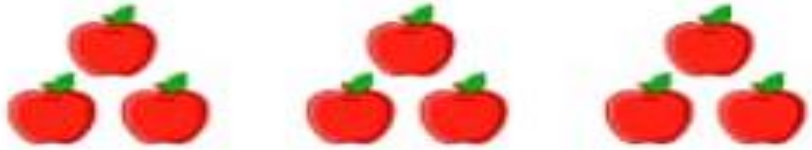

9 ÷ 3 = _____

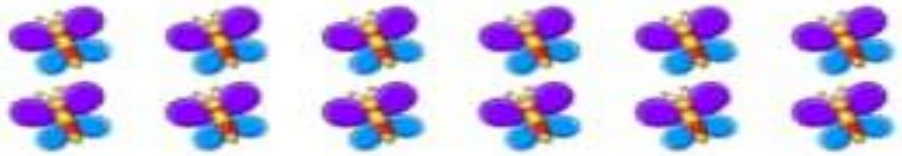

12 ÷ 2 = _____

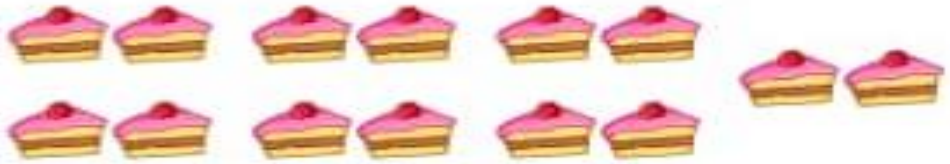

14 ÷ 2 = _____

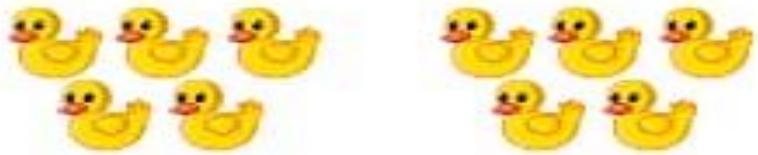

10 ÷ 5 = _____

Thank you

Thank you