# Explore addition

This is where you section ends. Duplicate this set of slides as many times you need to go over all your sections.

slidesmania.com

# Solve the problem :

There are 3 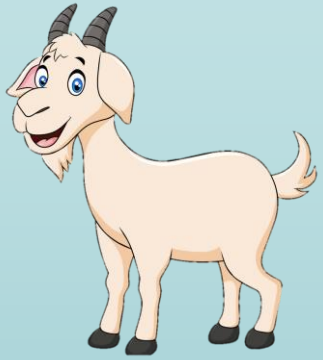

2 more 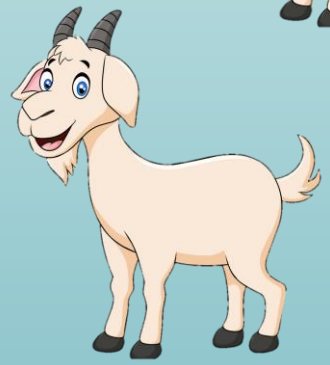 come .

How many in all ?

____ and ____ is ____

slidesmania.com

# Solve the problem :

There are 4 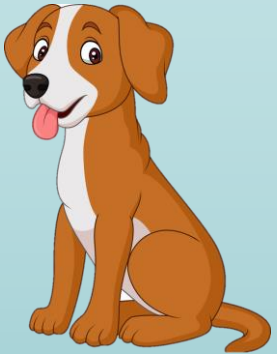

4 more 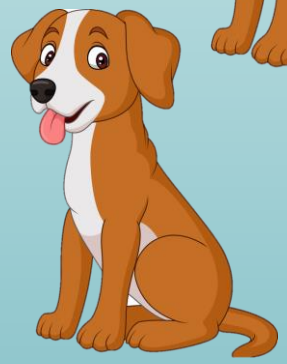 come .

How many in all ?

____ and ____ is ____

slidesmania.com

# Solve the problem :

There are 6 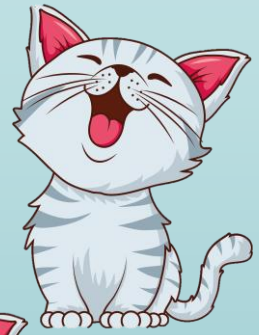

3 more 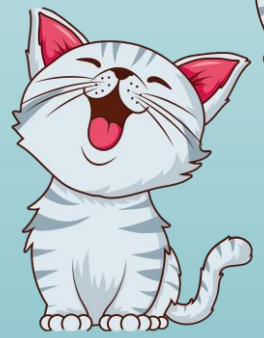 come .

How many in all ?

____ and ____ is ____

slidesmania.com

# Solve the problem :

There are 6 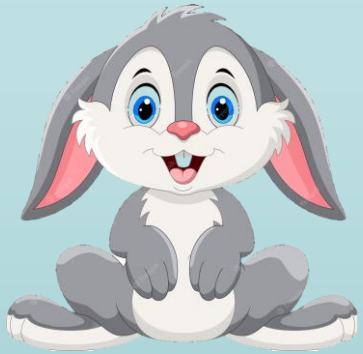

3 more 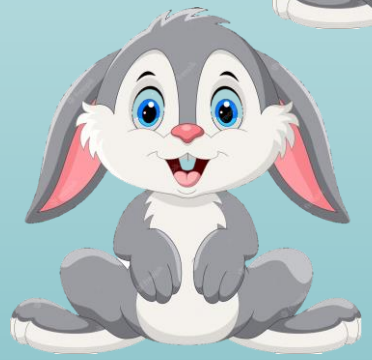 come .

How many in all ?

____ and ____ is ____

slidesmania.com

# Quiz

slidesmania.com

# Tell a math's story about the picture :

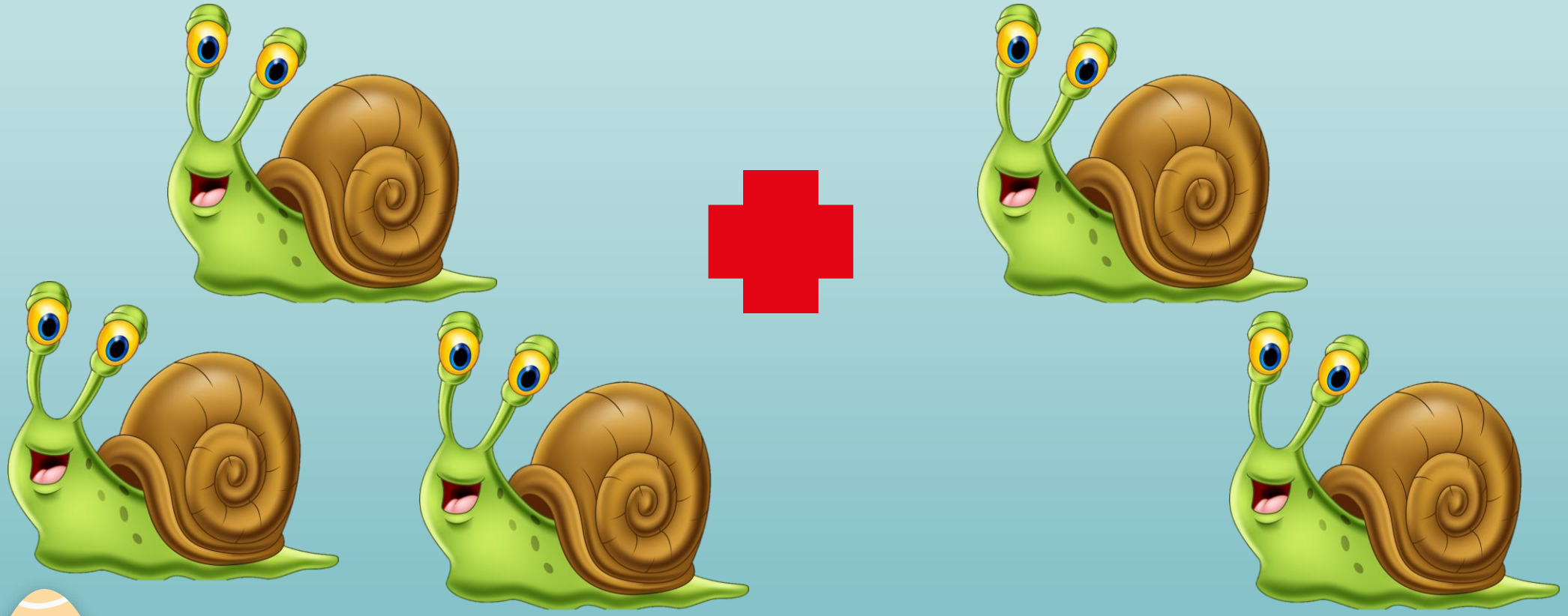

slidesmania.com

# Tell a math's story about the picture :

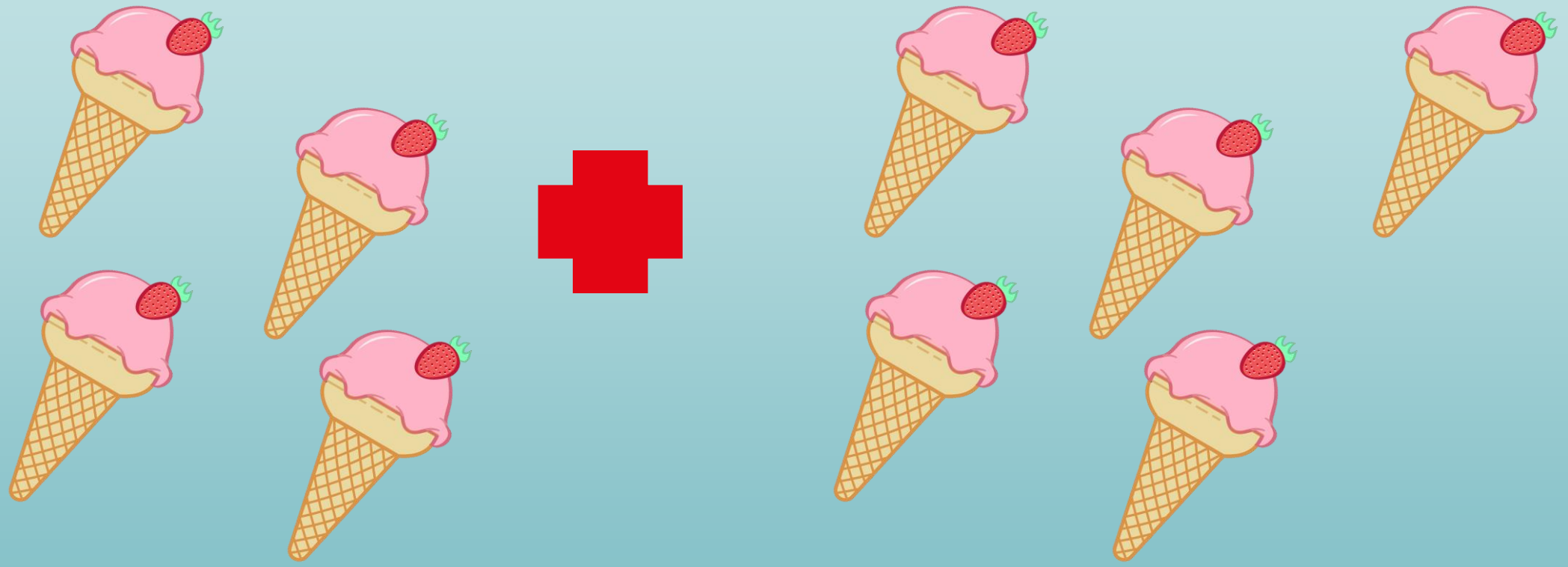

slidesmania.com

# Now draw a picture and tell a story :

slidesmania.com