2.1. 11 to 20 again

Remember

Two-digit numbers are made up of tens and ones.

Write how many tens and how many ones.

Write the number.

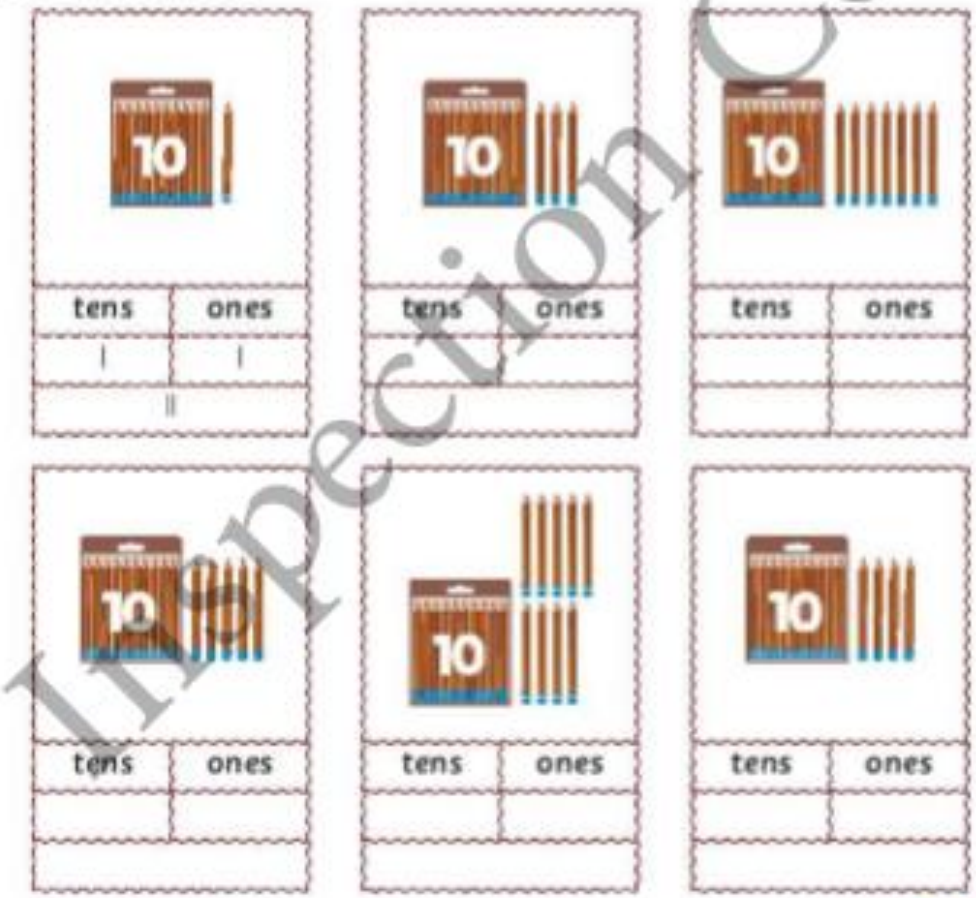

Inspection Copy

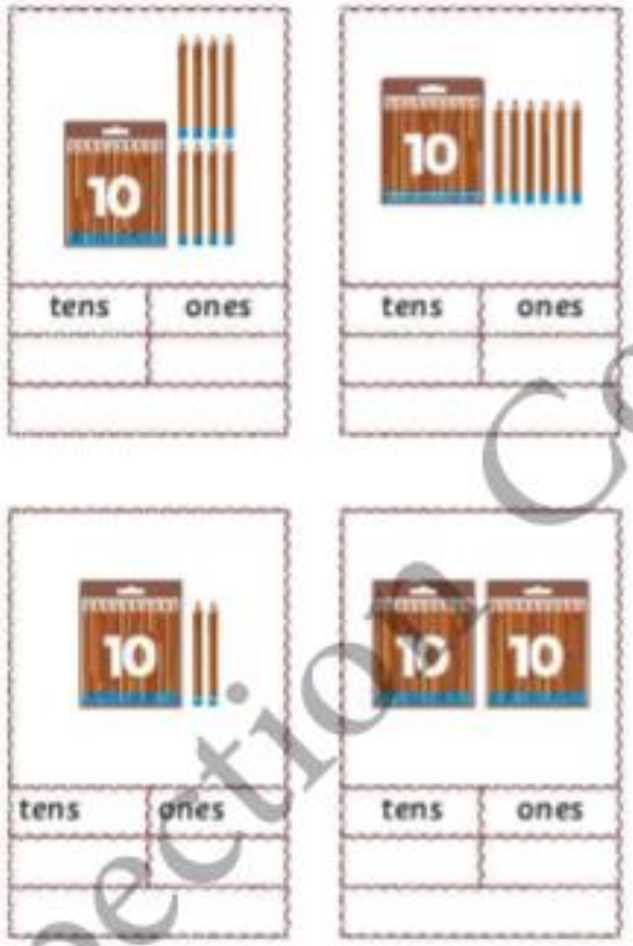

Inspection Copy