1.1. Number

Hundreds, tens and ones

Remember

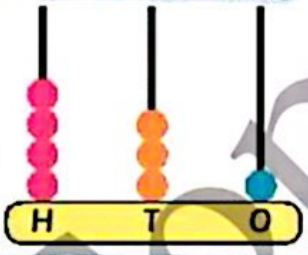

An abacus uses beads to represent numbers. Each stick has a different value. On these abacuses, they are hundreds, tens and ones.

1)

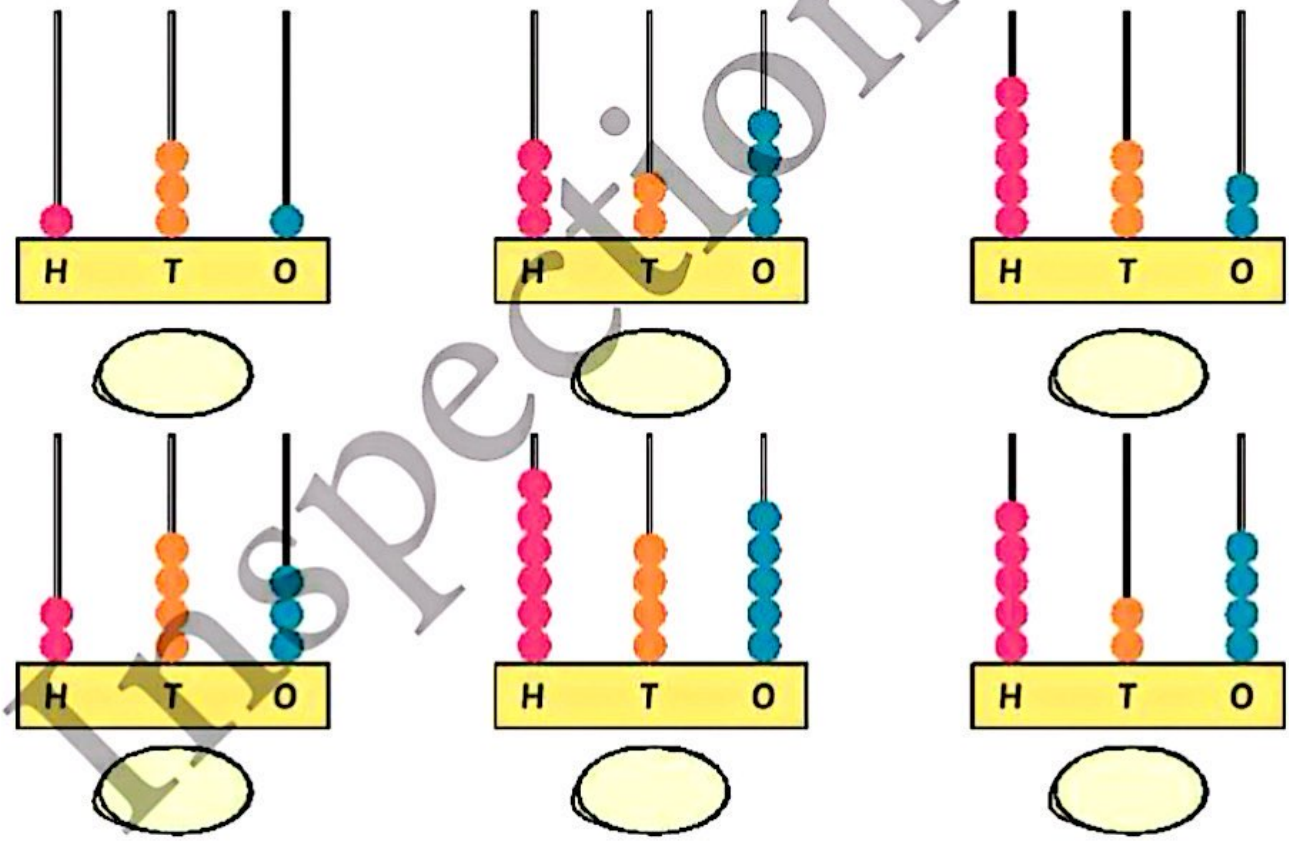

The number of beads in each tower of the abacus tells you how many hundreds, tens and ones are in each number. Write a list of the numbers shown.

2) Put the numbers in order from the smallest to the largest.

Inspection Copy

Scanned with CamScanner