1.2. How many?

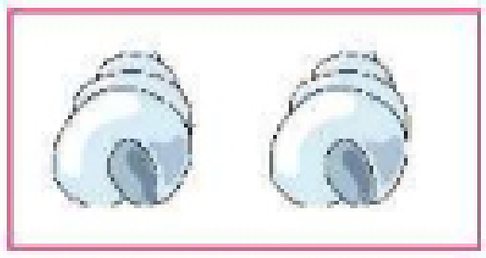

How many in each group?

_____

- - - - - - - - - - -

_____

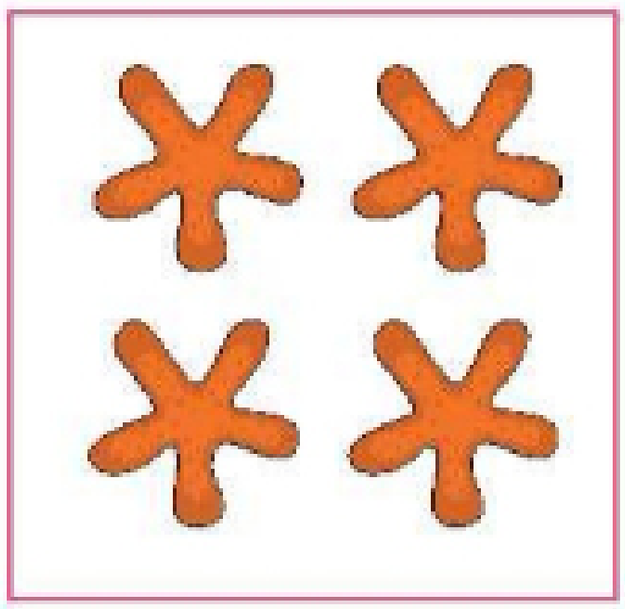

_____

- - - - - - - - - - -

_____

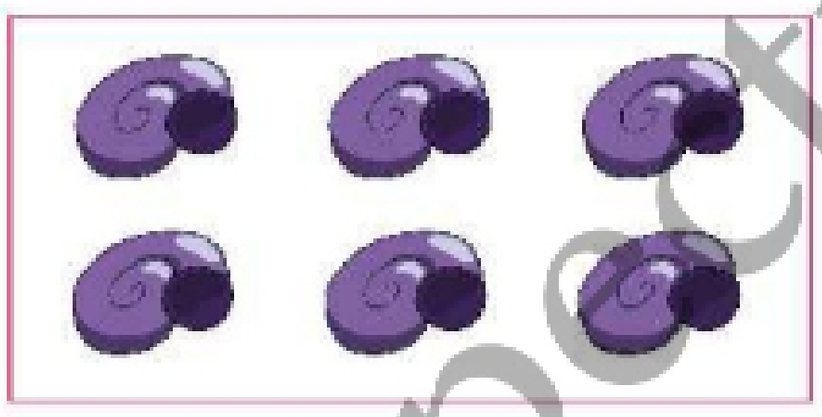

_____

- - - - - - - - - - -

_____

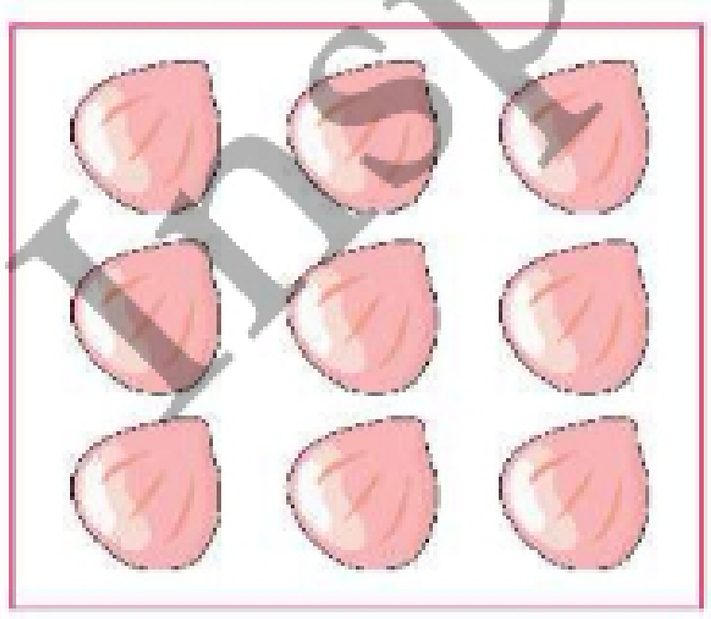

_____

- - - - - - - - - - -

_____

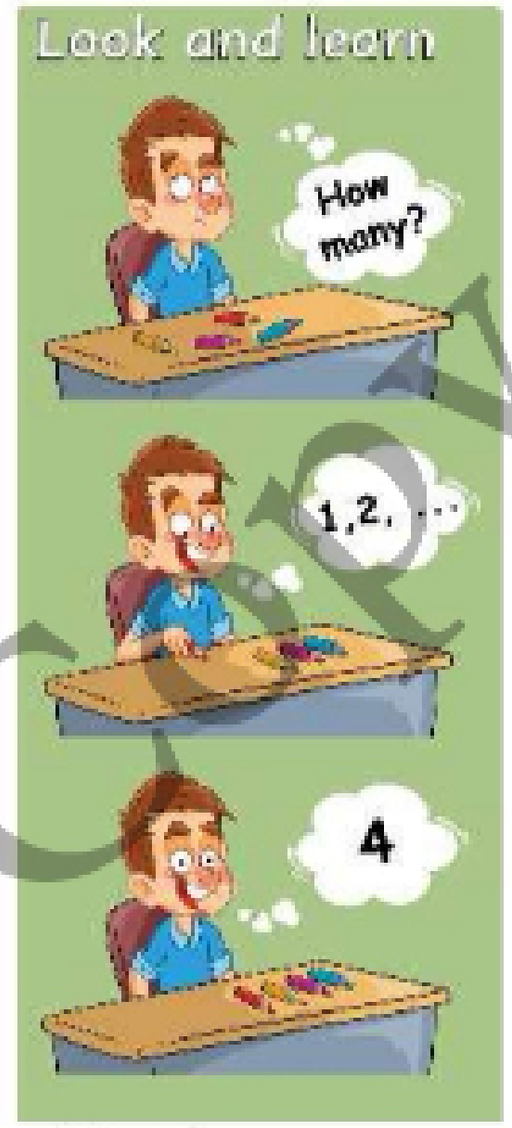

Count.

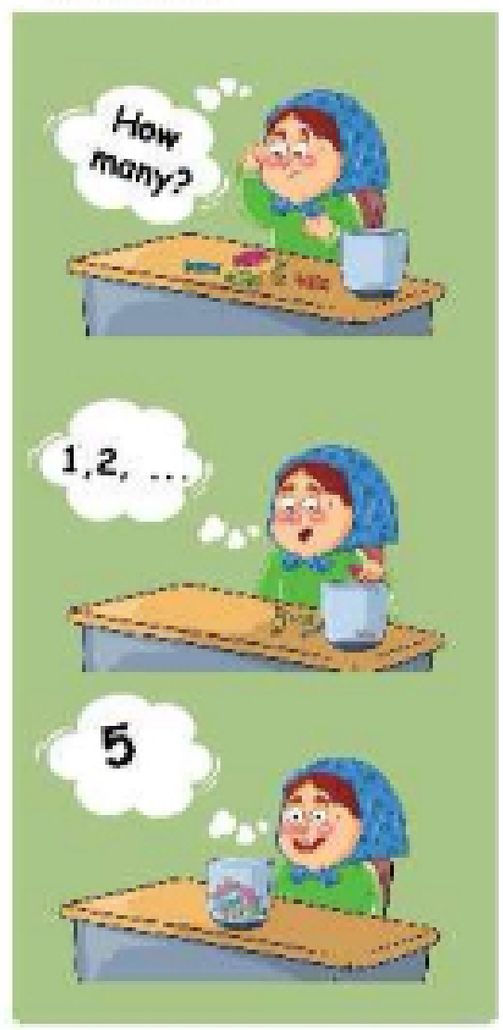

Inspection Copy