2.1. 11 to 20 again

Remember

Two-digit numbers are made up of tens and ones.

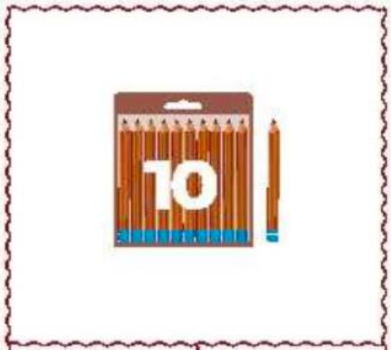

Write how many tens and how many ones.

Write the number.

tens	ones
I	I

11

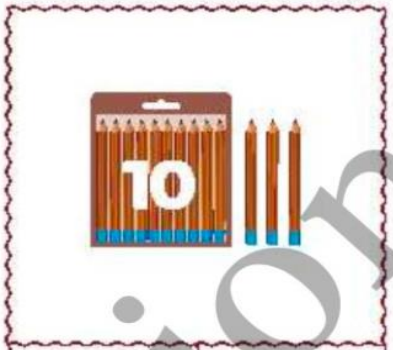

tens	ones
1	3

13

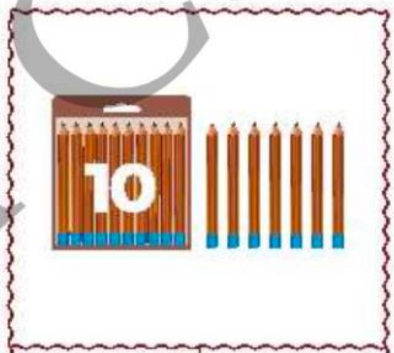

tens	ones
1	7

17

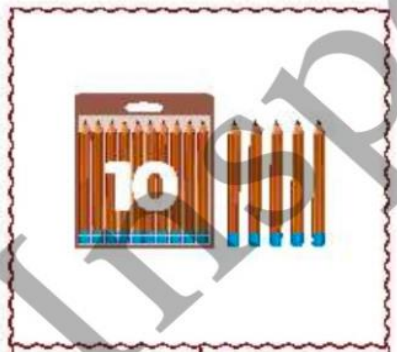

tens	ones
1	5

15

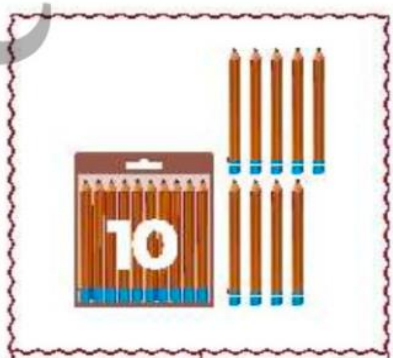

tens	ones
1	9

19

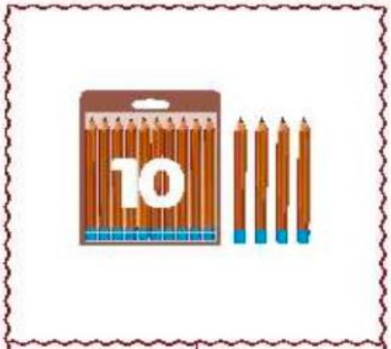

tens	ones
1	4

14

Inspection Copy

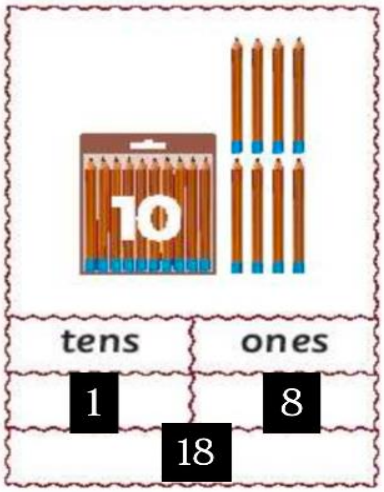

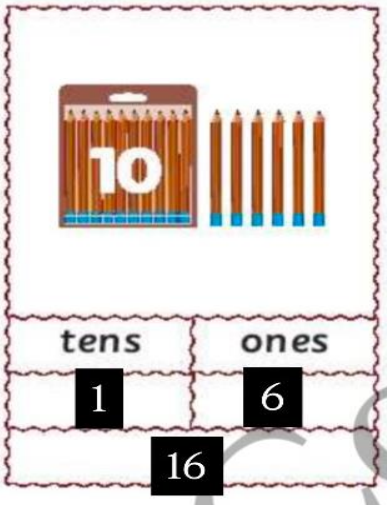

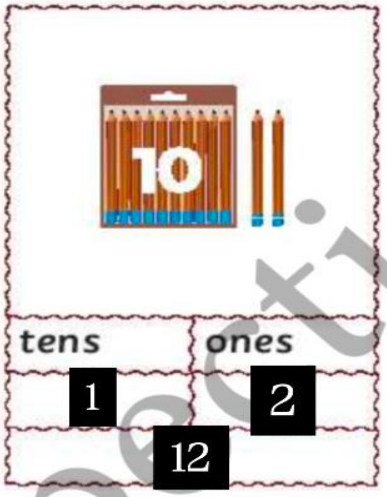

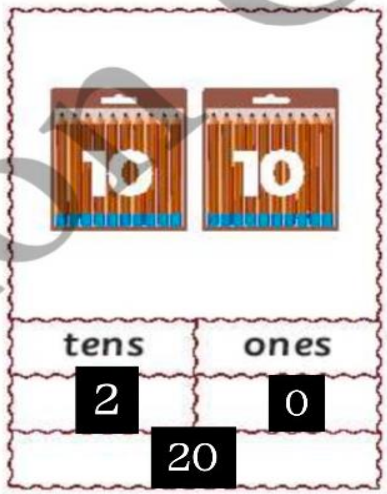

Inspection Copy

2.2. Estimating

Remember

An estimate does not have to be the right answer.

Guess how many 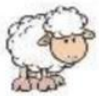 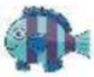 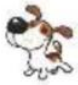 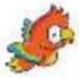 before you count.

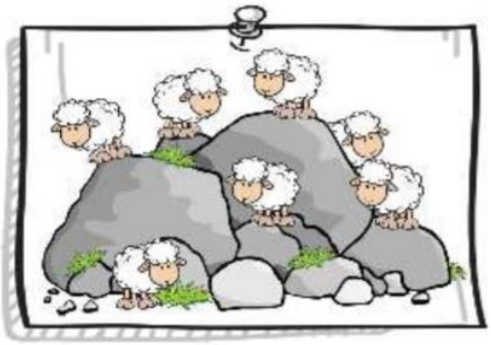

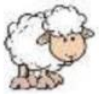 Guess 7 Count 7

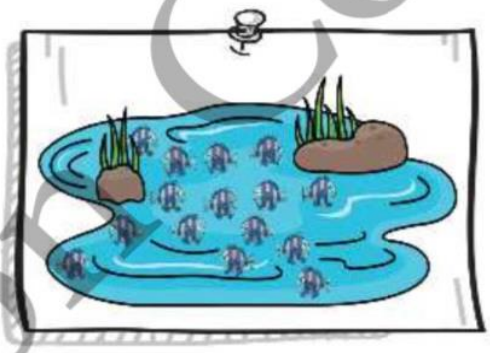

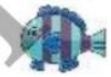 Guess 14 Count 15

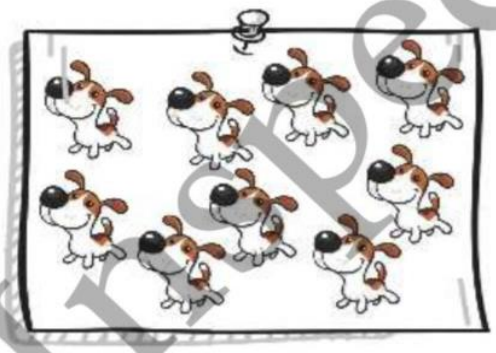

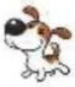 Guess 9 Count 9

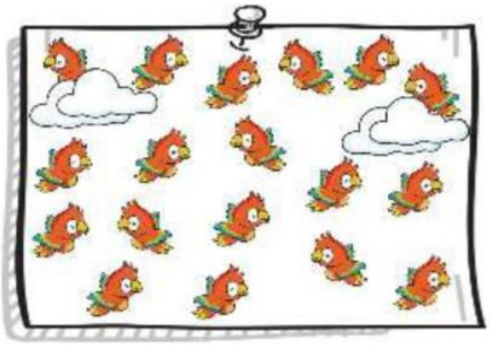

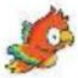 Guess 17 Count 18

Inspection Copy