Level: Movers1

Alavi

Full Name: .....

Date: 03 /10/18

Topic: Math

Calculate the area of the rectangles below.

1

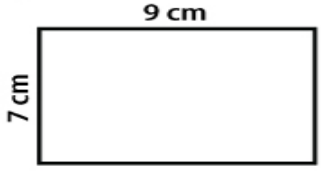

Area = _____

2

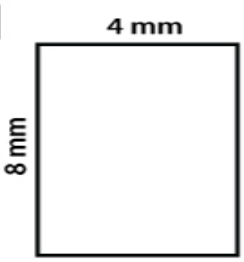

Area = _____

3

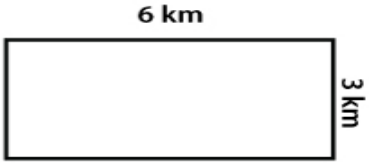

Area = _____

4

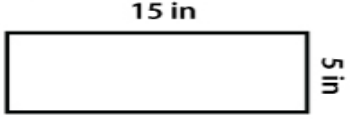

Area = _____

5

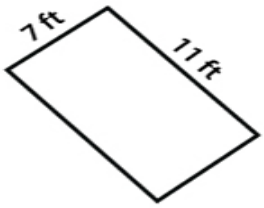

Area = _____

6

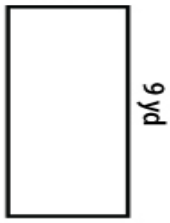

Area = _____

7

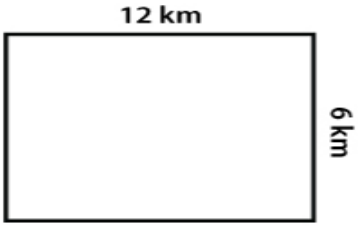

Area = _____

8

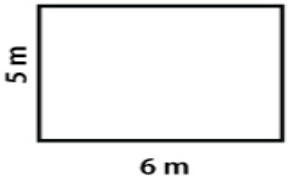

Area = _____

Comment:

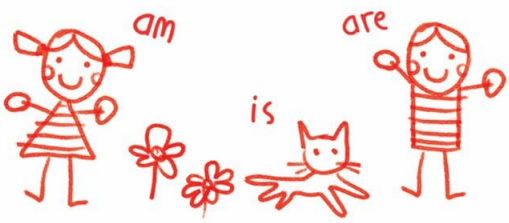