Show addition

Write the number sentence.

1) 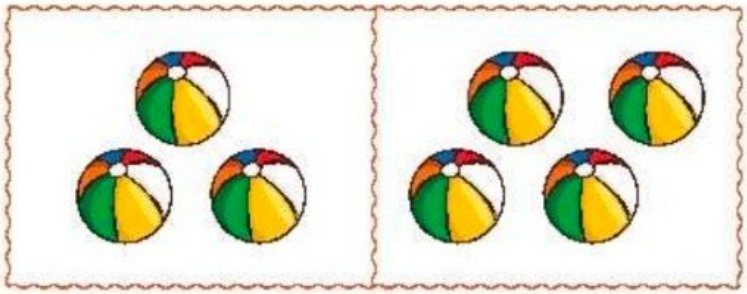

3 + 4 = 7

2) 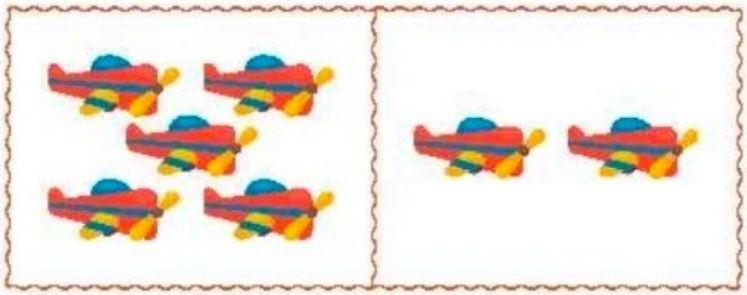

..... + ... = ...

3) 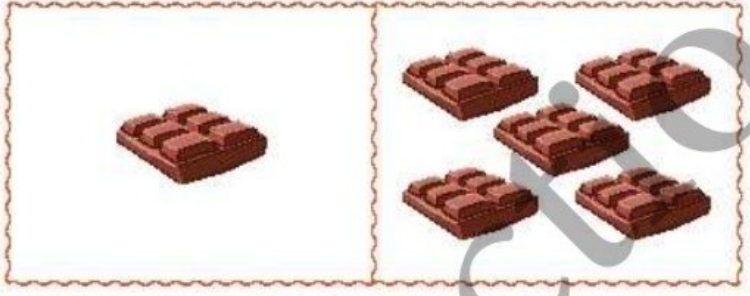

..... + ... = ...

4) 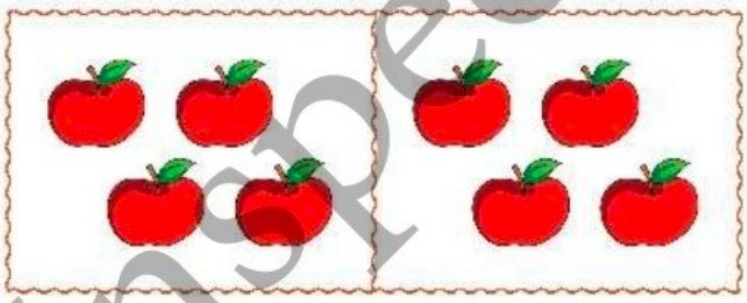

..... + ... = ...

5) 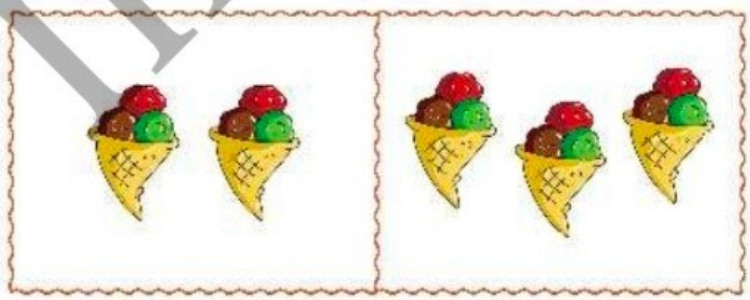

..... + ... = ...

Inspection Copy