Count the blocks and write the number.
Circle odd or even.

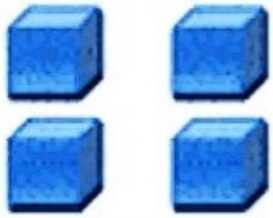	____	odd even
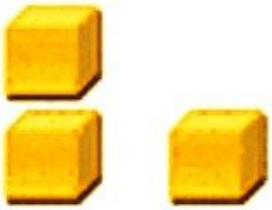	____	odd even
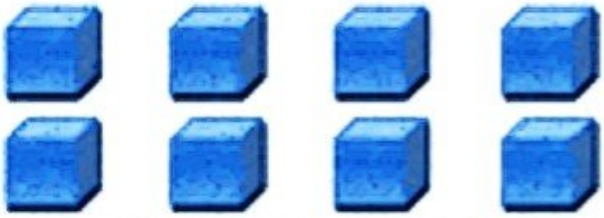	____	odd even
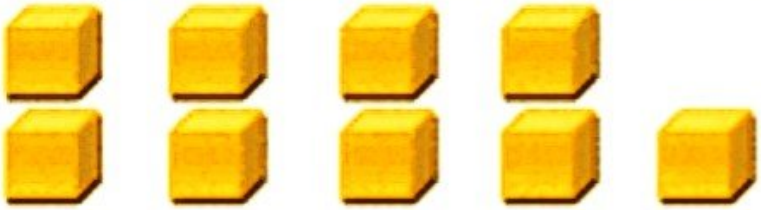	____	odd even
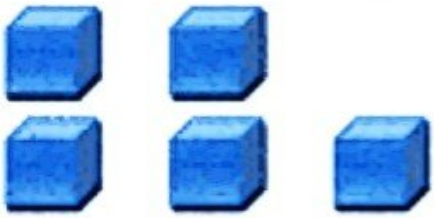	____	odd even
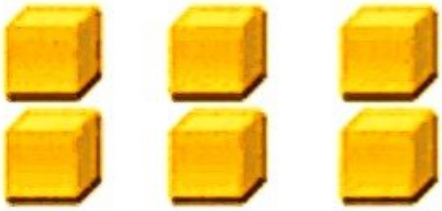	____	odd even