4.2. More and fewer

Let's observe.

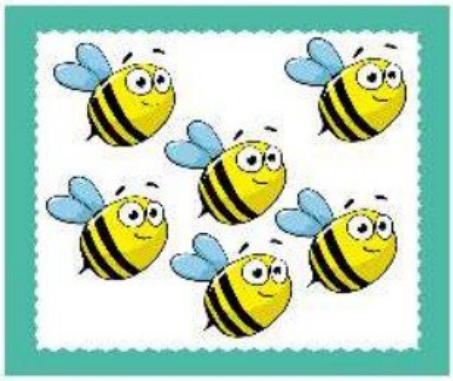

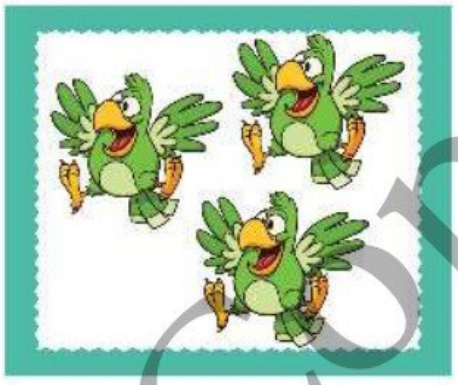

There are 6 bees and 3 birds.

The bees are more than the birds.

The birds are fewer than bees.

Circle the group with more pears.

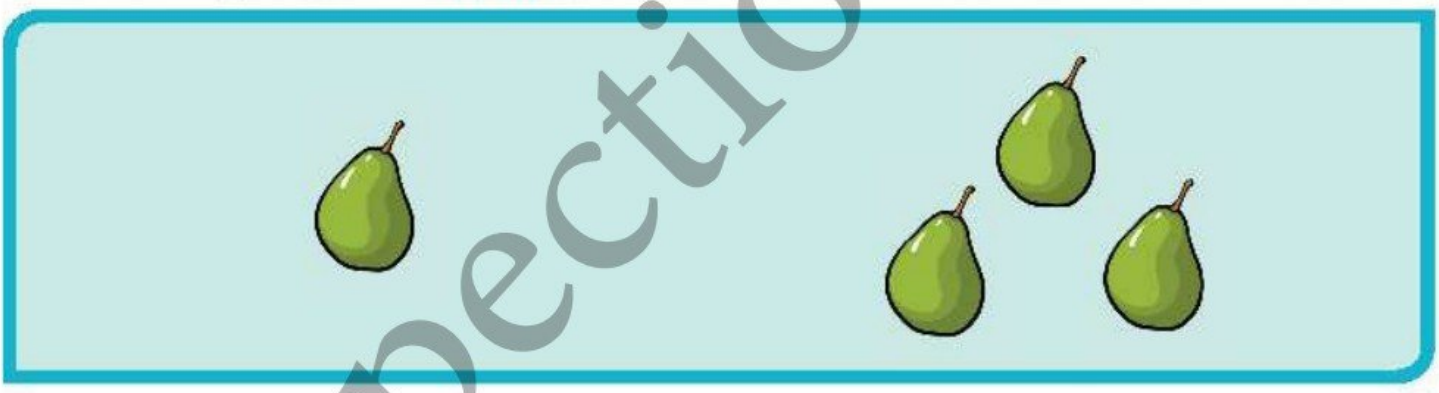

Circle the group with fewer apples.

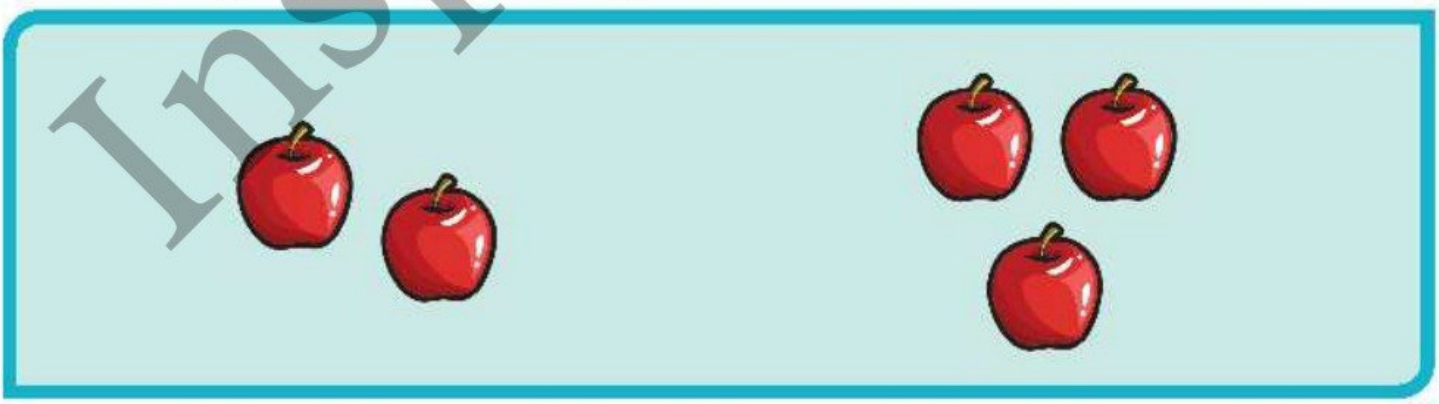

Inspection Copy

Colour the tree with more apples.

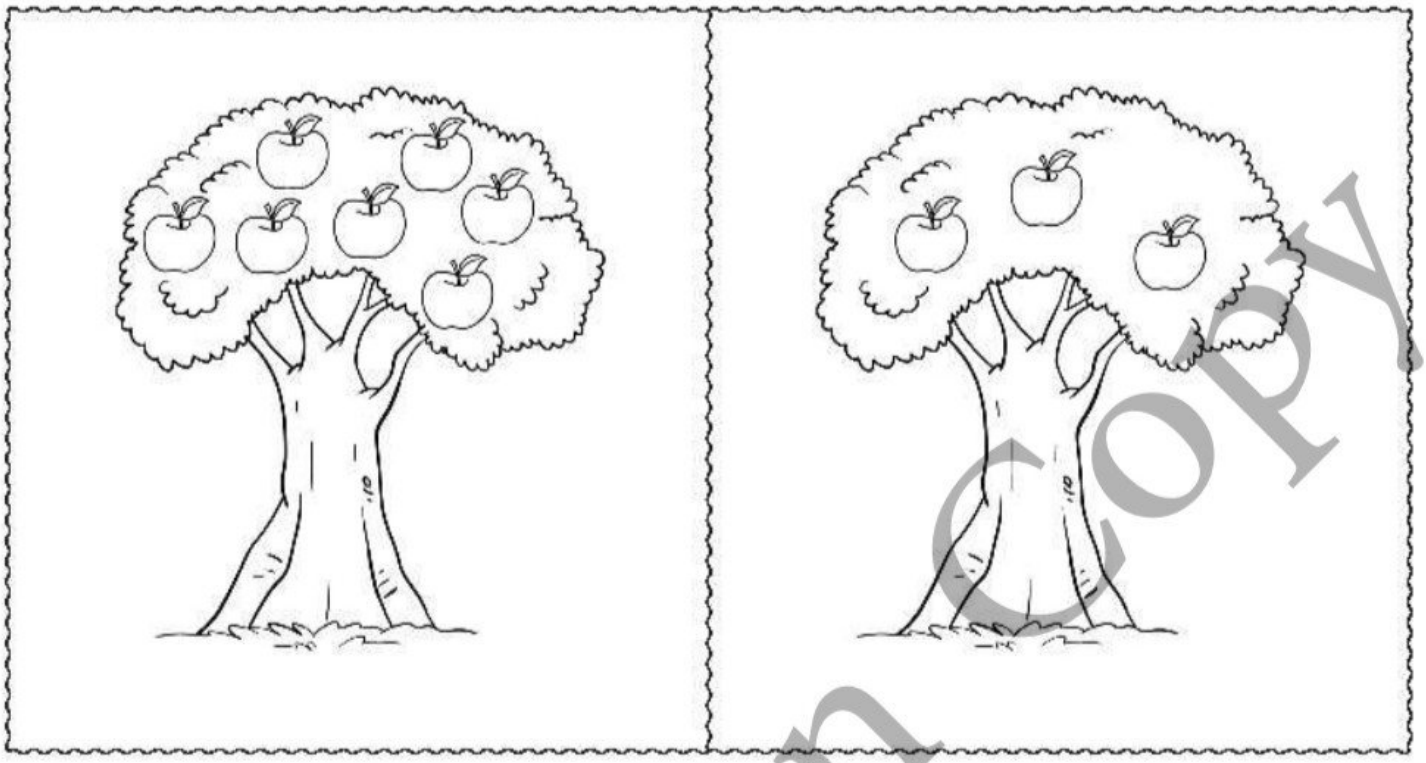

Colour the plate with more cupcakes.

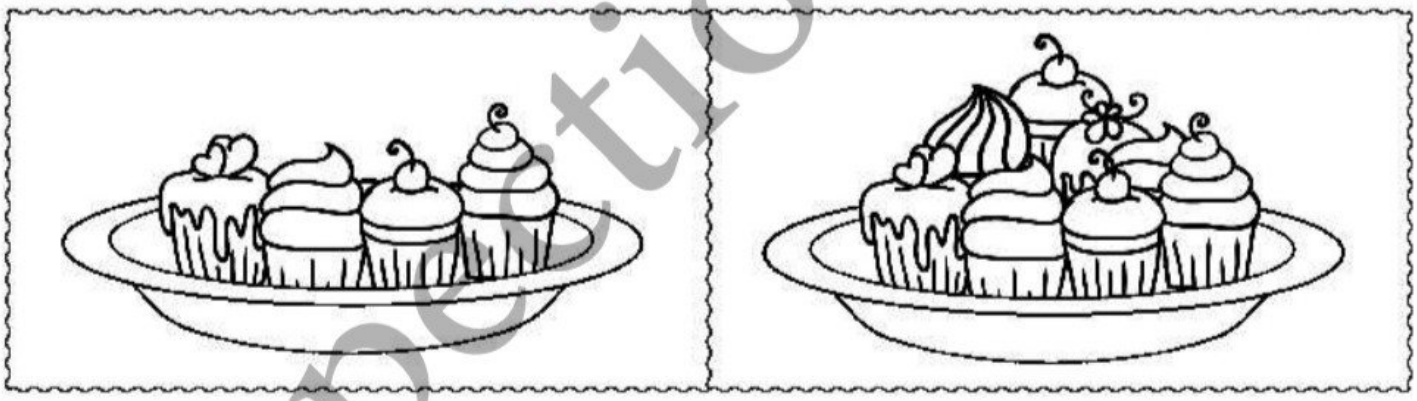

Draw a plant with fewer flowers than the first plant.

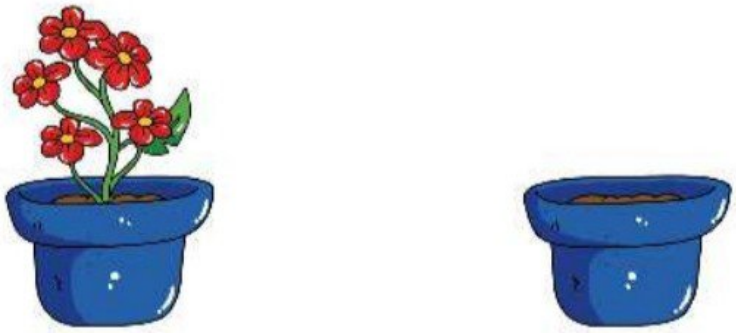

Inspection Copy