Look at the scales on the measuring equipment on the page opposite.
Match each ingredient to the equipment showing the same amount.
Write the number of the ingredient and the letter of the equipment.

1
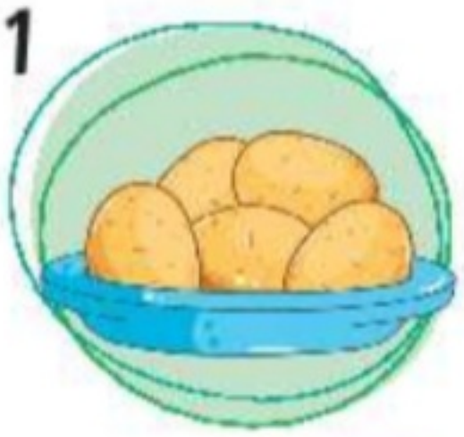
1.3 kg

2
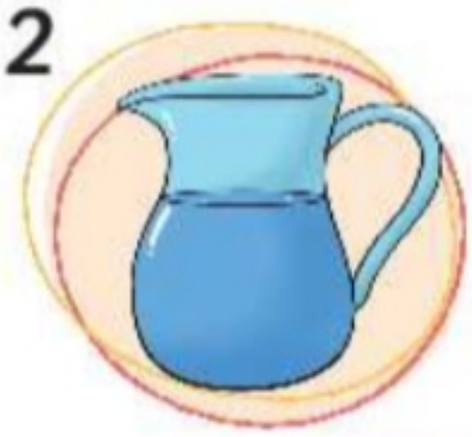
850 ml

3
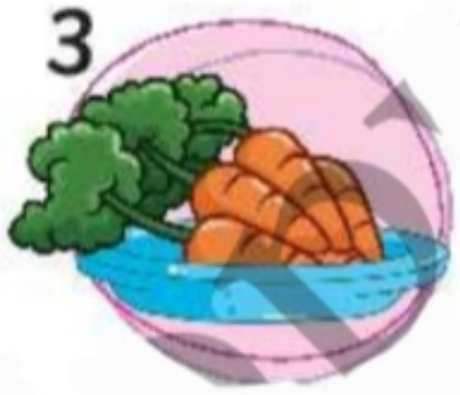
950 g

4
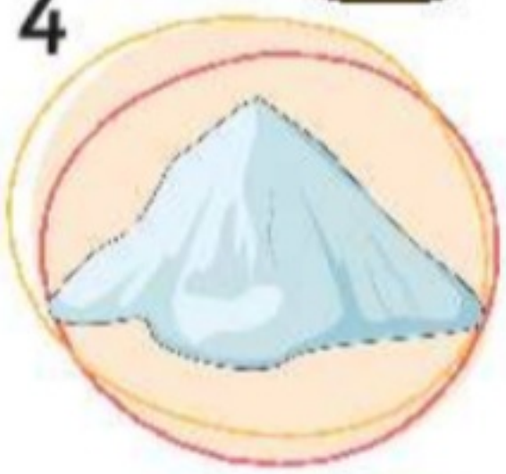
275 g

5
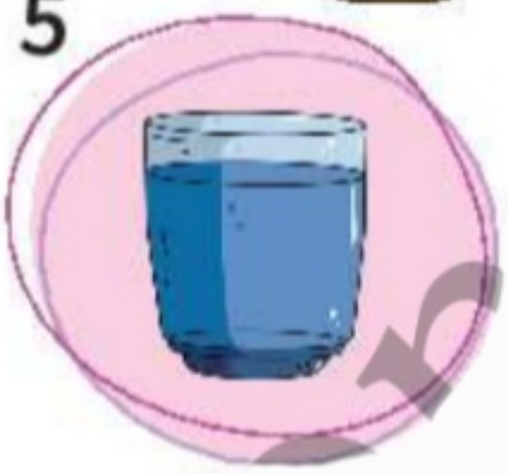
0.33 g

6
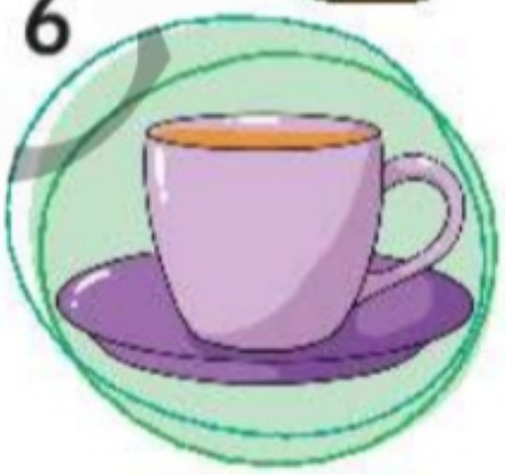
280 ml

7
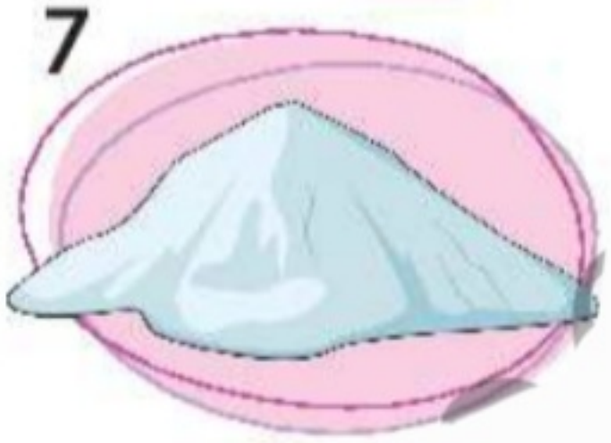
2.4 kg

8
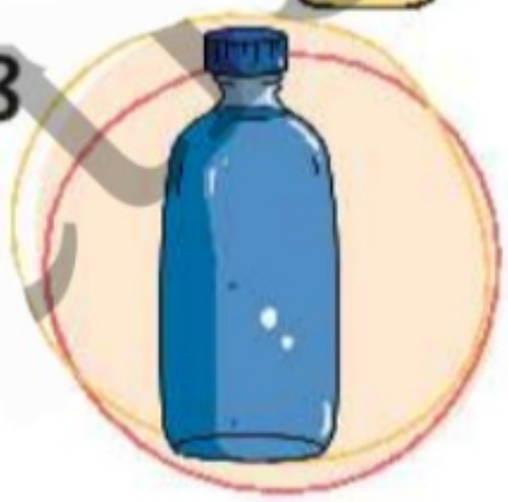
1.81

9
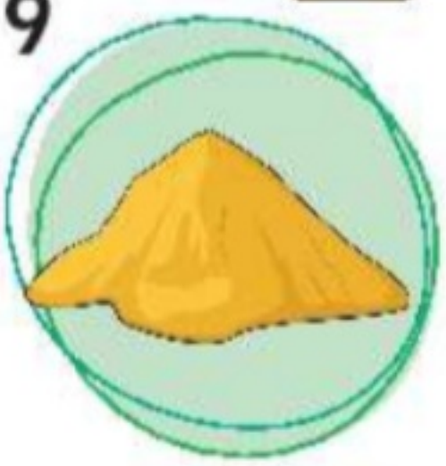
68 g

10
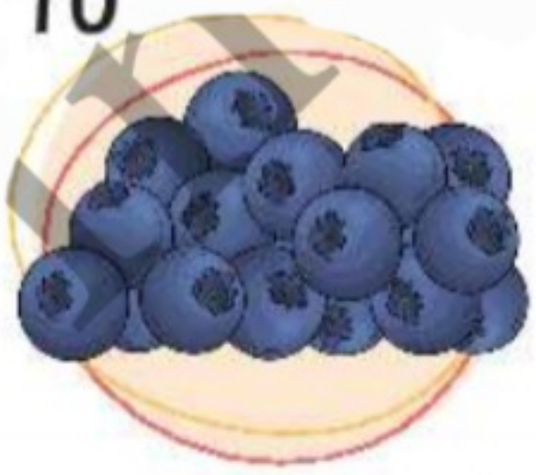
1.72 kg

11
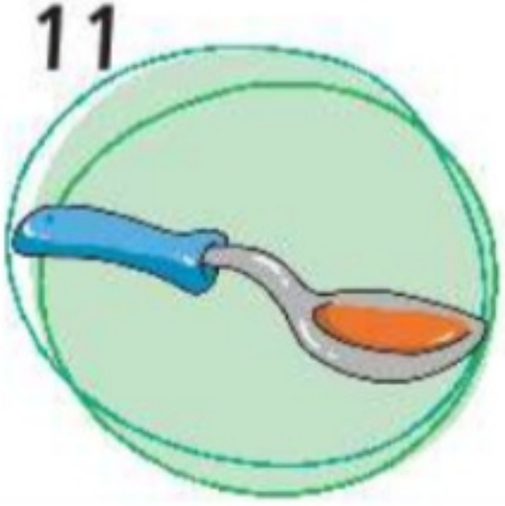
25 ml

12
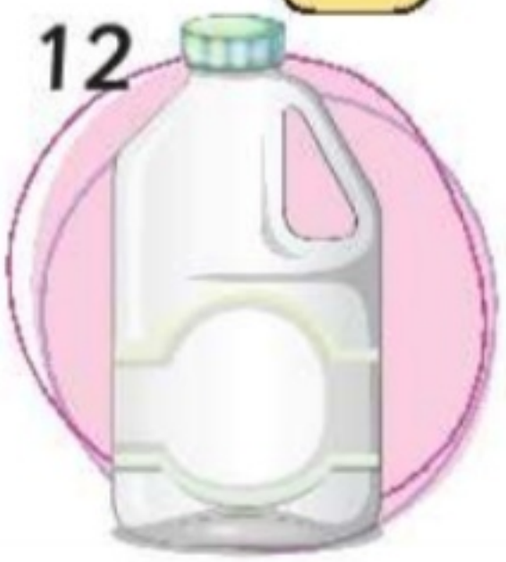
4.61

(a)

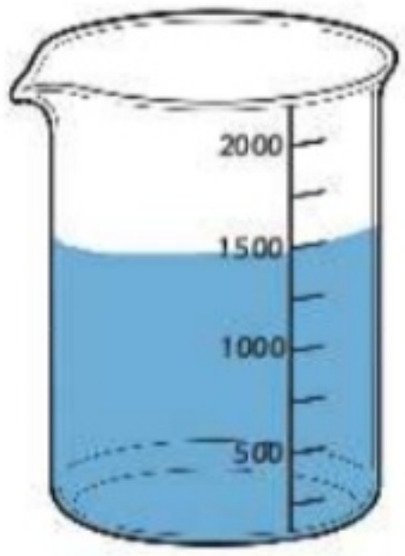

(b)

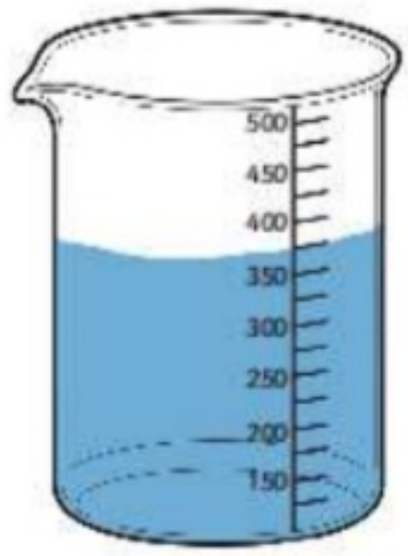

(c)

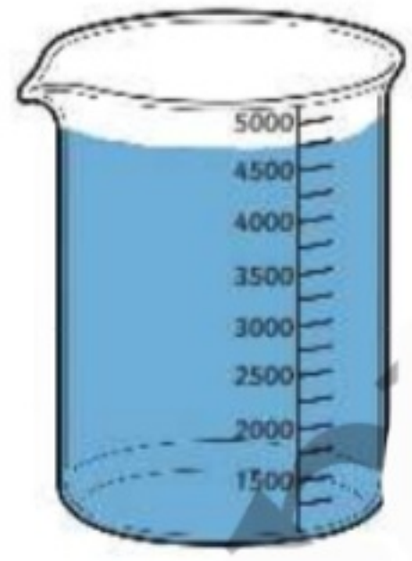

(d)

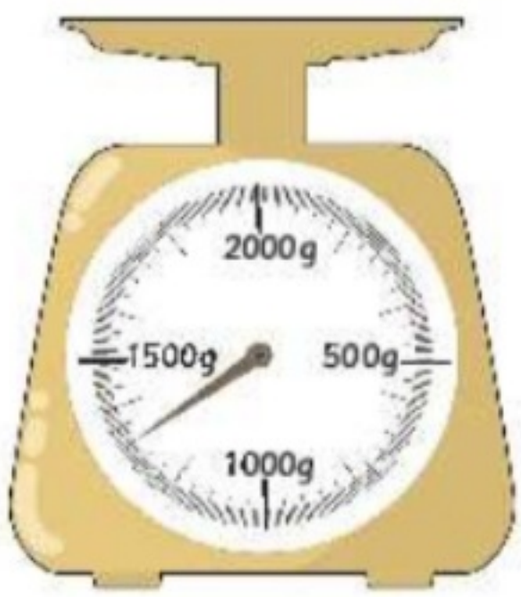

(e)

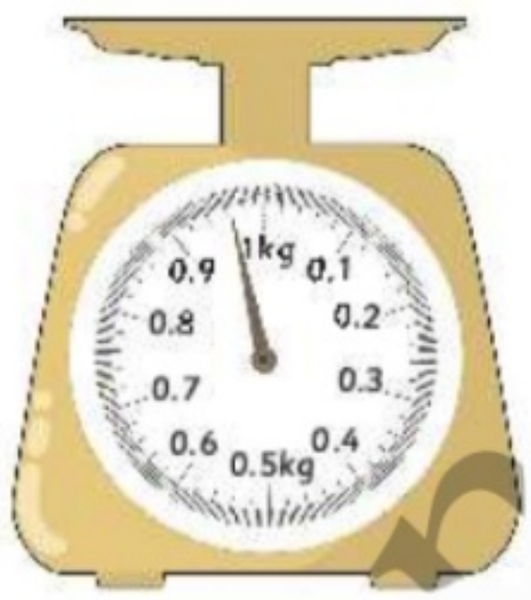

(f)

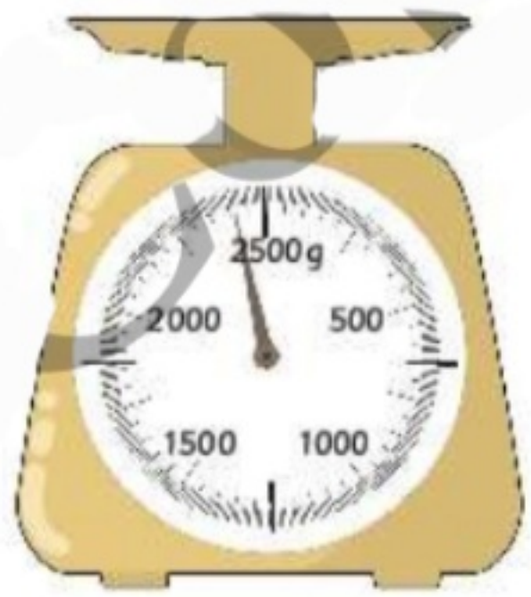

(g)

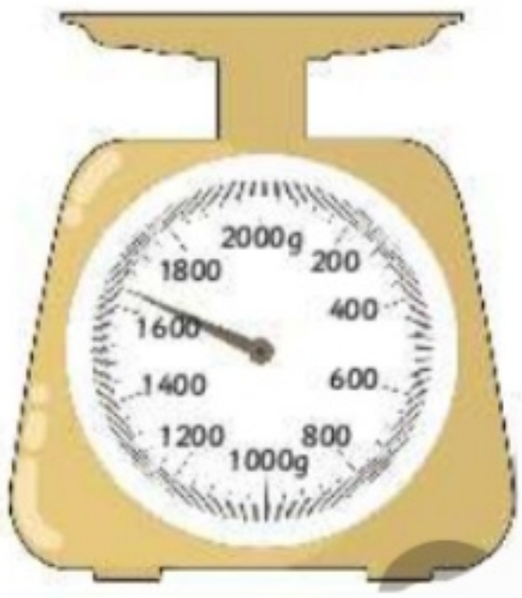

(h)

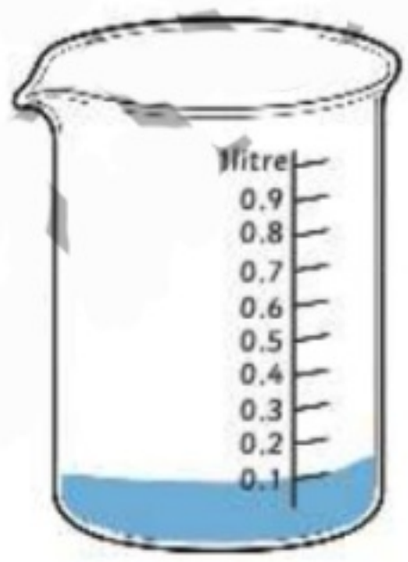

(i)

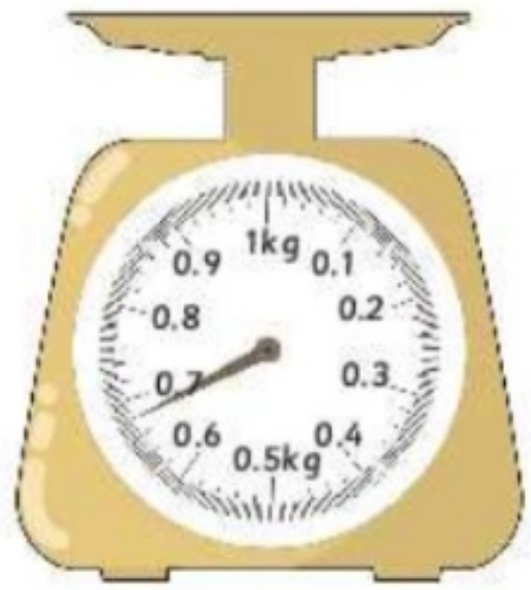

(j)

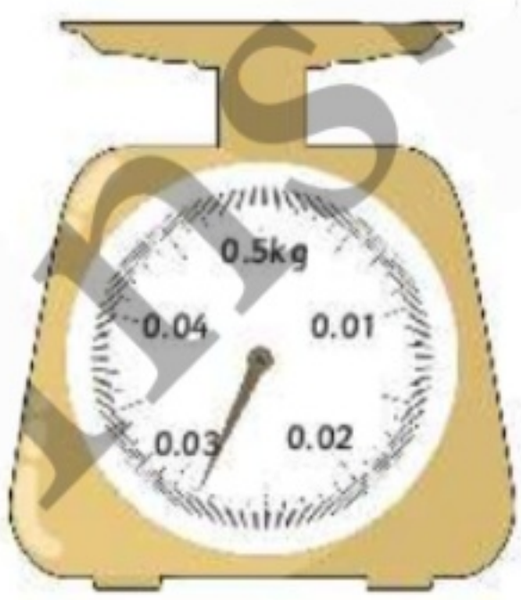

(k)

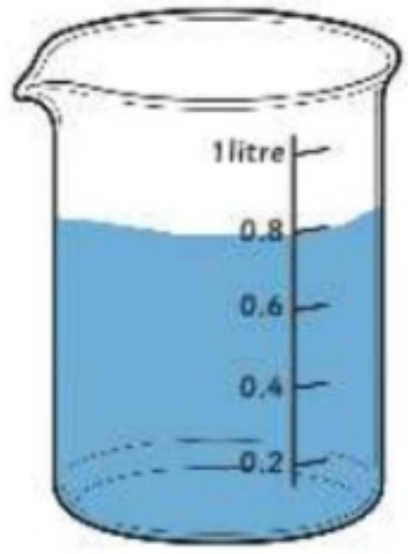

(l)

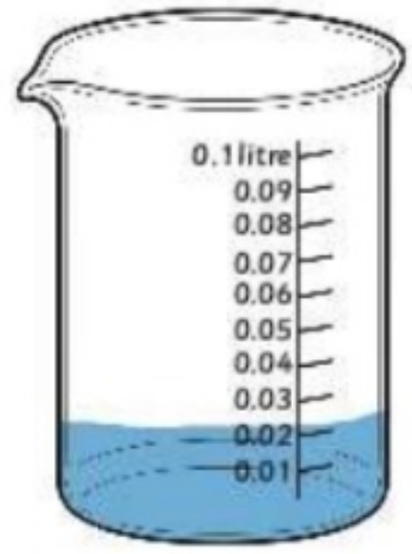

This is a recipe for vegetable soup.

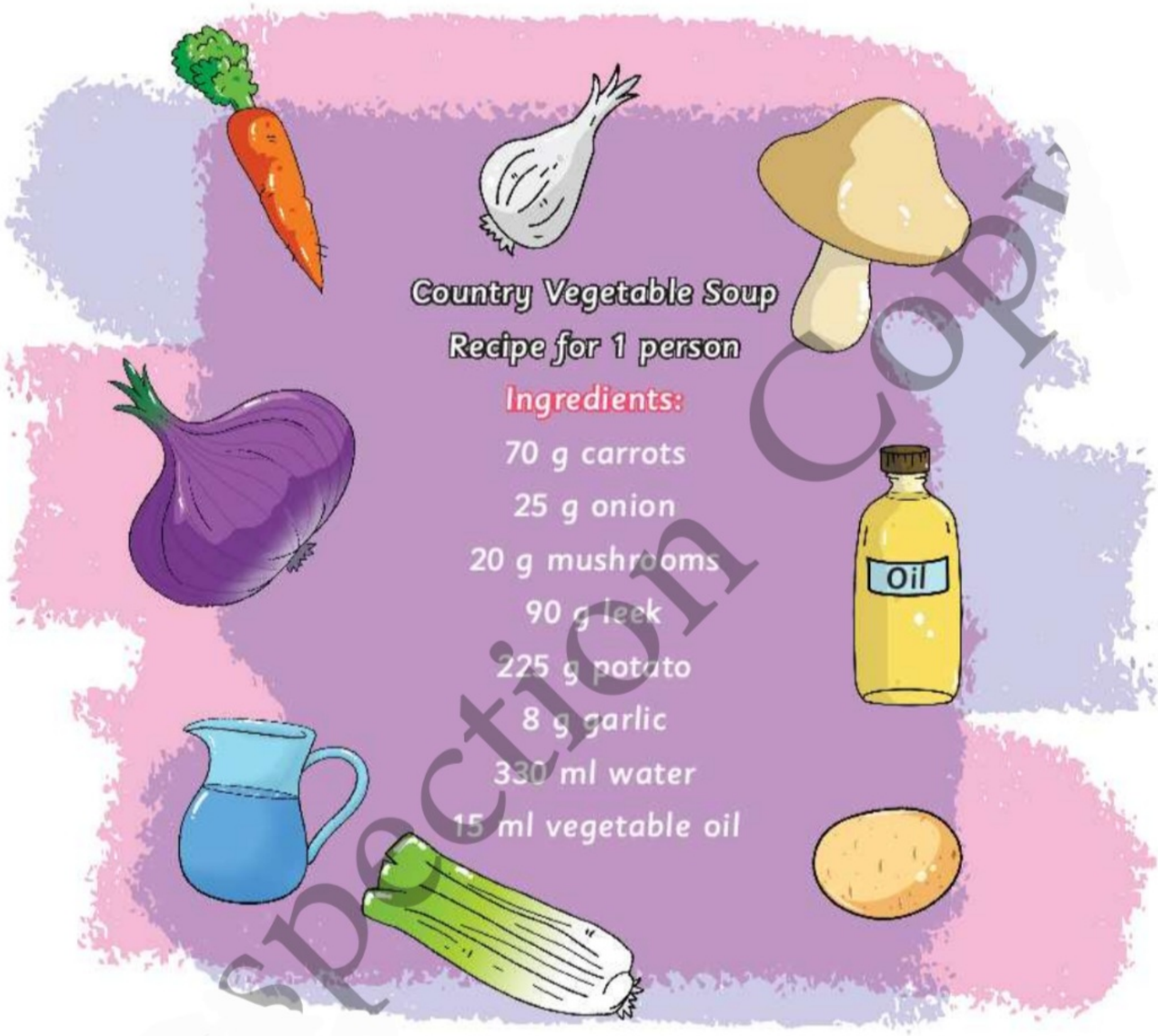

Calculate the amounts of each ingredient needed for the recipe if it was for 20 people. Convert grams to kilograms and millilitres to litres.

Spectrum Copy