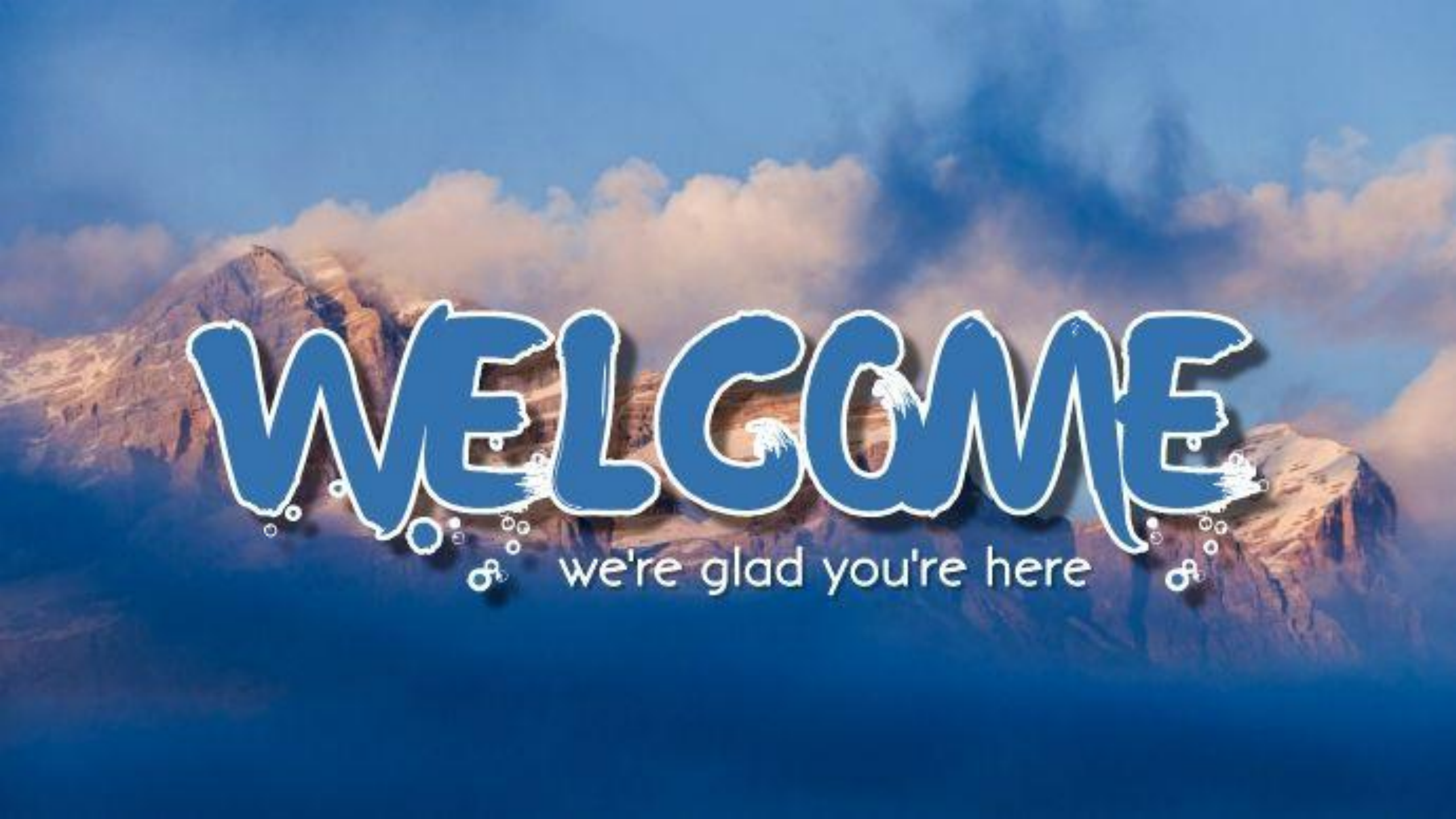
WELCOME
we're glad you're here

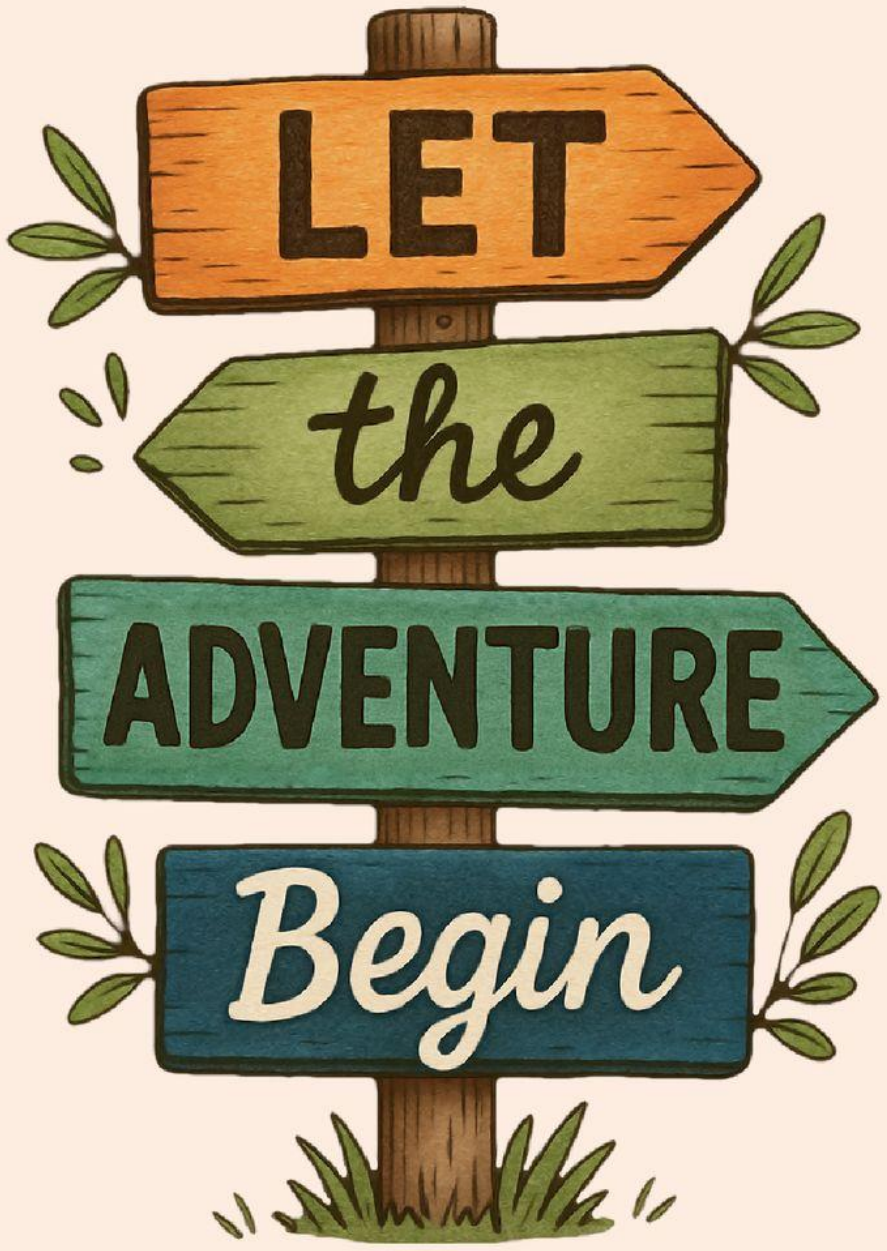
LET
the
ADVENTURE
Begin

Chapter 4

Mathematics and Geometry

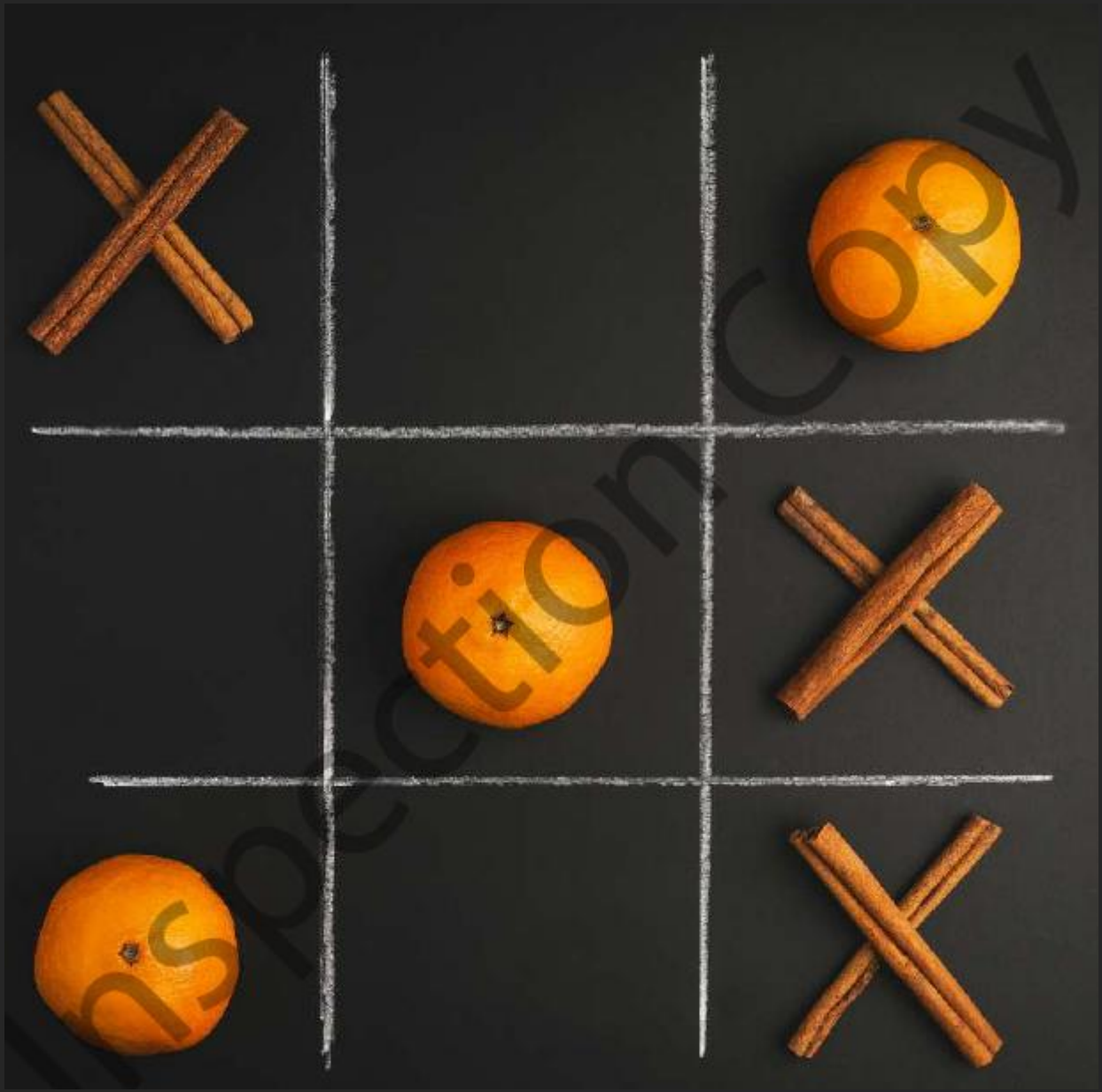

Inspection Copy

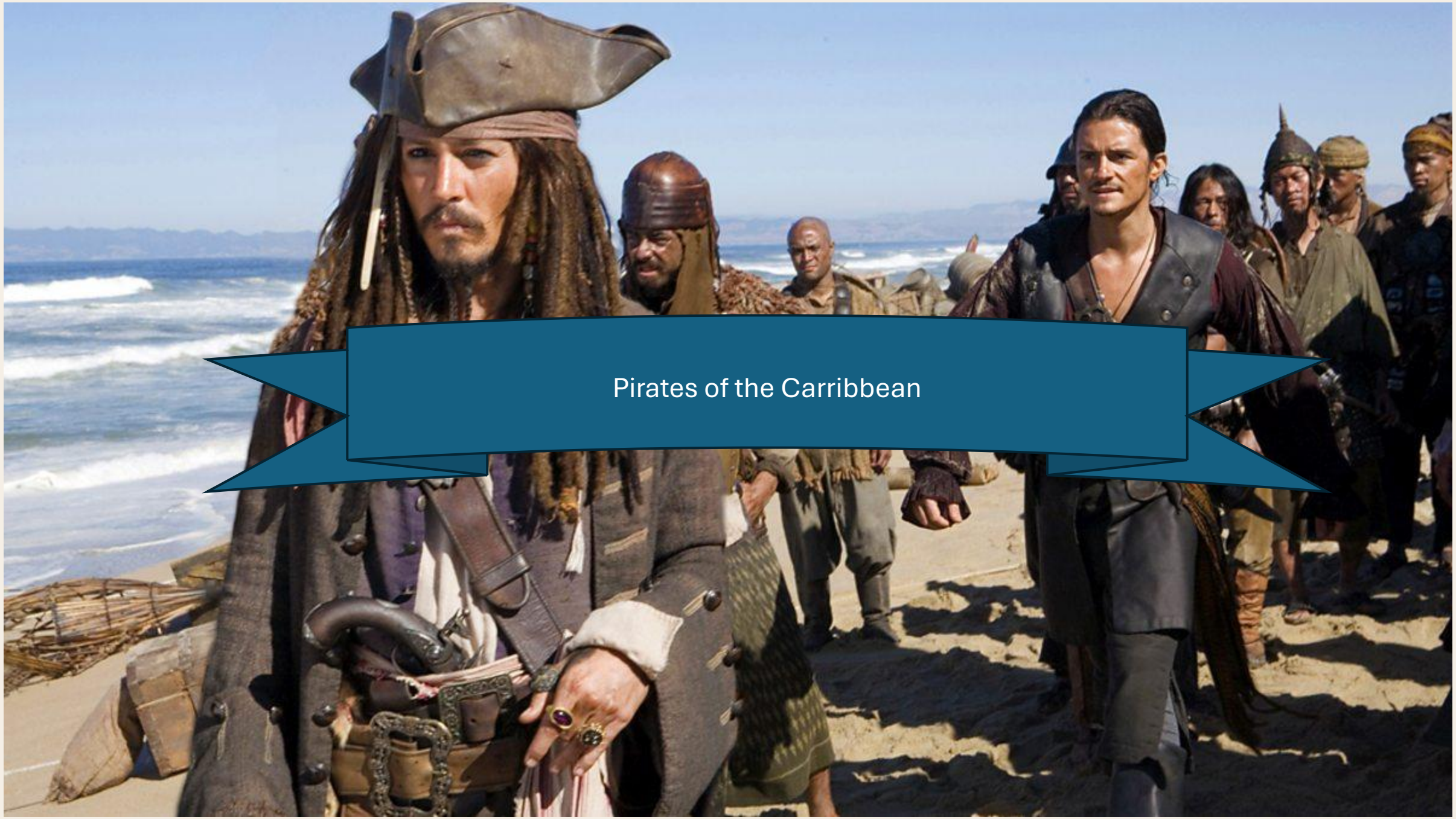
Pirates of the Carribbean

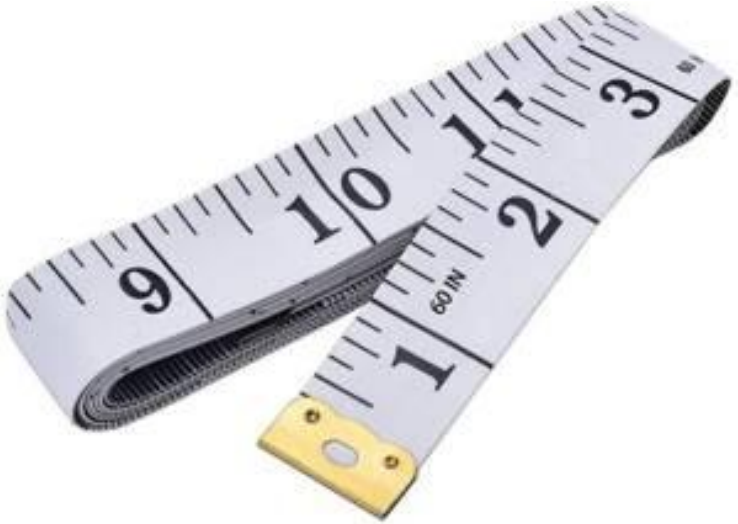

Lines are fundamental elements in geometry, characterized by their length and direction.

length

direction

Here are some common types of lines:

Straight line

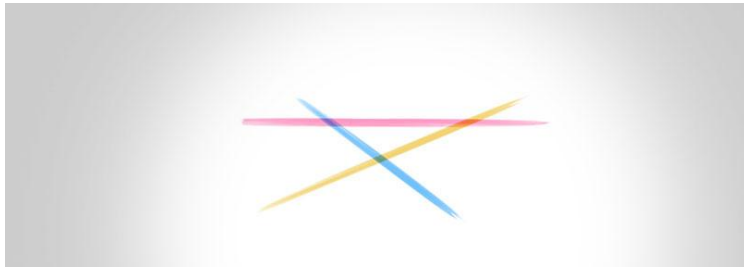

A line that extends definitely in both directions and does not curve.

Straight line

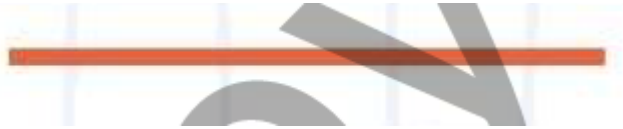

Curved line

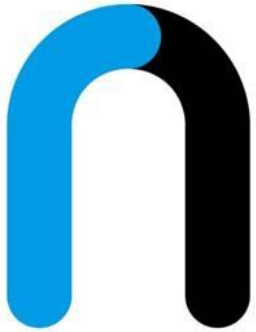

A curved line is a type of line that does not follow a straight path.

Curved line

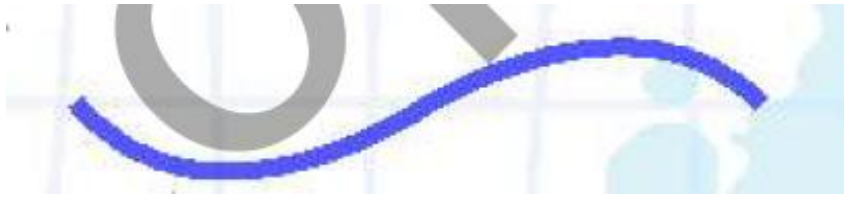

A part of a line that has one endpoint and extends infinitely in one direction.

Ray

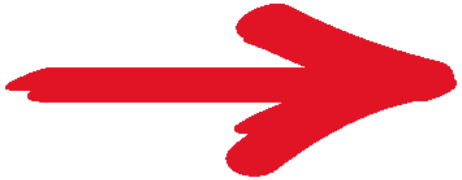

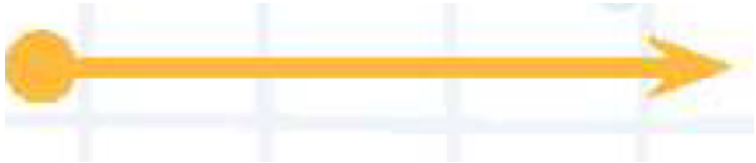

Line Segment

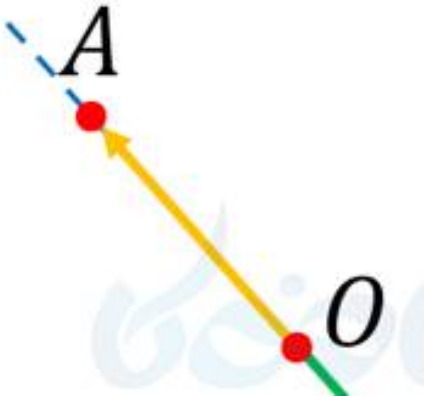

A type of line that has two endpoints.

Line Segment

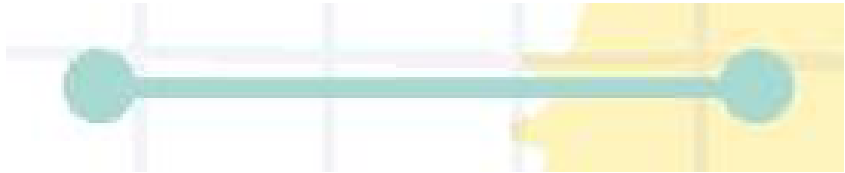

Parallel lines

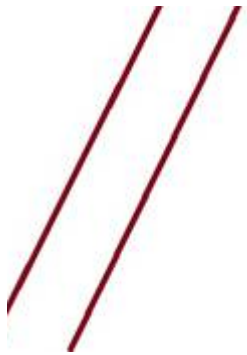

Lines in a same plane that do not intersect. They remain equidistant from each other at all points.

Parallel lines

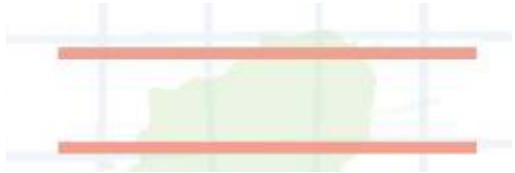

Perpendicular lines

Lines that intersect at a right angle (90 degrees).

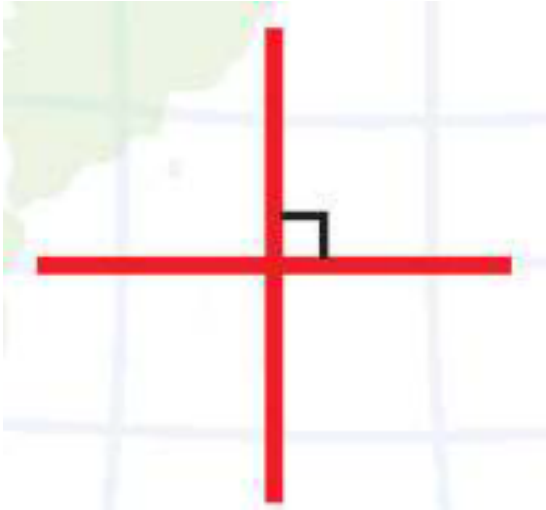

Perpendicular lines

Intersecting lines

Lines that cross or meet at a common point.

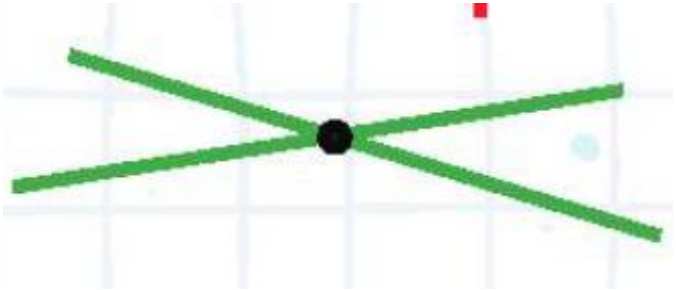

Intersecting lines

Pi_rates of the Caribbean

Lines are fundamental elements in geometry, characterized by their length and direction. Here are some common types of lines:

Straight Line:

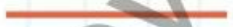

A line that extends indefinitely in both directions and does not curve.

Curved line:

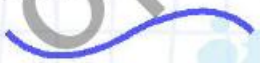

A curved line is a type of line that does not follow a straight path.

Ray:

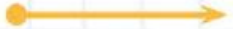

A part of a line that has one endpoint and extends infinitely in one direction.

Line Segment:

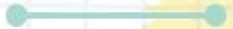

A part of a line that has two endpoints.

Parallel Lines:

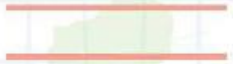

Lines in the same plane that do not intersect. They remain equidistant from each other at all points.

Perpendicular Lines:

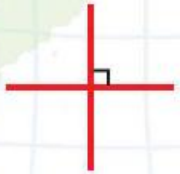

Lines that intersect at a right angle (90 degrees).

Intersecting Lines:

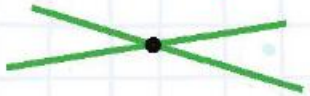

Lines that cross or meet at a common point.

Inspection Copy

Common 2D shapes

square

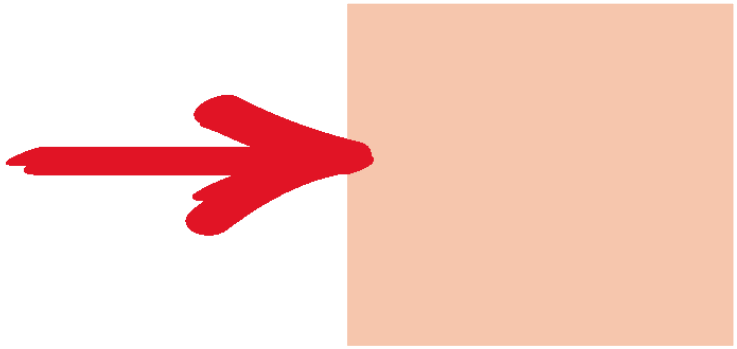

1)

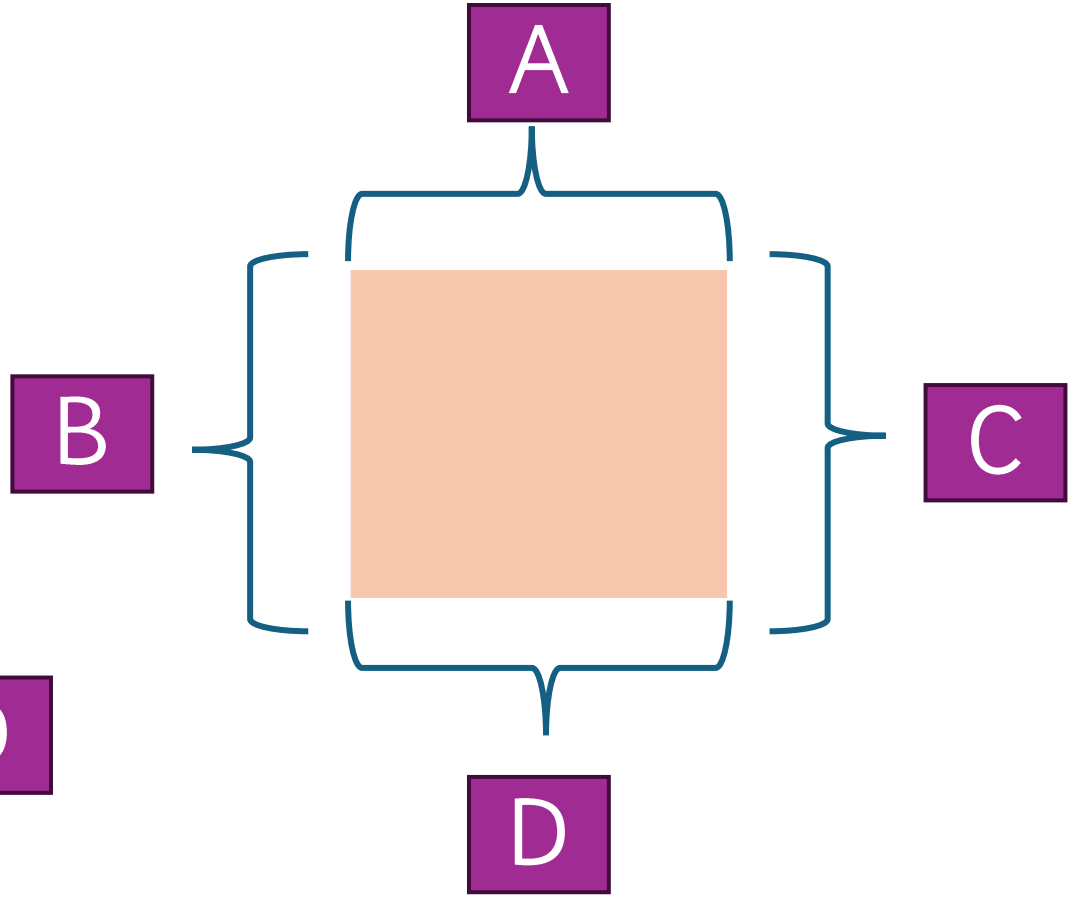

All sides are equal in length.

A = B = C = D

Common 2D shapes

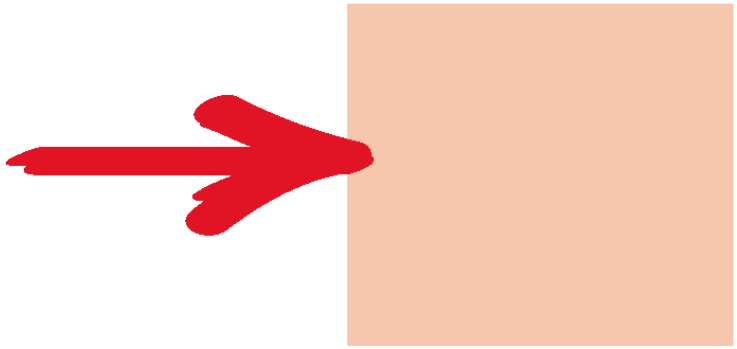

square

2)

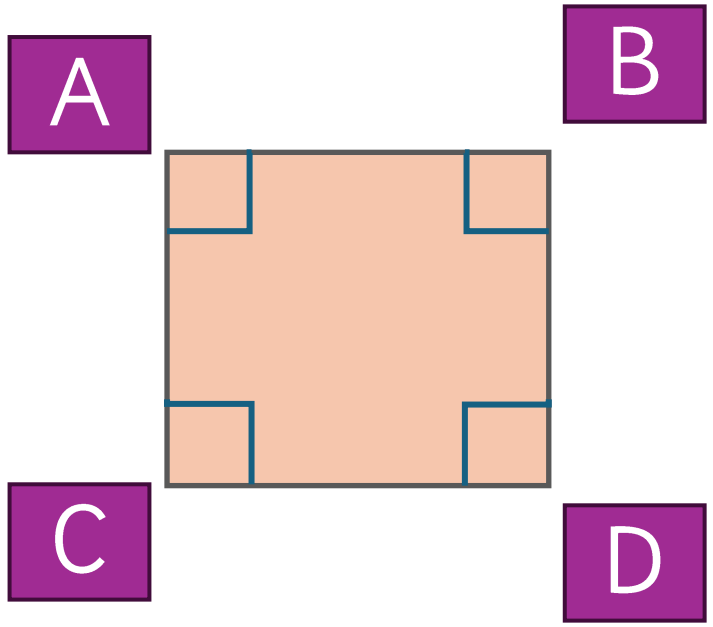

All angles are right angles. (90 degrees.)

A = B = C = D = 90 degrees

Common 2D shapes

square

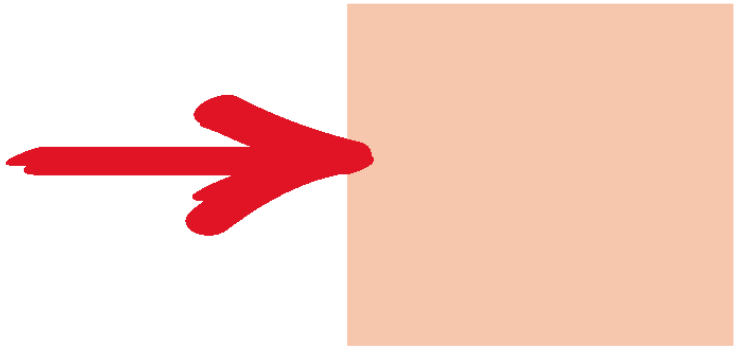

3)

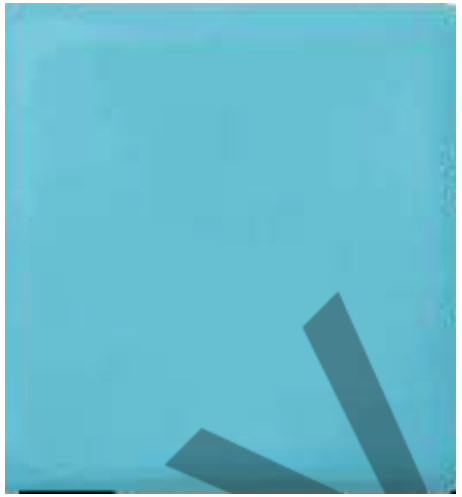

Opposite sides are parallel and equal in length.

Common 2D shapes

Rectangle

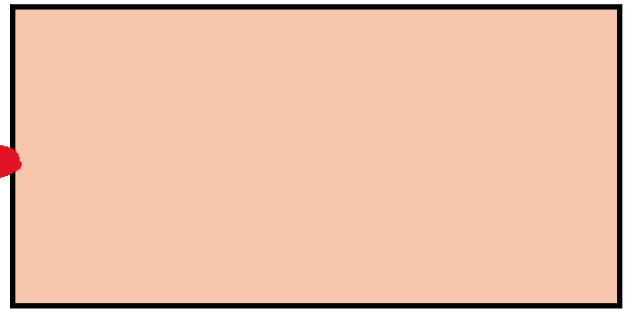

1)

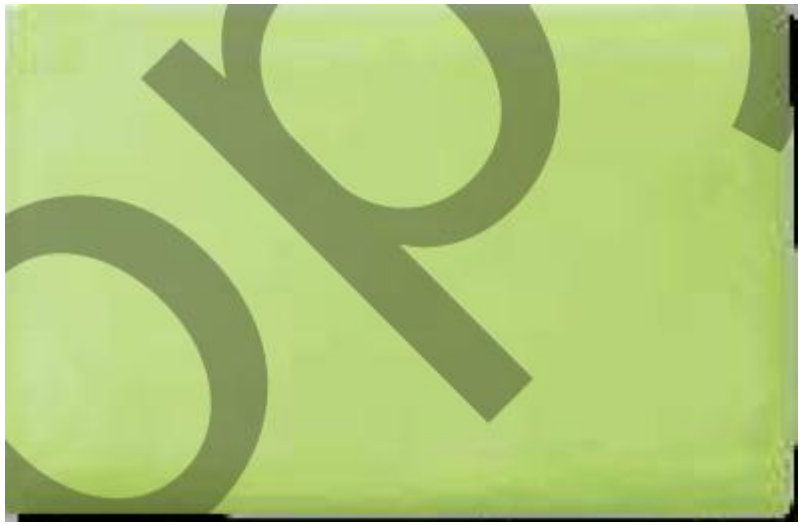

Opposite sides are equal in length.

2) All angles are right angles. (90 degrees.)

3) Opposite sides are parallel.

Common 2D shapes

Circle

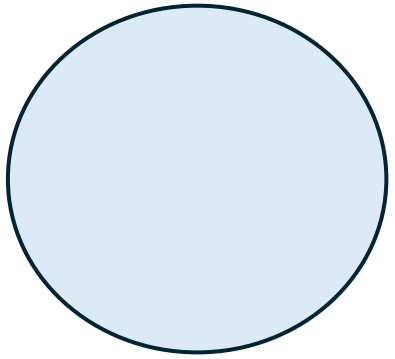

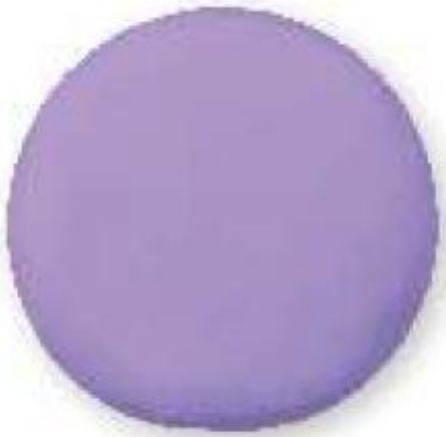

1) No straight sides; consists of curved boundary.

2) No angles.

3) All points on the boundary are equidistant from the centre.

Common 2D shapes

Circle

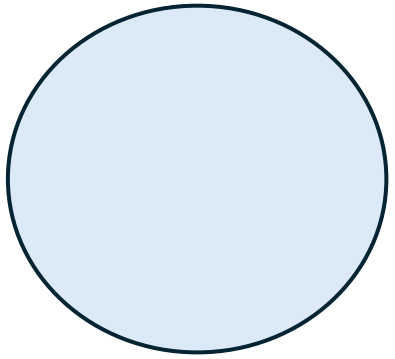

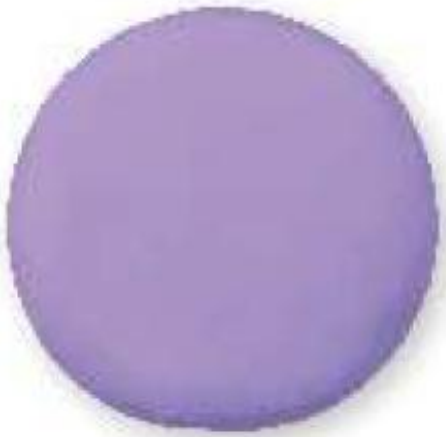

1) No straight sides; consists of curved boundary.

2) No angles.

3) All points on the boundary are equidistant from the centre.

Common 2D shapes

Parallelogram

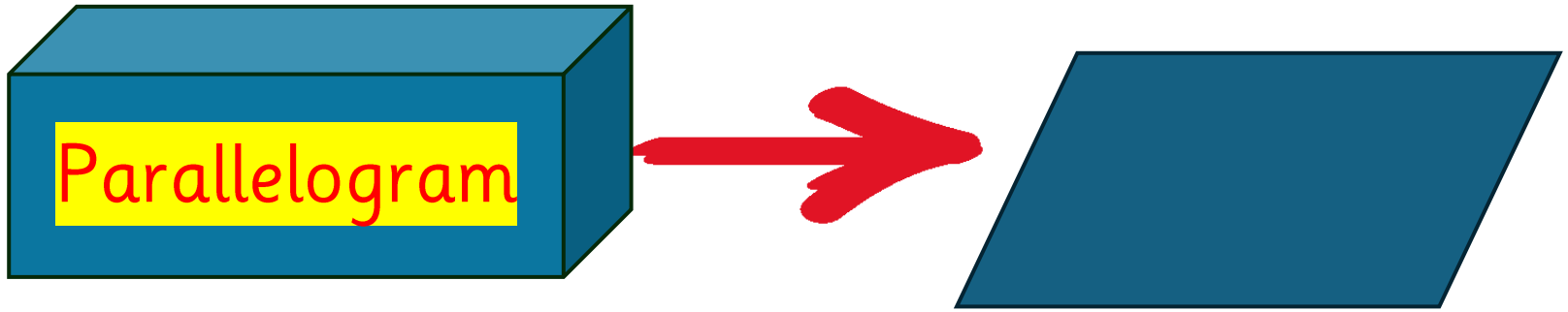

1)

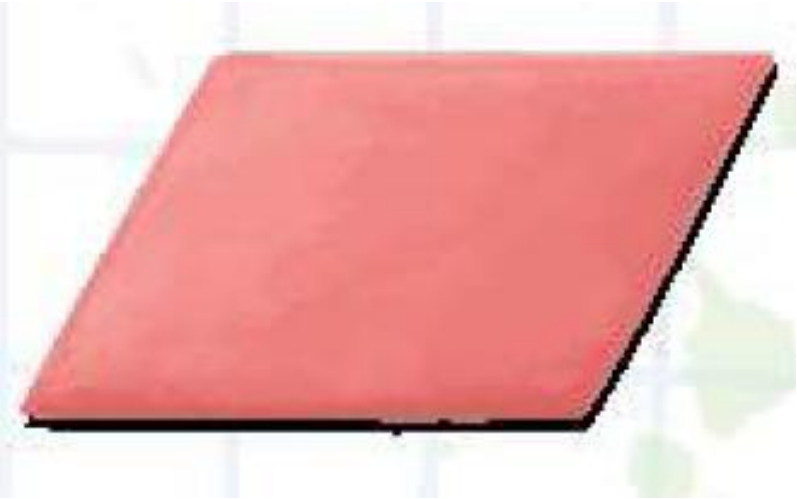

Opposite sides are equal in length.

2) Opposite angles are equal.

3) Opposite sides are parallel.

Common 2D shapes

Triangle

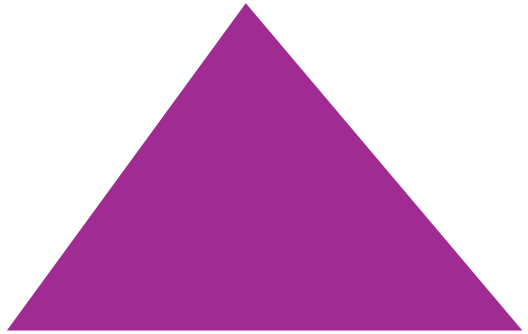

1)

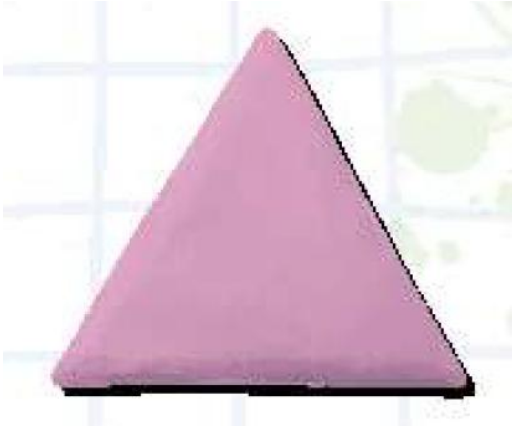

Three sides.

2) Three angles.

3) The sum of interior angles is always 180.

Common 2D shapes

Trapezoid

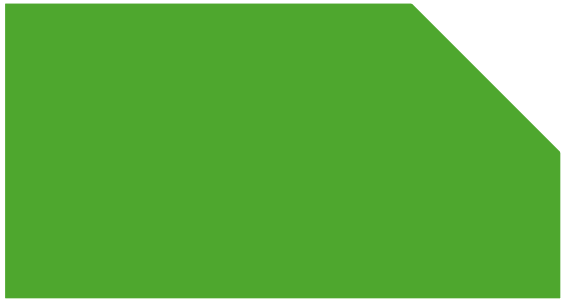

1)

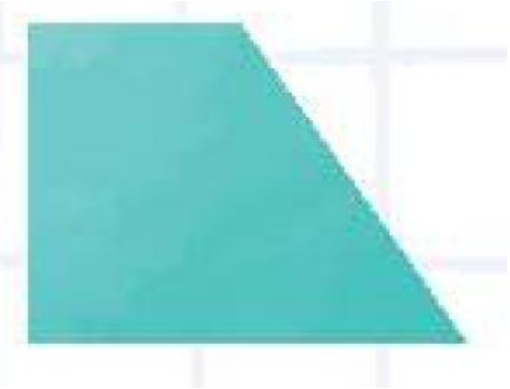

At least one pair of parallel sides.

2) All sides are not equal in length. (Unless it's isosceles trapezoid.)

Common 2D Shapes

Square

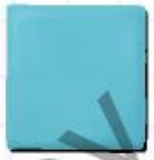

- All sides are equal in length.
- All angles are right angles (90 degrees).
- Opposite sides are parallel and equal in length.

Rectangle:

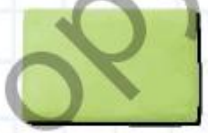

- Opposite sides are equal in length.
- All angles are right angles (90 degrees).
- Opposite sides are parallel.

Circle:

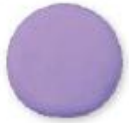

- No straight sides; consists of a curved boundary.
- No angles.
- All points on the boundary are equidistant from the center.

Parallelogram:

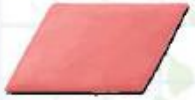

- Opposite sides are equal in length.
- Opposite angles are equal.
- Opposite sides are parallel.

Triangle:

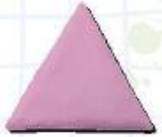

- Three sides.
- Three angles.
- The sum of interior angles is always 180 degrees.

Trapezoid

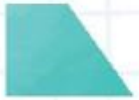

- At least one pair of parallel sides.
- No sides are equal in length (unless it's an isosceles trapezoid).

Inspection Copy

Common 3D shapes

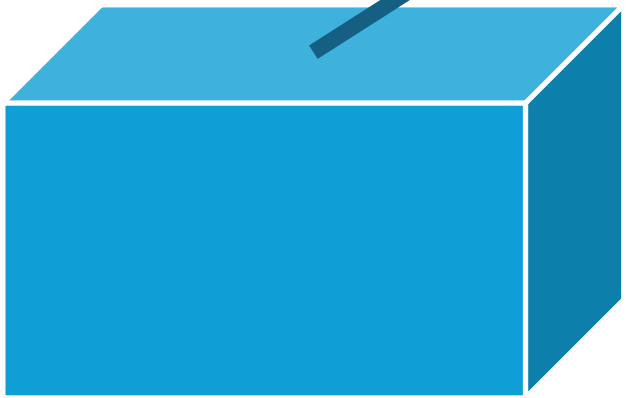

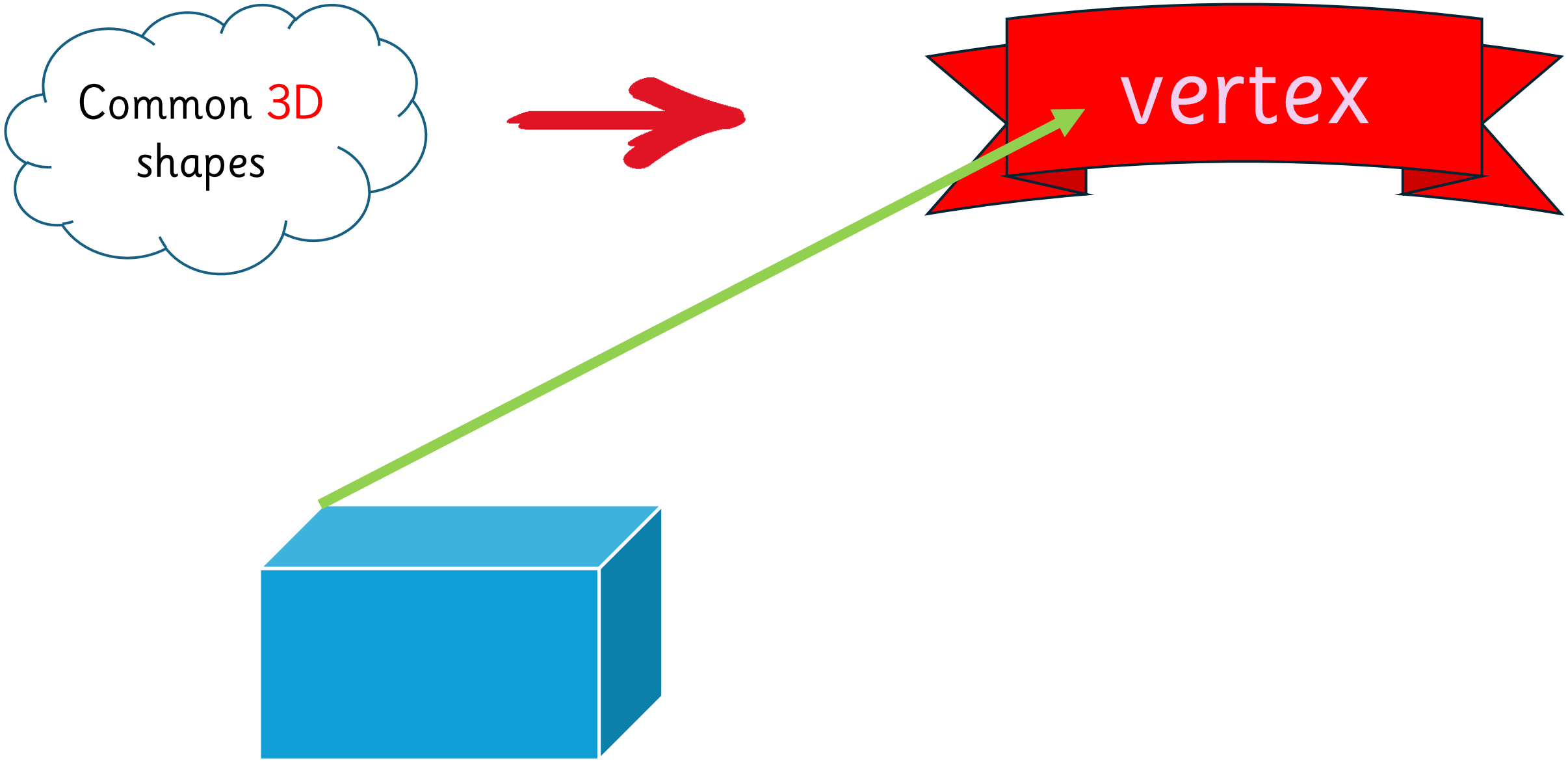

face

Common 3D shapes
vertex

Common 3D shapes

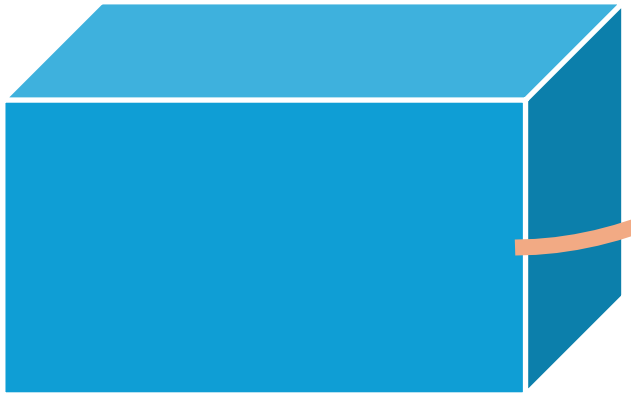

edge

What is this shape?

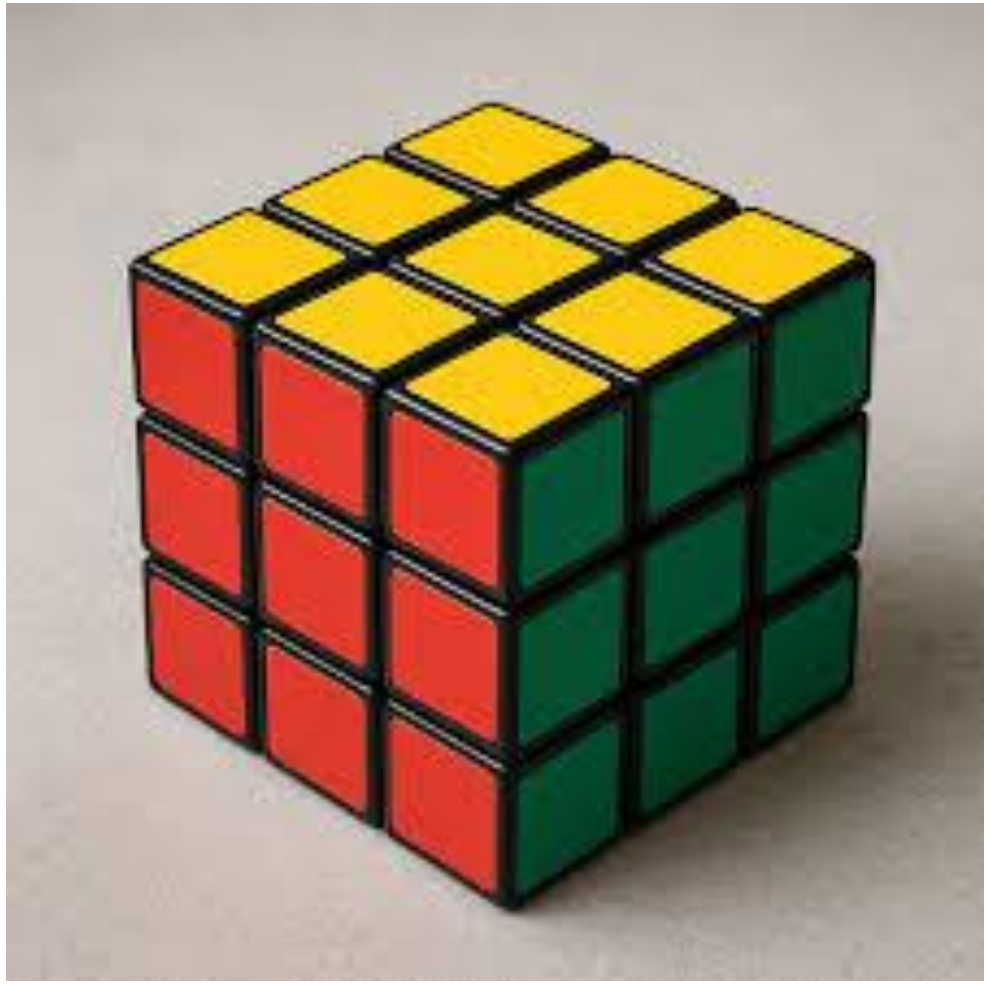

Common 3D shapes

Cube

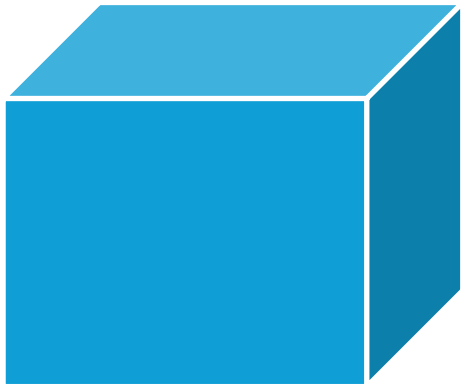

All faces are squares.

All edges are equal in length.

All angles are right angles.

What is this shape?

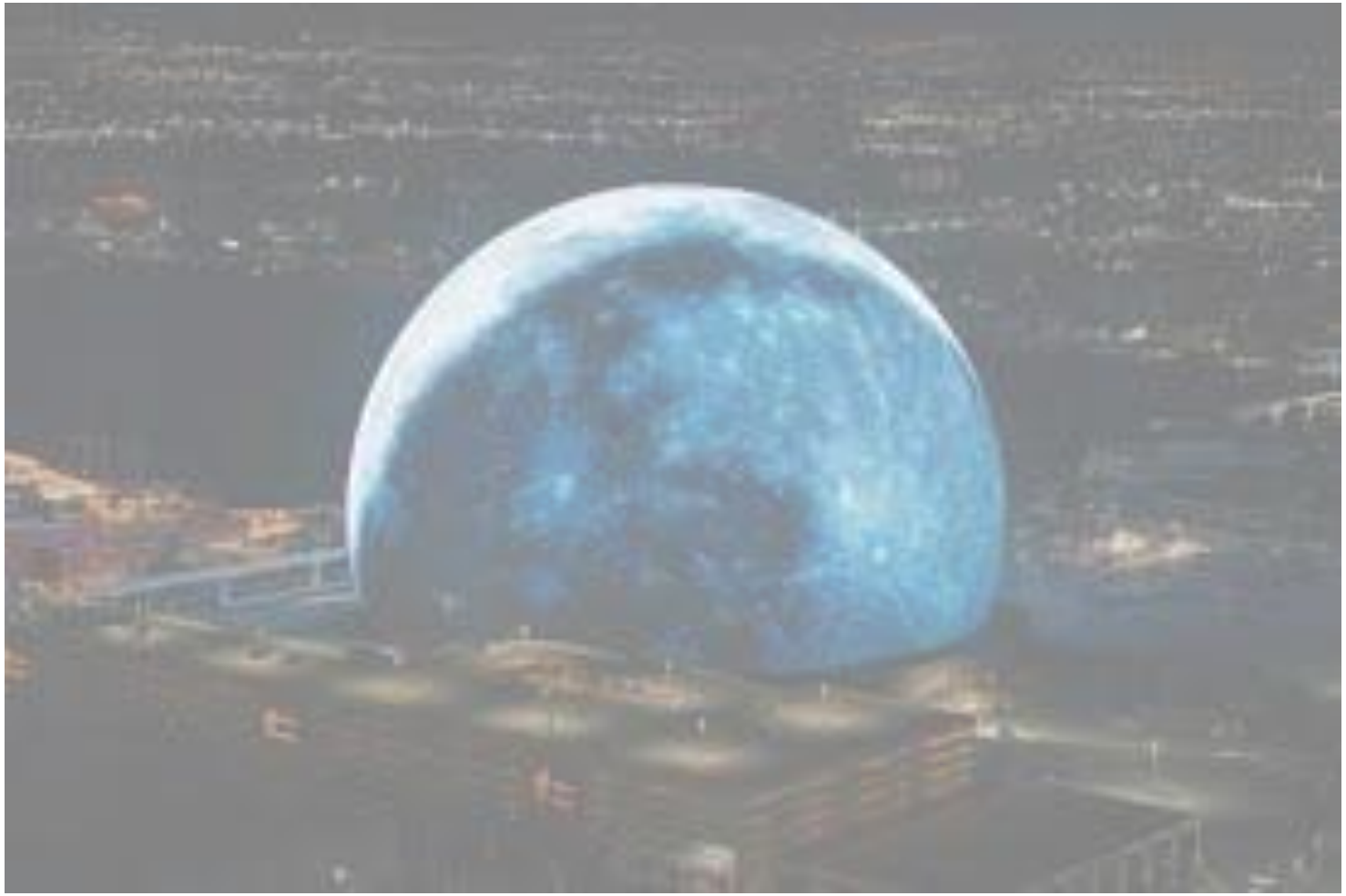

Common 3D shapes

Sphere

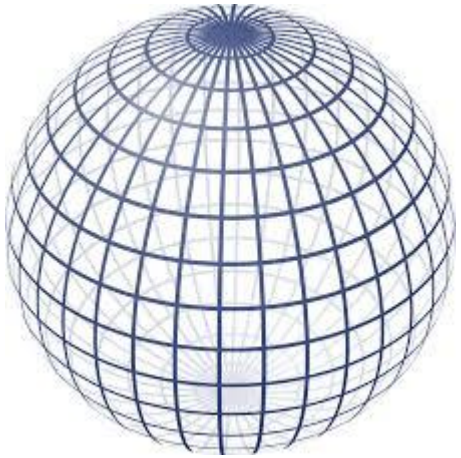

A perfectly round shape.

No edges or vertices.

All points on the surface are equidistant from the center.

Common 3D shapes

Sphere

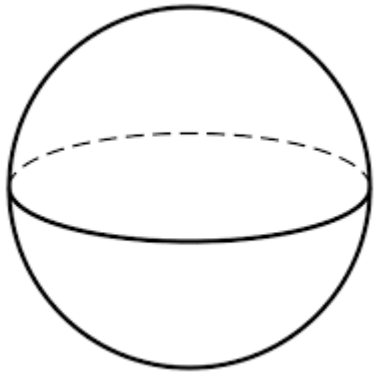

All points on the surface are equidistant from the center.

What are these shapes?

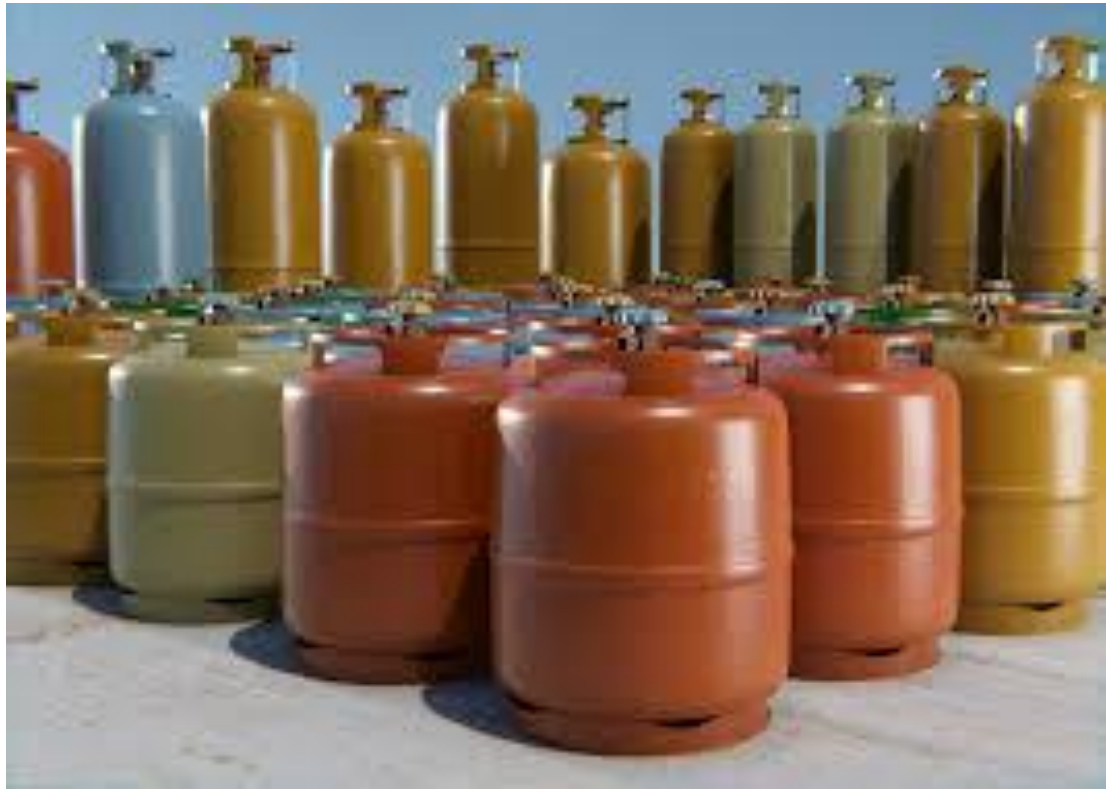

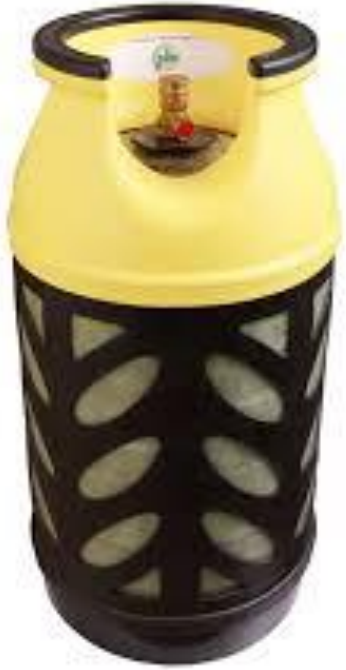

What are these shapes?

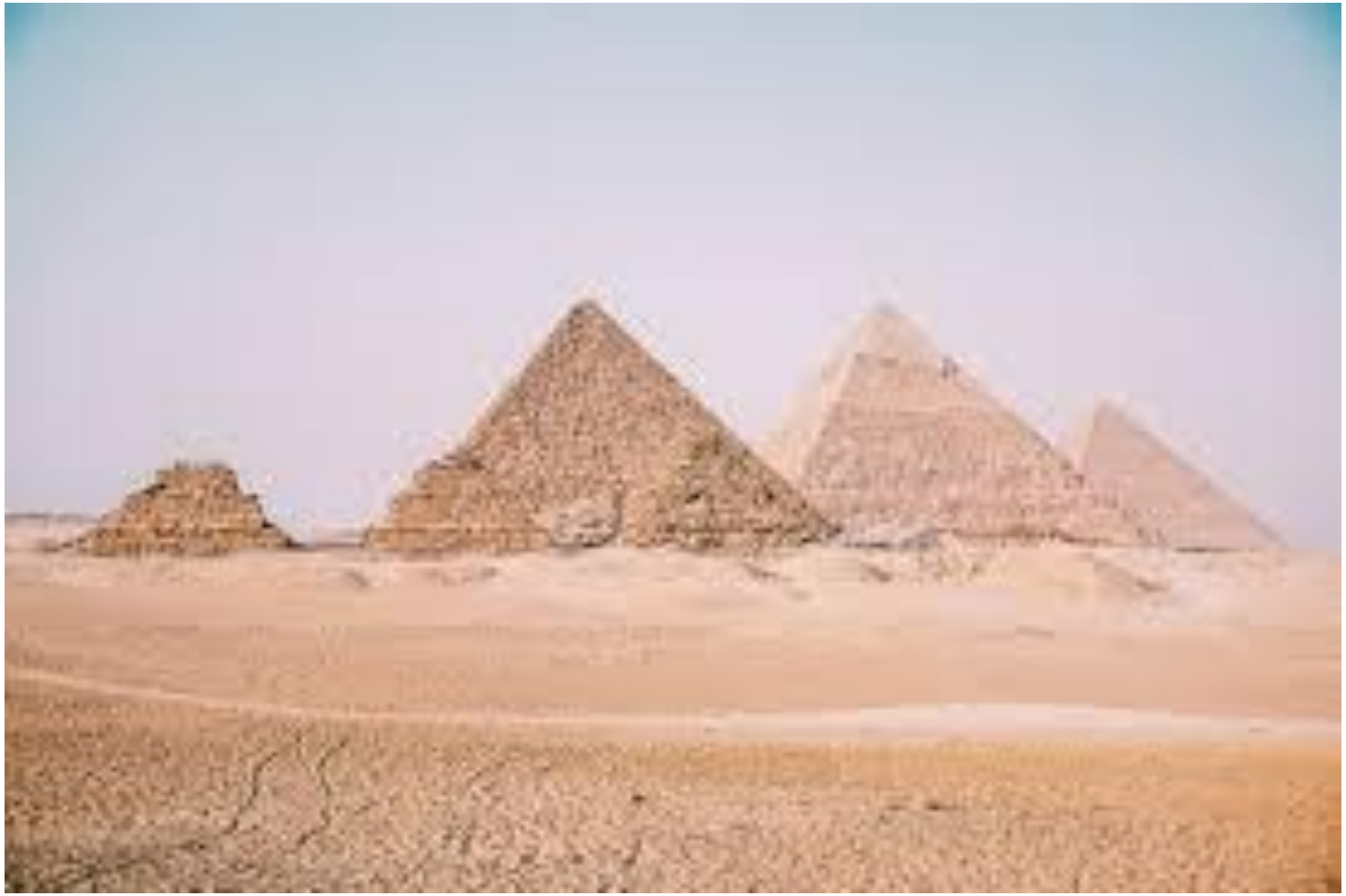

Common 3D shapes

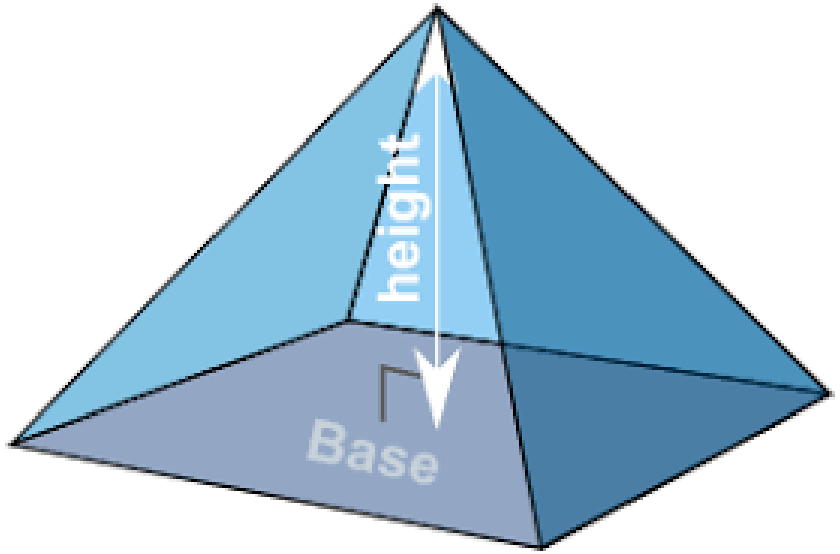

Pyramid (with a square base)

Five faces.

Five vertices.

Common 3D Shapes

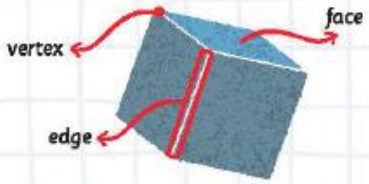

Cube:

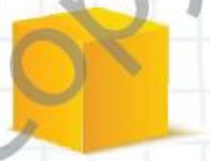

- All faces are squares.
- All edges are equal in length.
- All angles are right angles.

Sphere:

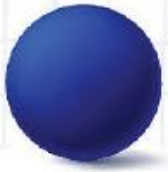

- A perfectly round shape.
- No edges or vertices.
- All points on the surface are equidistant from the center.

Cylinder:

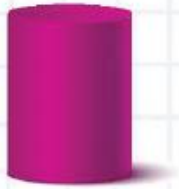

- No vertices.
- Two circular faces.

Pyramid (with a square base):

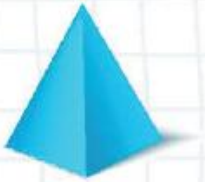

- Five faces.
- Five vertices.

Inspection Copy

How to Read Fractions in English

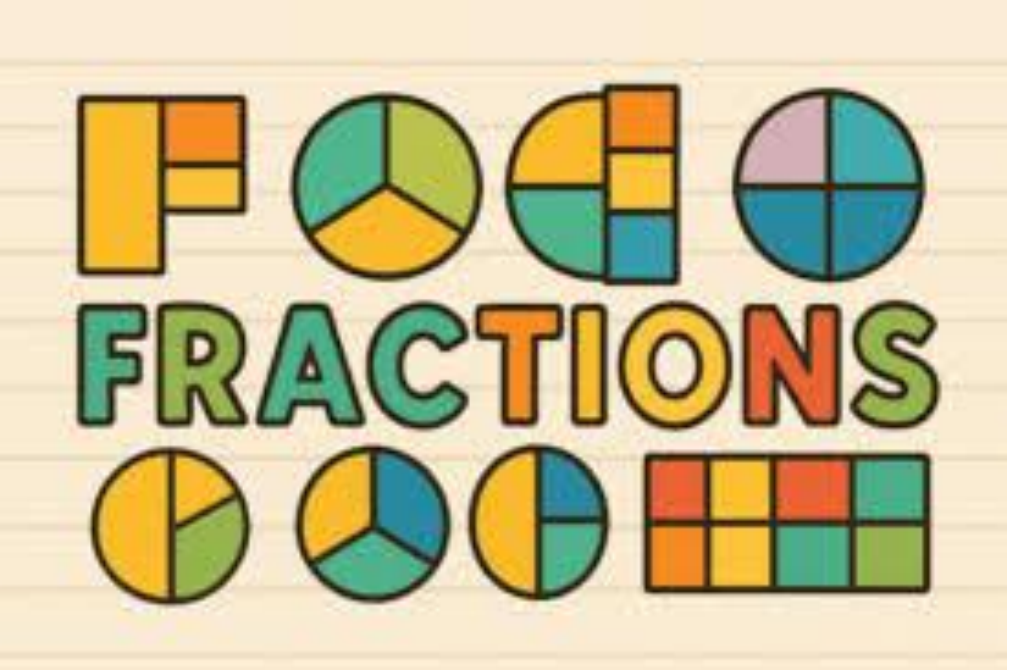

Fraction	How to read it
$\frac{1}{2}$	half / one half
$\frac{1}{3}$	a third / one third
$\frac{1}{4}$	a quarter / one quarter
$\frac{1}{5}$	one fifth
$\frac{2}{3}$	two thirds
$\frac{3}{7}$	three sevenths

Numerator

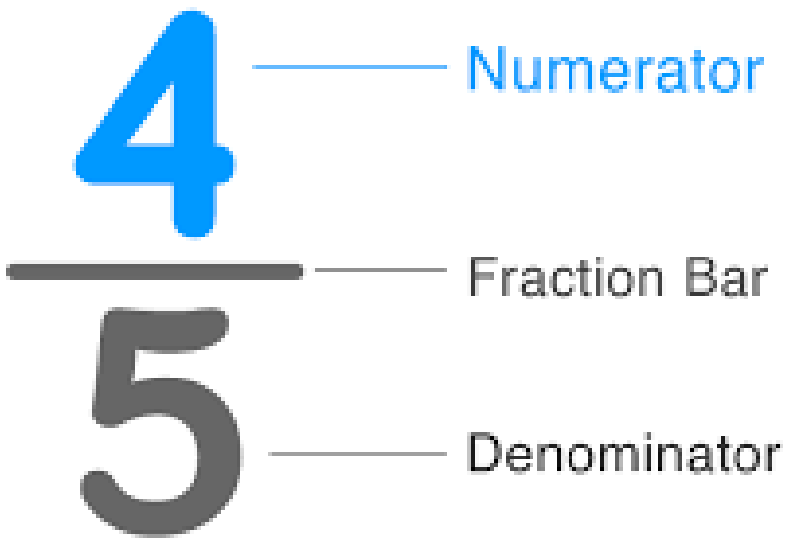

cardinal number (one, two, three...)

Numerator (top number)

Common Denominator

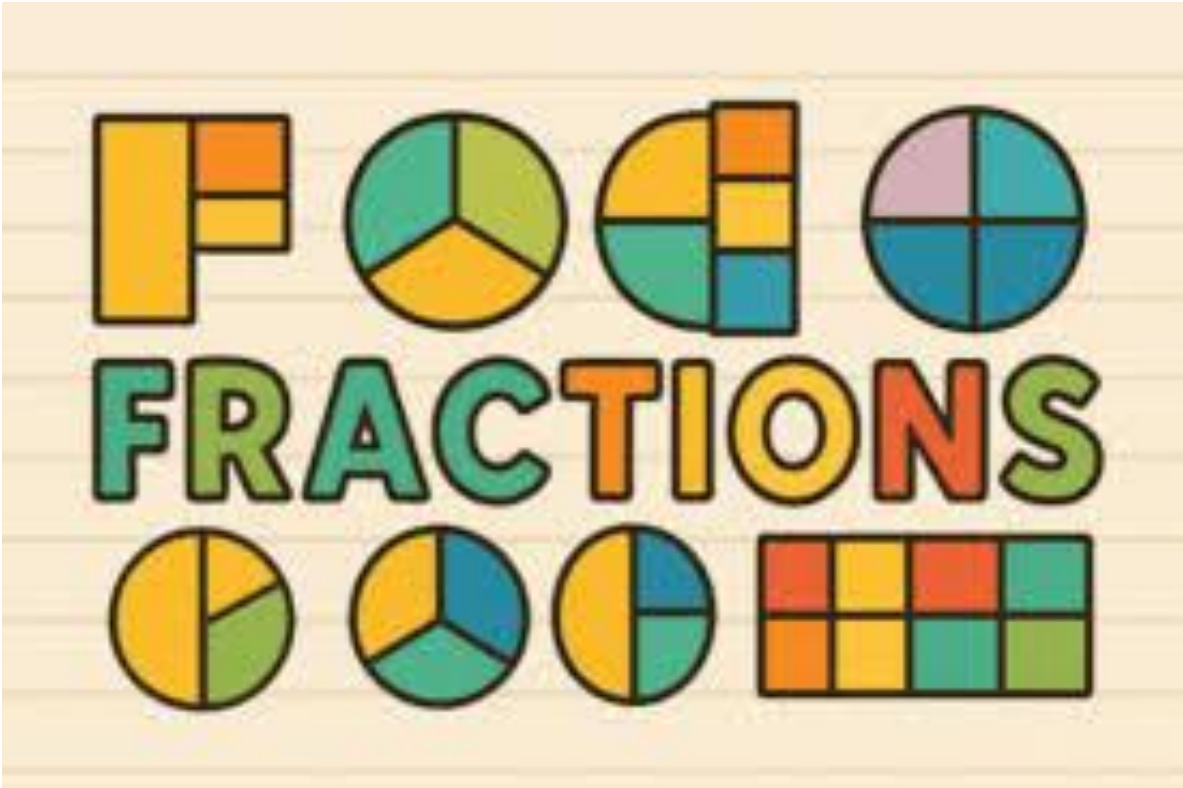

$$\frac{2}{9} \quad \frac{5}{9} \quad \frac{8}{9}$$

ordinal number (third, fourth, fifth...)

Denominator (bottom number)

This is how we read the fractions:

1/2

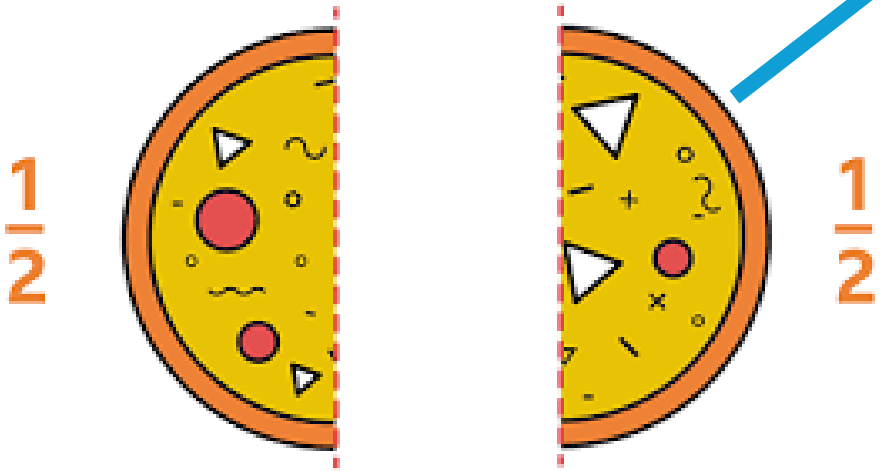

half / one half

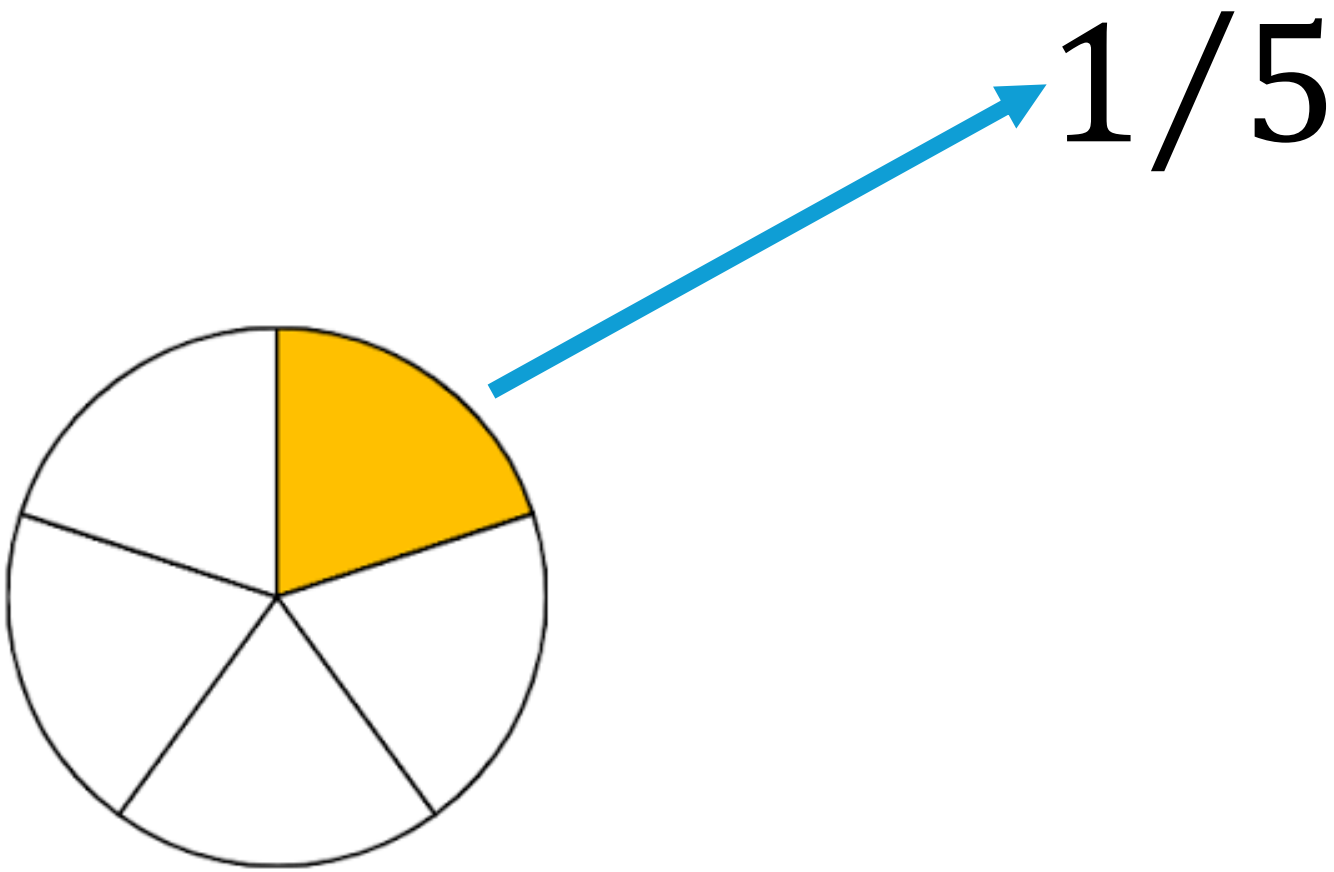

one fifth

1/3

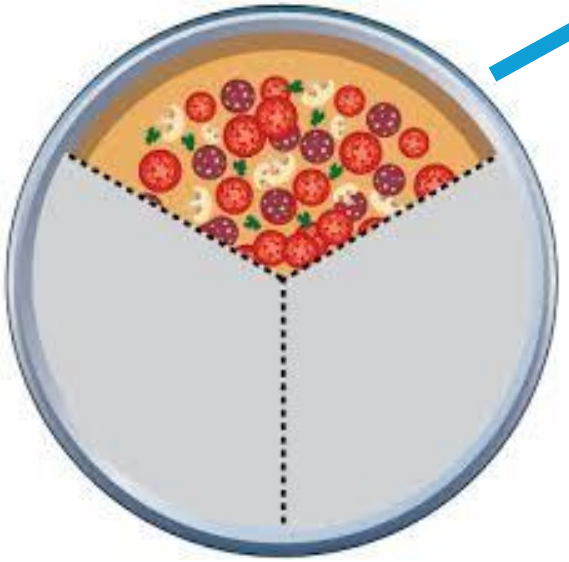

one third or a third

2/3

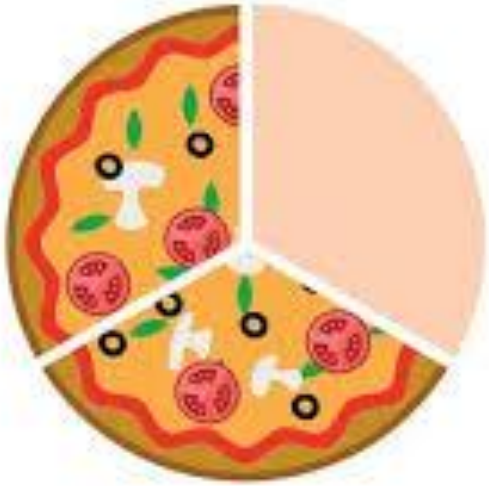

$$\frac{2}{3}$$

shutterstock.com · 2227510737

two thirds

1/4

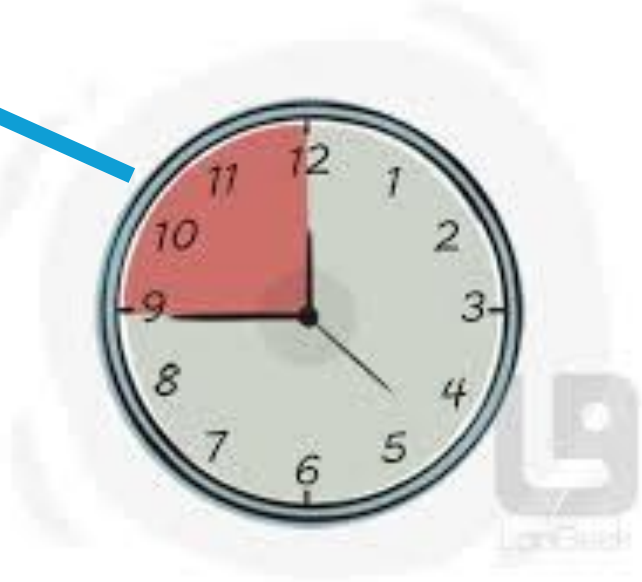

a quarter or one quarter

3/7

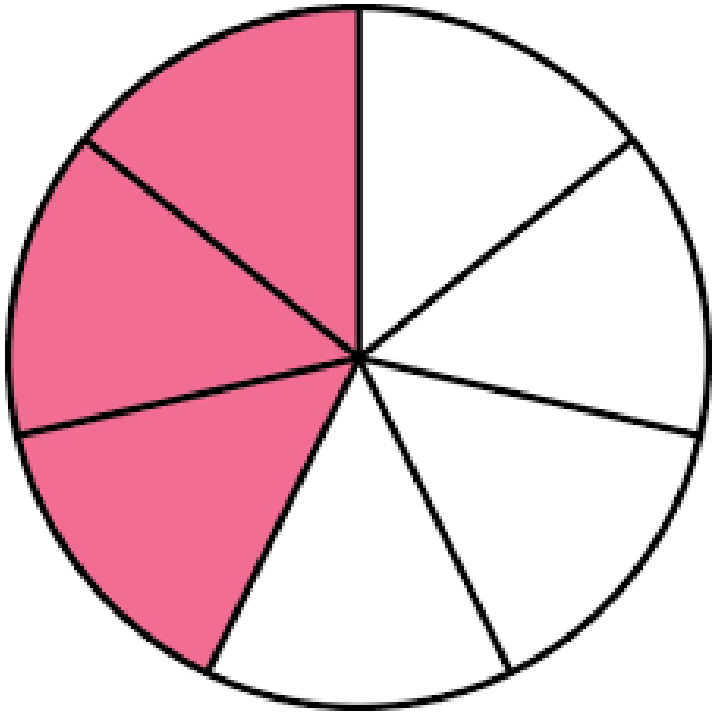

three sevenths

Fractions

This is how we read fractions

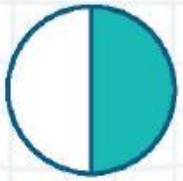

$\frac{1}{2}$: half / one half

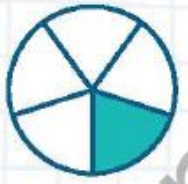

$\frac{1}{5}$: one fifth

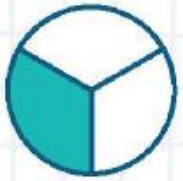

$\frac{1}{3}$: a third/ one third

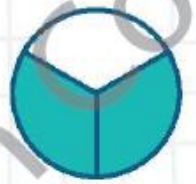

$\frac{2}{3}$: two thirds

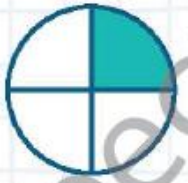

$\frac{1}{4}$: a quarter/ one quarter

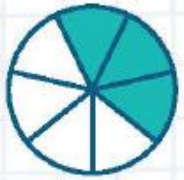

$\frac{3}{7}$: three sevenths

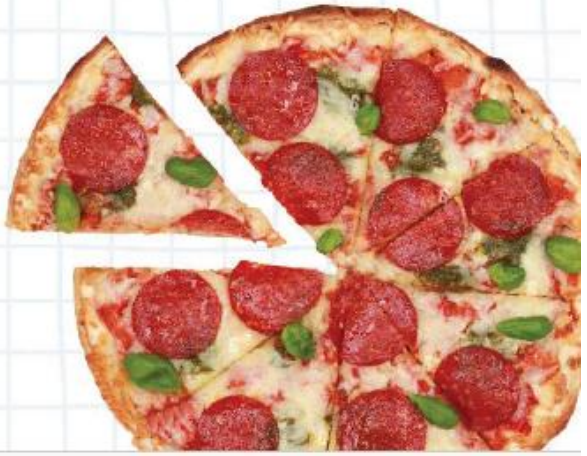

Inspection Copy

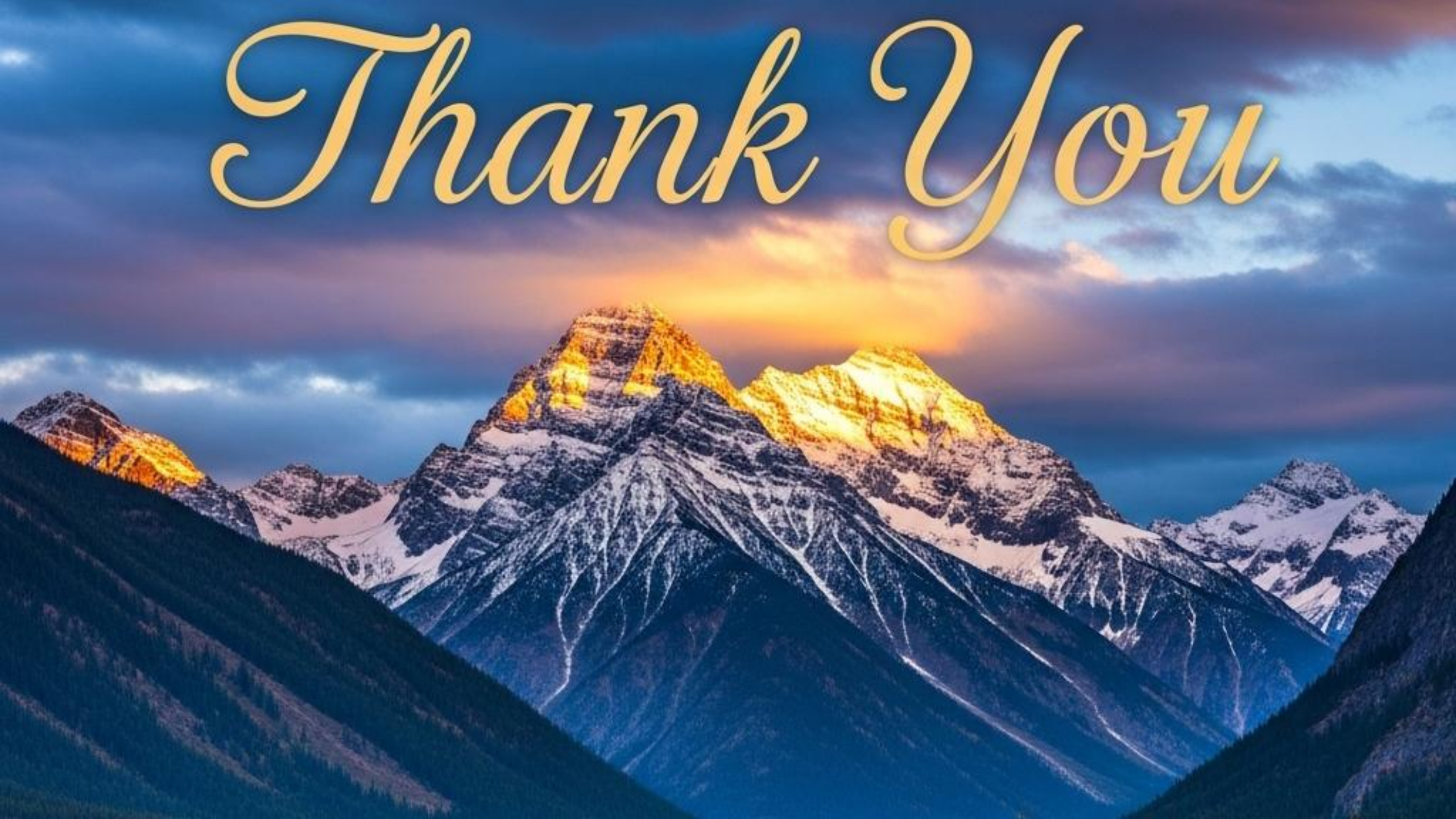
Thank You