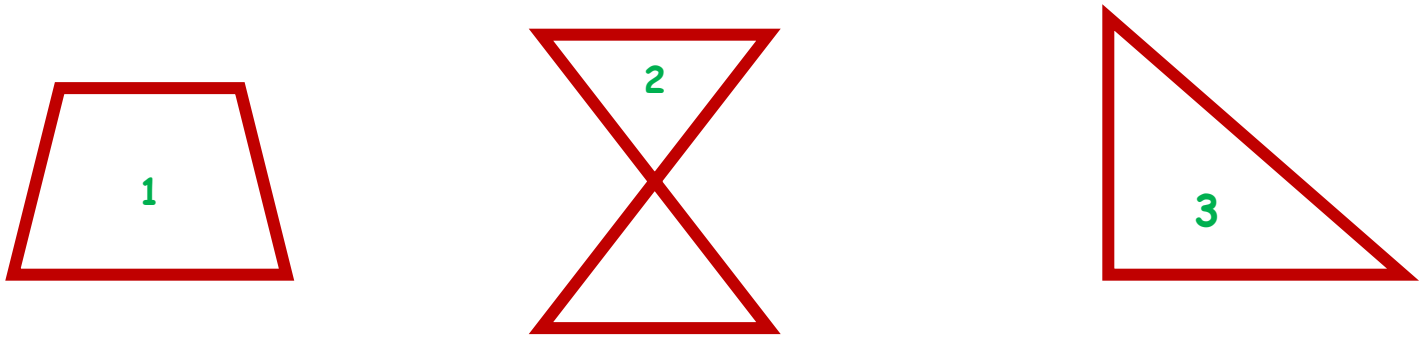

A. Which shapes have got parallel sides?

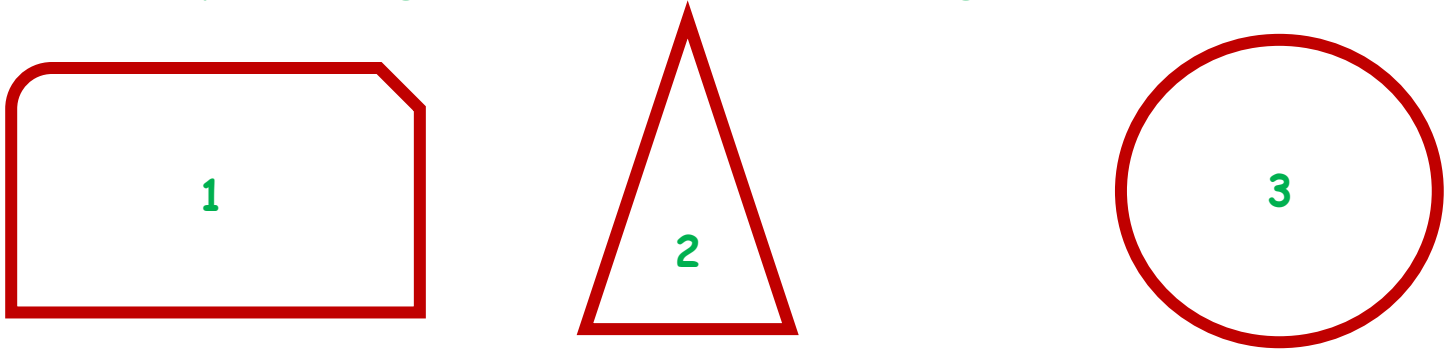

B. Which shapes have got two sides the same length?

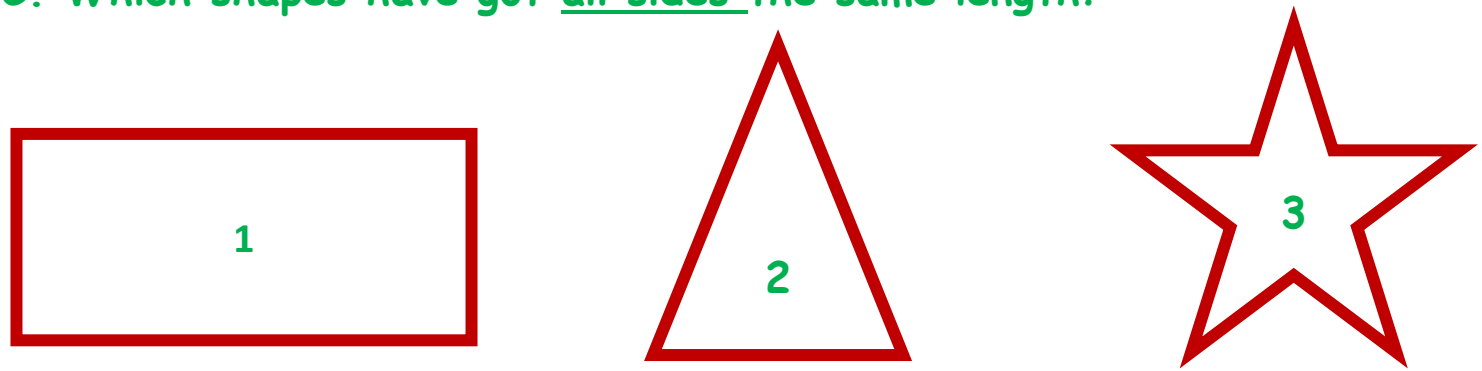

C. Which shapes have got all sides the same length?