

Alavi

Math1 Exam

Name:

A. Fill in the gaps with the correct numbers.

1 - 2 - 3 - 4 - 5 - 6 - 7 - 8 - 9 - 10

B. Match the numbers with the correct numbers.

9

7

1






Diagram showing matching lines: 9 points to the 3x3 grid of stars, 7 points to the heart, and 1 points to the group of trees.

c. Circle the heavier one.

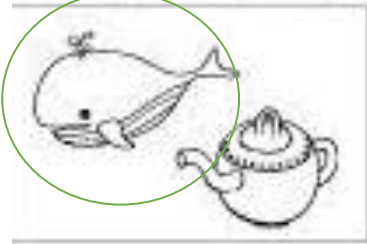




	
	

Diagram showing four pairs of objects in boxes. In each pair, the heavier object is circled in green: a whale, a swan, an owl, and a cow.

D. Which one is tall? Tick. ✓



E. Color the big pictures.

