Rounding to the nearest 10and 100

-the number,you are rounding is followed by 5/6/7/8/9 round the number up

_the number you are rounding is followed by 0/1/2/3/4 round the numbr down

_what is 776 to the nearest 10?

776 rounded to the nearest is 780

Equal and equal part

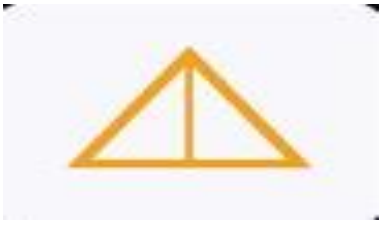

How many equal parts in each shape?

Does it have unequal parts? 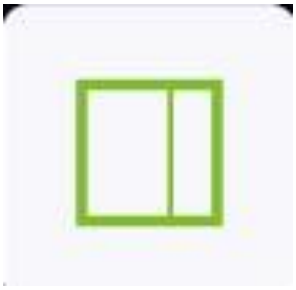

Fraction :the top number of a fraction it tell us how many parts we have or coloured

_denominator the bottom number of fraction all we have

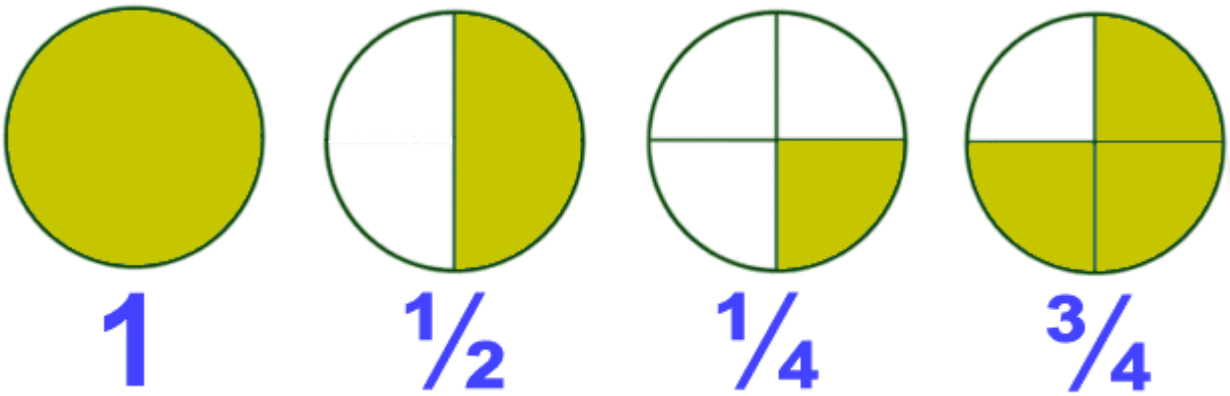

_Multiplication : addition of groups of equal sizes.

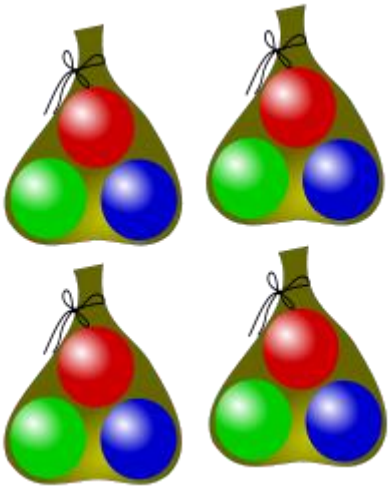

$(4 \times 3 = 12$

how many balls ?

4 groups of 3.

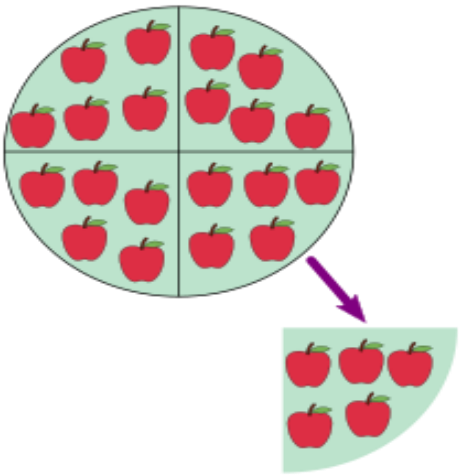

Division : is splitting into equal parts of groups 20 ÷4=5

Double:similar parts

What is double 10? 10 ×2=20

It is 20.

What is double 8?8 ×2=16

It is 16.

Half: divide two parts

What is half of 16? 16 ÷2=8