Level: .....

Alavi

Full Name: ..... Date: ..... Topic: .....

GASES, LIQUID, AND SOLIDS

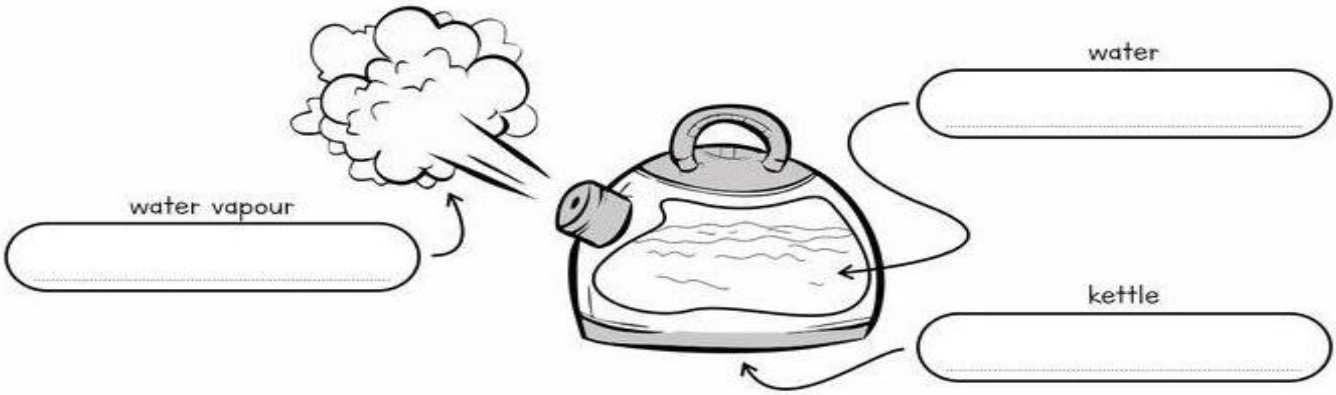

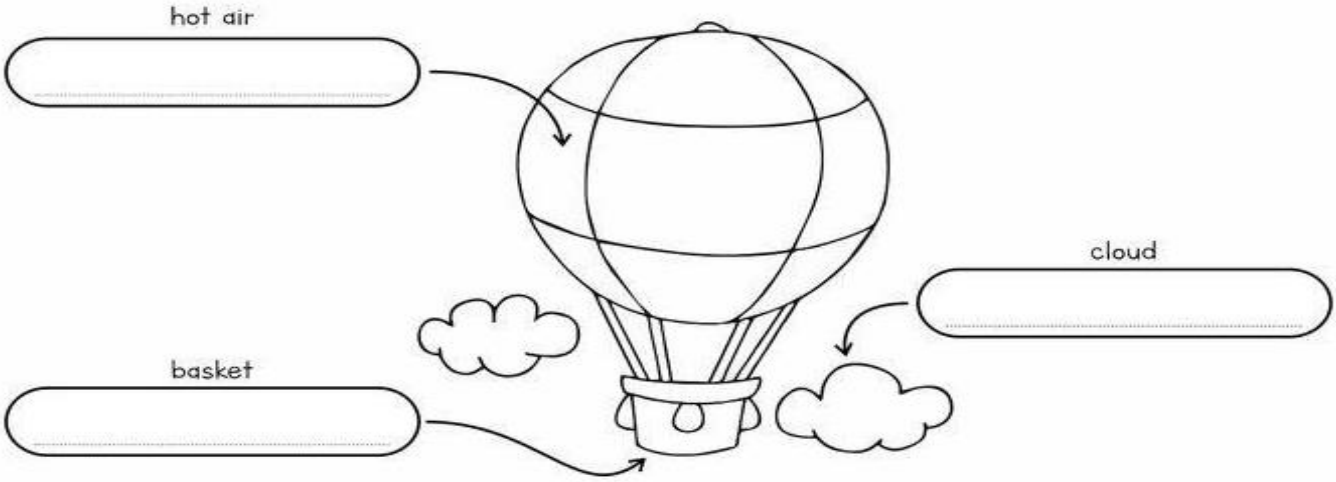

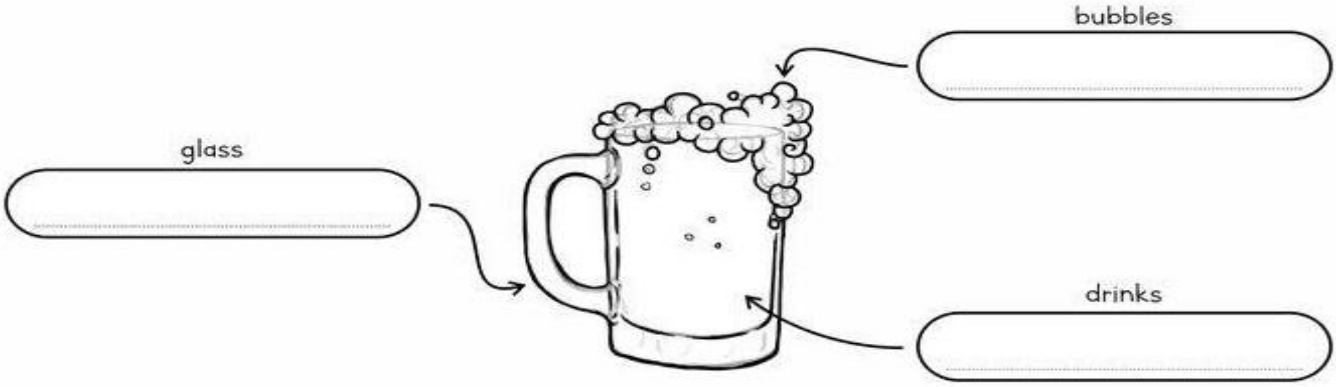

Look at the diagram below. Write in each box whether the labelled part is a gas, liquid, or a solid.

Comment:

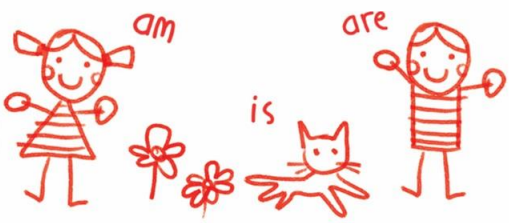