A. Place the items in a correct order to form food chains.

1)

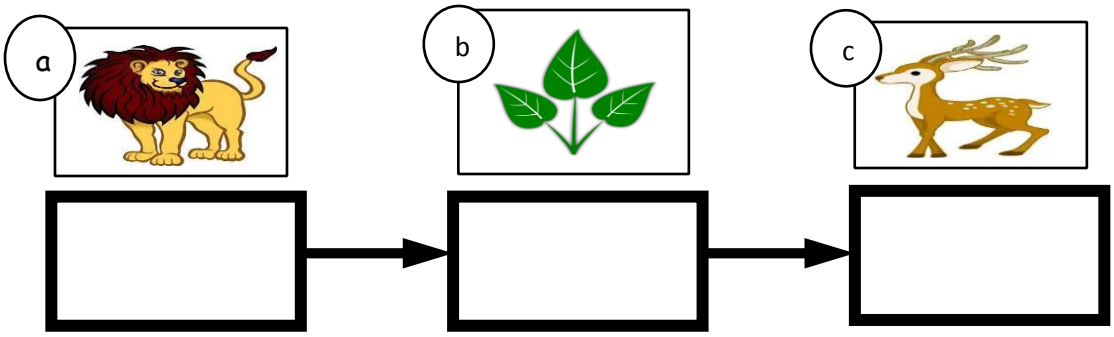

2)

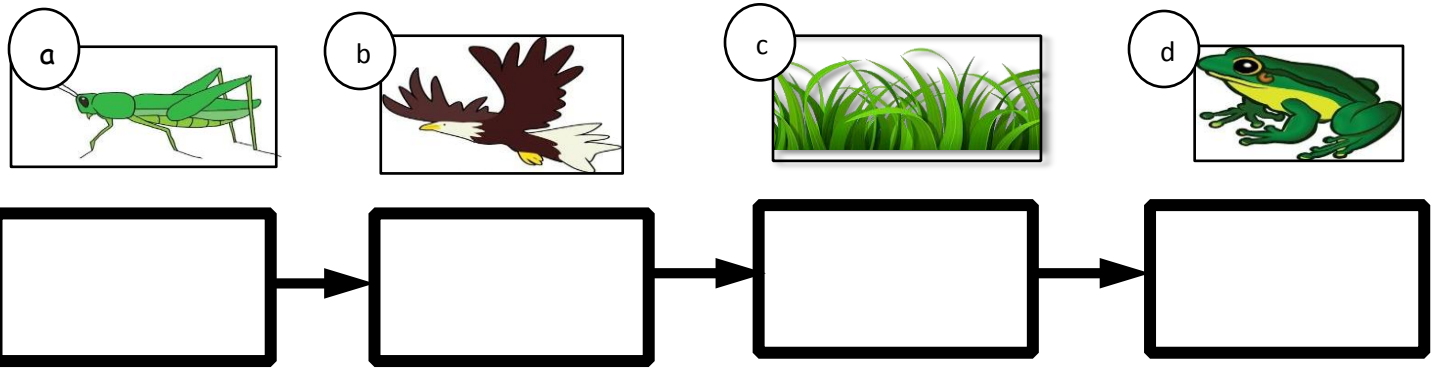

3)

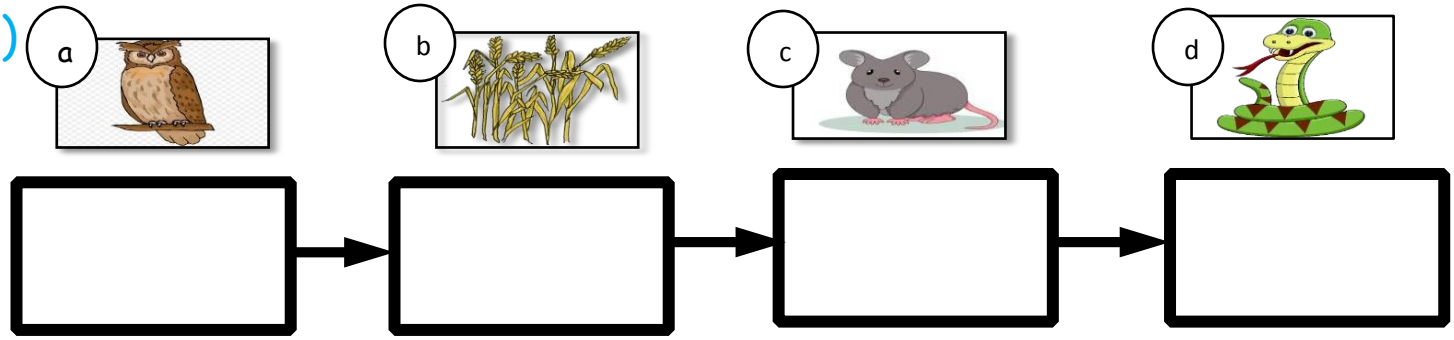

B. Look at A and complete the sentences.

mouse	producer	preys	predator

1. In all food chains, plant is a …… .
2. In food chain (1), lion is a …… .
3. In food chain (2), grasshopper and frog are …… .
4. In food chain (3), …… is a prey.